MATEMATİK

2·SINIF

Adı Soyadı : .....

Numarası : .....

Konu: Nesne Sayılarını Bulalım 3

Aşağıdaki nesneleri sayalım. Nesnelerin kaç tane olduklarını altlarına örnekteki gibi yazalım.

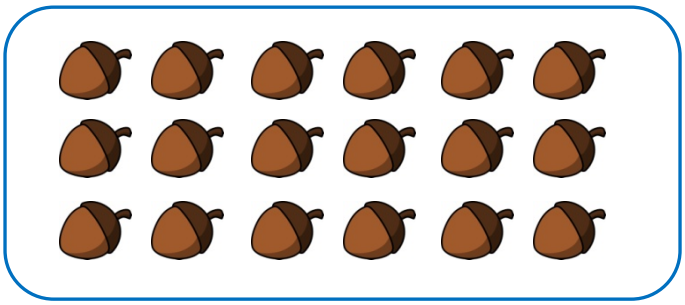

18 | On sekiz

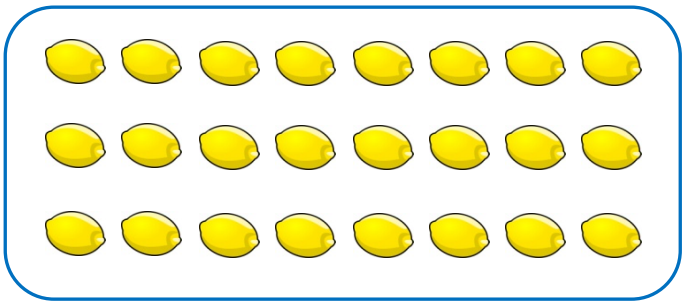

.... | .....

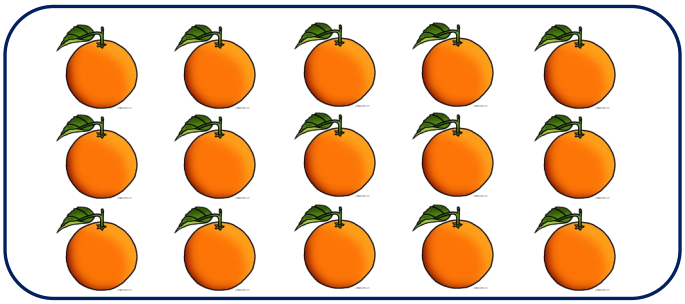

.... | .....

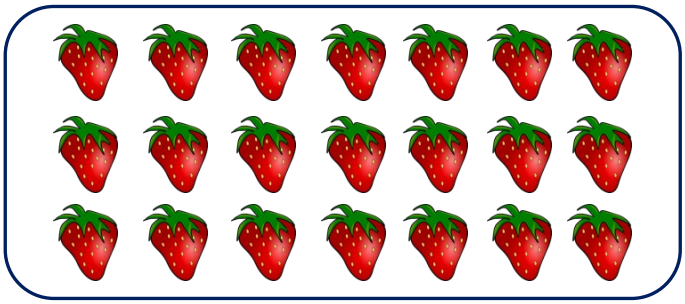

.... | .....

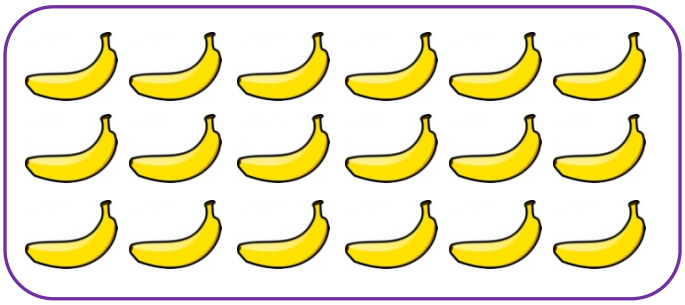

.... | .....

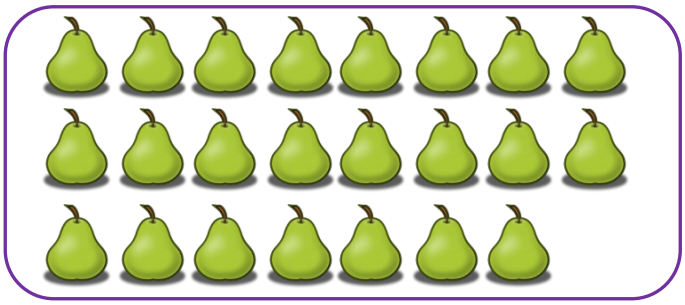

.... | .....

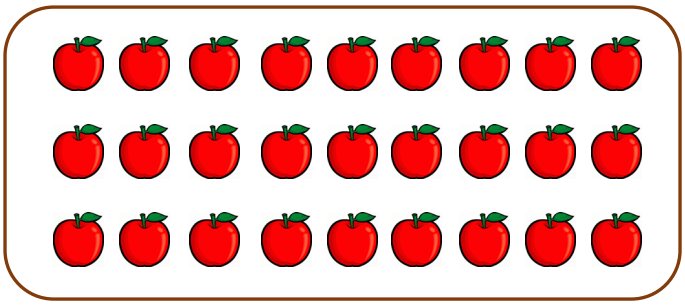

.... | .....

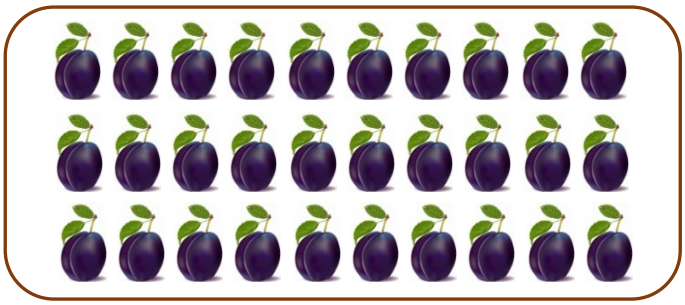

.... | .....

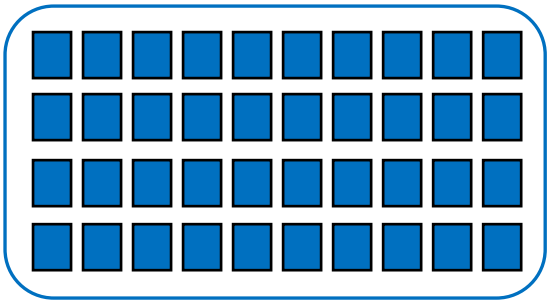

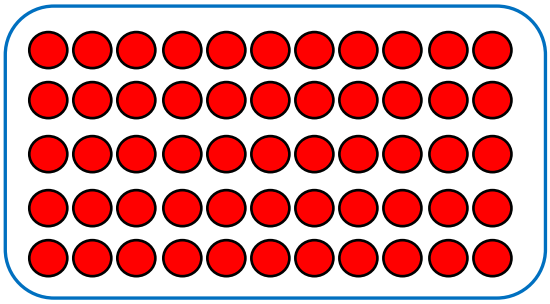

Aşağıda modellerle gösterilen şekilleri sayıları ile eşleştirelim.

36

40

60

55

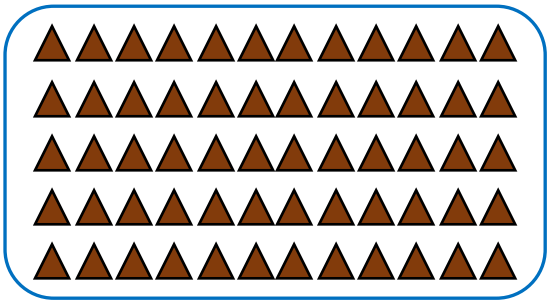

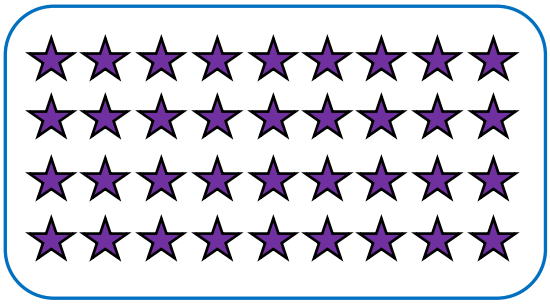

Aşağıdaki gruplarda verilen şekilleri belirtilen sayıya tamamlayalım.

15

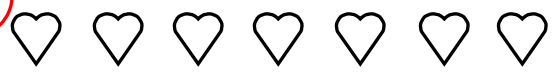

17

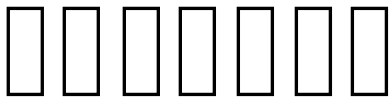

22

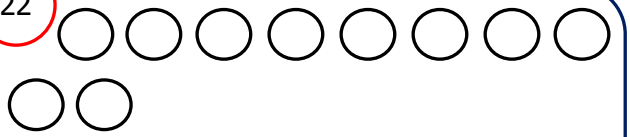

19

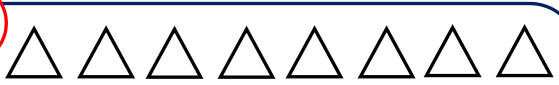

Aşağıdaki kutuda verilen yıldızları renklerine göre sayıp tabloya yazalım.

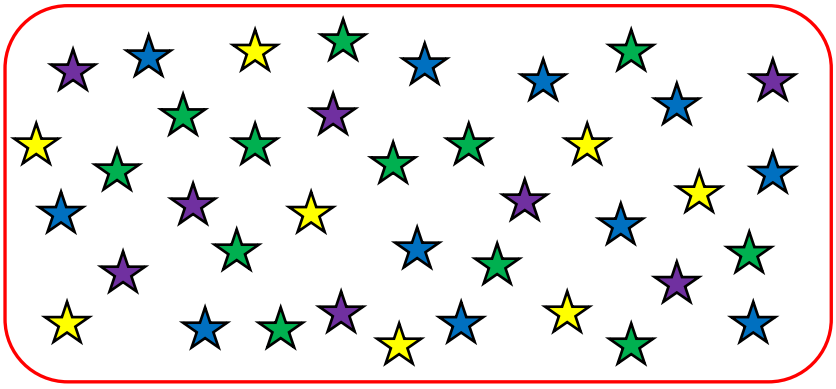

Yıldız sayıları	Sarı	Mavi	Yeşil	Mor
	.....	.....	.....	.....