DOĞAL SAYILAR

1	2	3	4	5	6	7	8	9	0

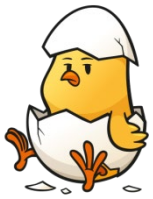

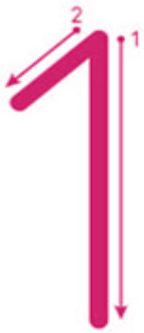

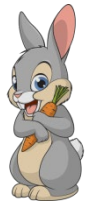

Aşağıdaki satırlara verilen rakamı yazınız.

1 1 1 1 1 1 1 1 1 1 1

1 1 1 1 1 1 1 1 1 1 1

1

1

1

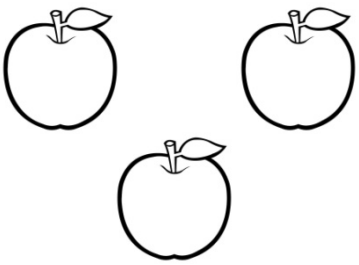

Aşağıdaki elmalardan bir tanesini boyayalım.

Aşağıdaki sayılardan bir rakamlarını yuvarlak içine alınız.

3 4 1

1 1 2