DOĞAL SAYILAR

1	2	3	4	5	6	7	8	9	0

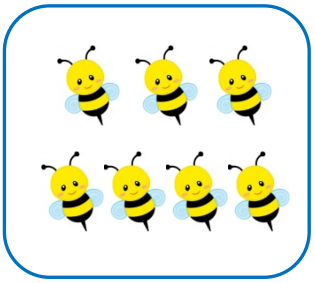

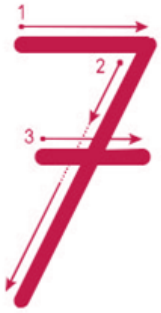

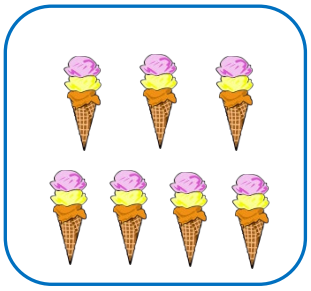

Aşağıdaki satırlara verilen rakamı yazınız.

7 7 7 7 7 7 7 7 7 7

7 7 7 7 7 7 7 7 7 7

7

7

7

Verilen varlıkların sayısını bulalım. Rakamın yazıldığı kutucuğu boyayalım.

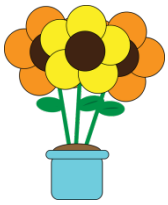

1 2 3

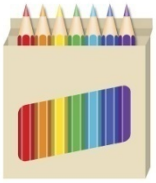

6 7 5

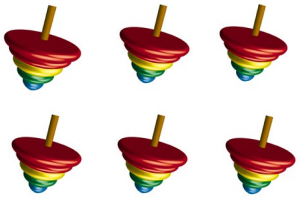

6 5 4