Adı ve Soyadı : .....

Sınıfı : ..... Numarası : .....

SIVILARI ÖLÇME

1.

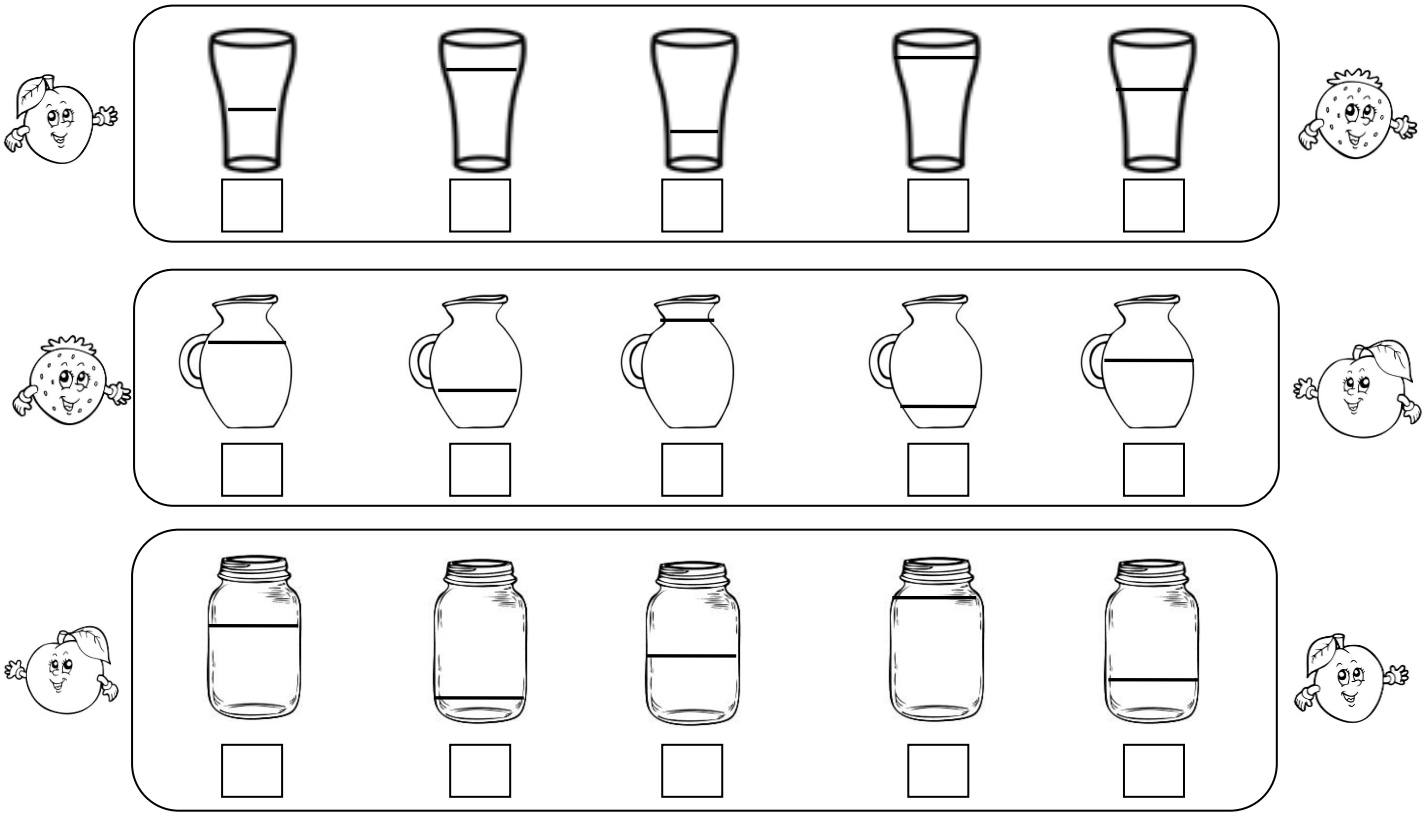

Etkinlik: Aşağıdaki kaplardaki sıvı miktarlarını çoktan aza doğru sıralayalım.

2.

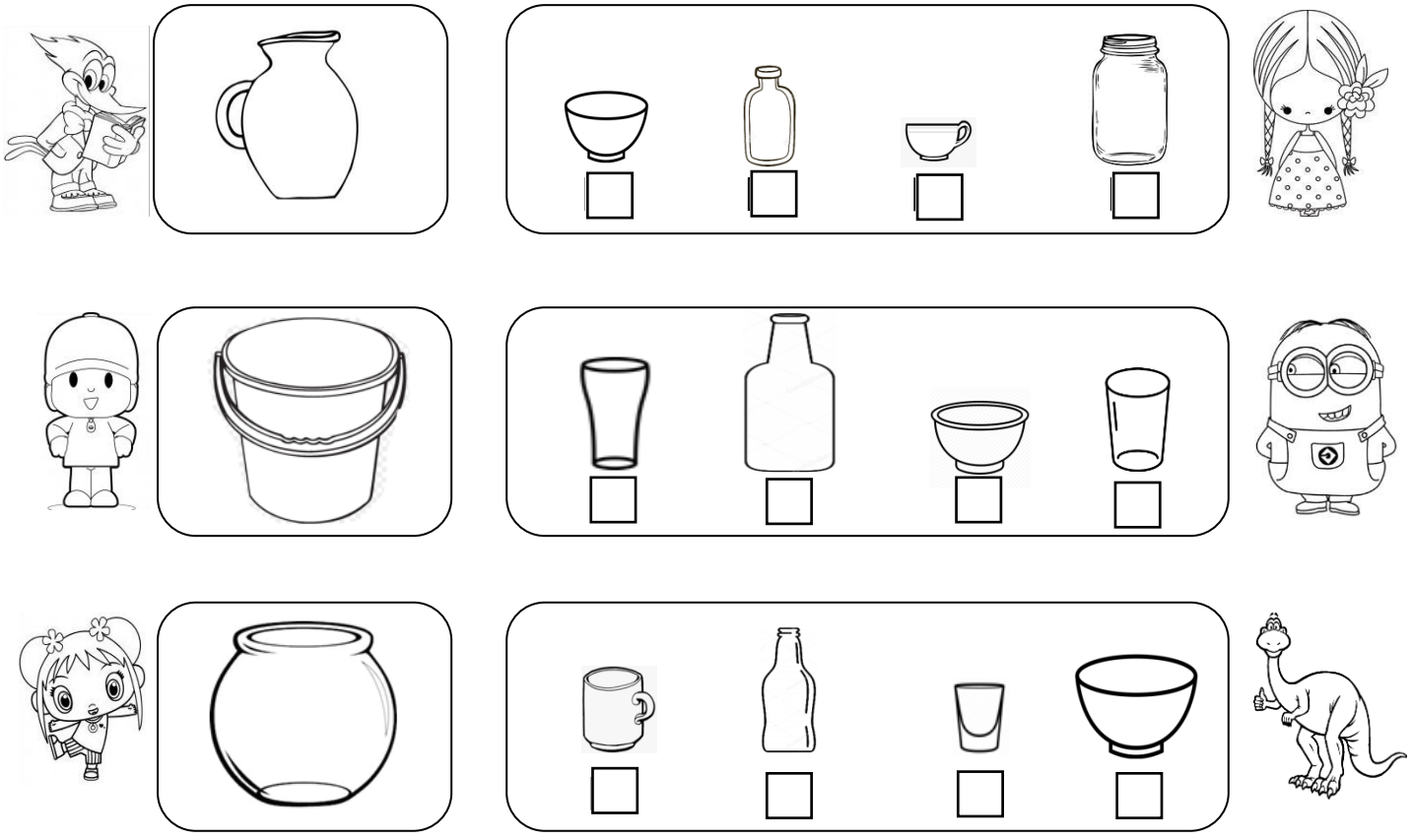

Etkinlik: Kutudaki birinci kabı hangisini kullanarak daha çabuk doldurabiliriz?