3. Sınıf

MATEMATİK

Adı ve Soyadı : .....
Sınıfı : ..... Numarası : .....

TARTMA

Aşağıdaki verilenlere göre istenilenleri işlem yaparak bulunuz.

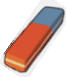 → 25 g 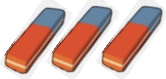 → ?

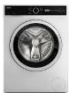 → 65 kg 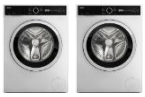

?

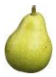 → 176 g 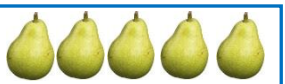

?

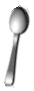 → 80 g 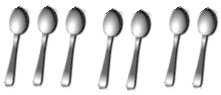

?

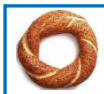 → 115 g 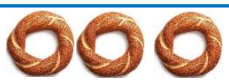

?

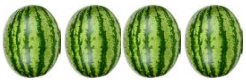 → 48 kg 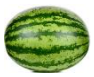

?

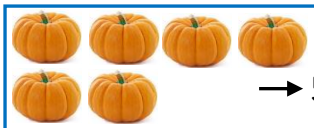 → 54 kg 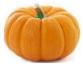

?

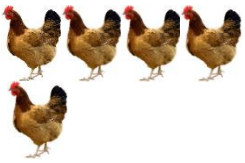 → 30 kg 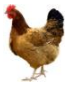

?

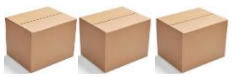 → 60 kg 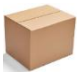

?

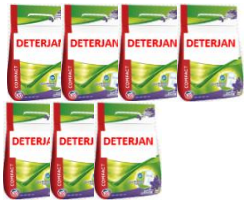

→ 56 kg 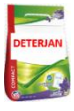

?