




Adı Soyadı : .....

Numarası : .....

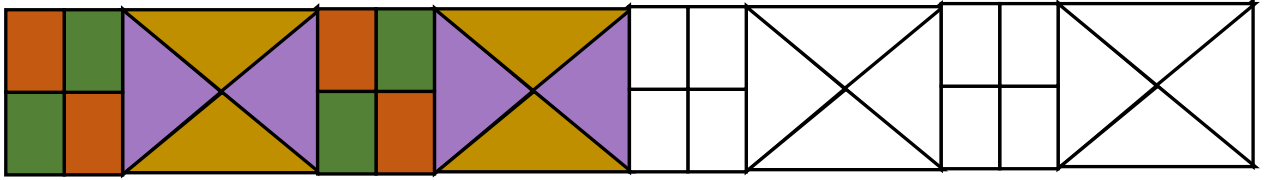
Konu: Geometrik Örüntüler Etkinliği 2

Aşağıda verilen geometrik örüntüleri kuralına uygun olarak tamamlayınız.

1)



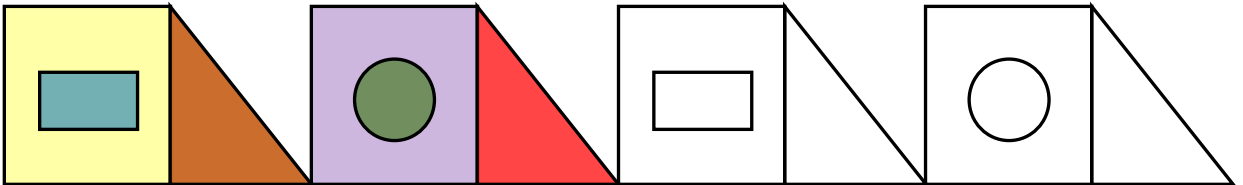
2)



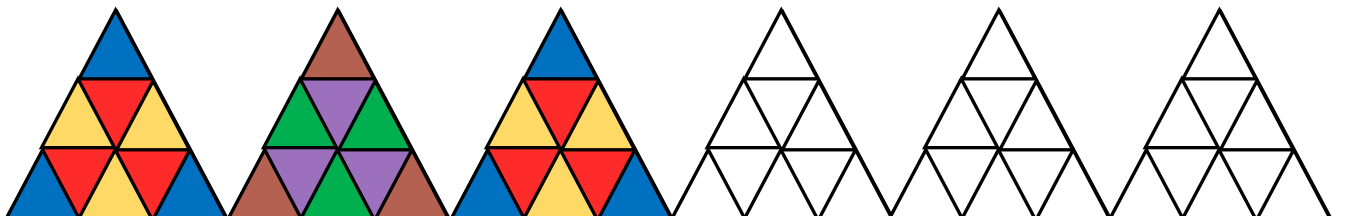
3)



4)



5)



Şekil modelleri kullanarak oluşturulan kaplamaları yendaki noktalı alana çizerek boyayınız.

