3. Sınıf

MATEMATİK

Adı ve Soyadı : .....
Sınıfı : ..... Numarası : .....

SIVI ÖLÇME

Aşağıdaki kapların ne kadar su alabileceğini düşünerek , harfleri ait olduğu tabloya yazalım.

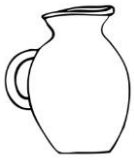
A

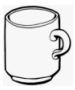
B

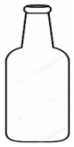
C

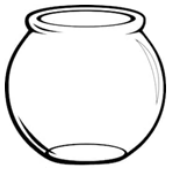
Ç

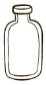
D

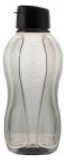
E

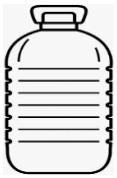
F

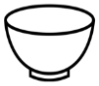
G

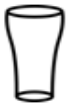
Ğ

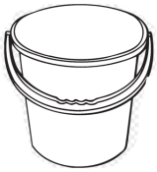
H

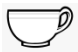
I

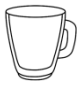
İ

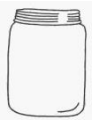
j

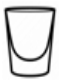
K

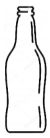
L

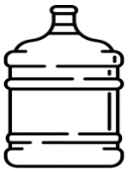
M

Yarım Litreden Az	Yarım Litre	1 Litre	1 Litreden Fazla
..... - ..... -	..... - ..... -	..... - ..... -	..... - ..... - .....
..... -			..... - .....

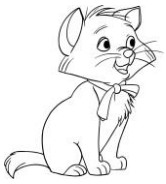

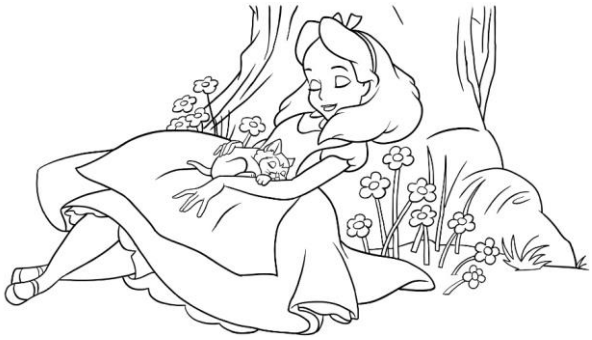

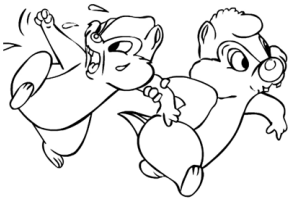