ÇOKLUKLARIN NESNE SAYILARI 1

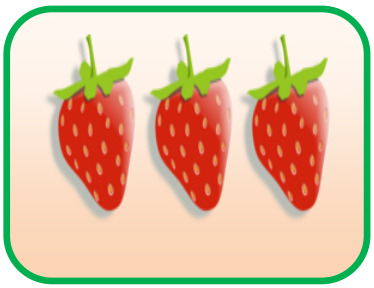

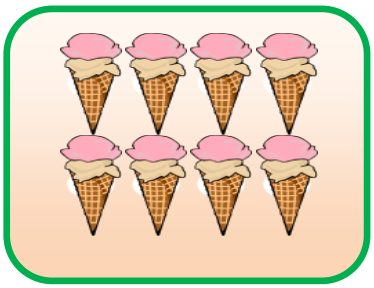

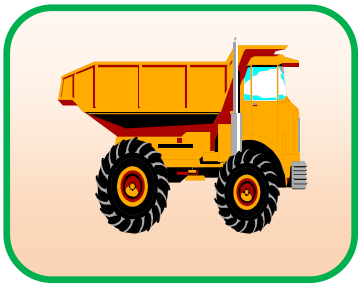

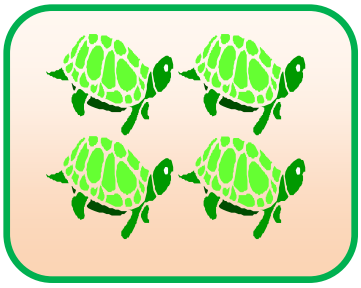

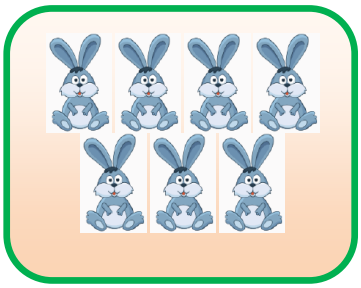

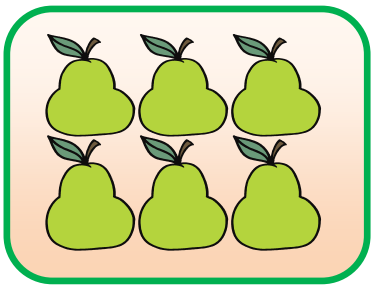

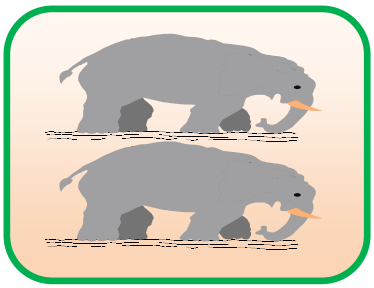

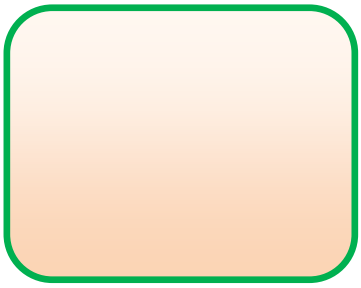

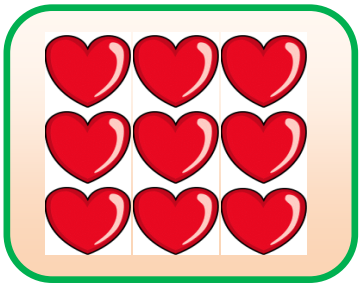

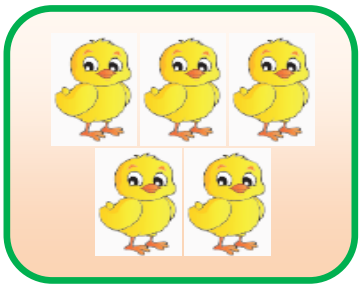

Aşağıda görseli verilen çokluklarla ifade edilen sayıları eşleştiriniz.

0

9

2

4

7

5

3

8

6

1

ÇOKLUKLARIN NESNE SAYILARI 2

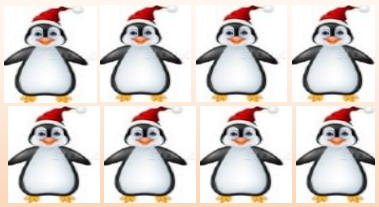

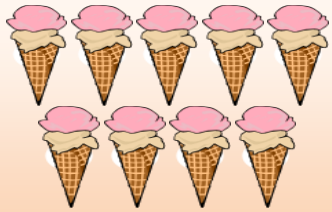

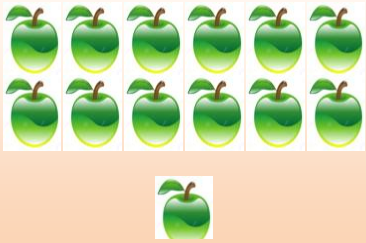

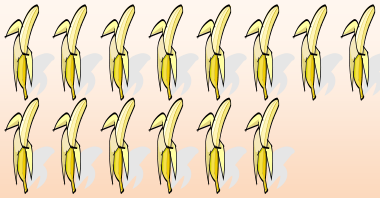

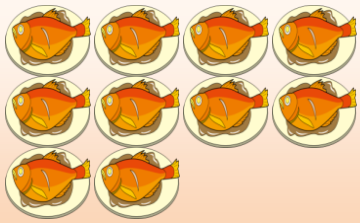

Aşağıda görseli verilen çokluklarla ifade edilen sayıları eşleştiriniz.

18

13

14

15

16

8

11

10

9

12

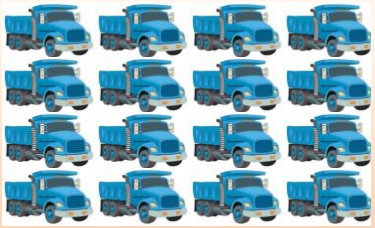

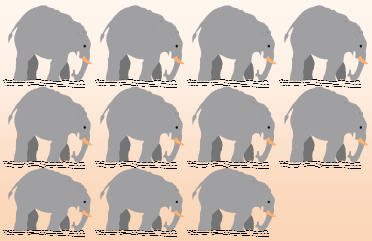

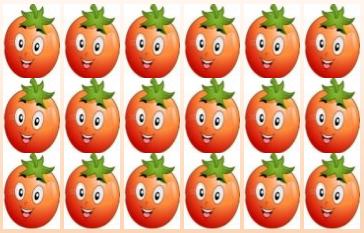

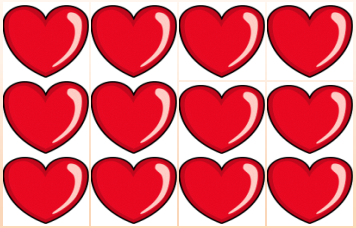

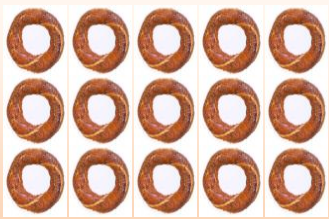