MATEMATİK

4. SINIF

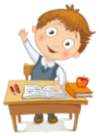

Adı Soyadı : .....

Numarası : .....

Konu: Düzlemsel bölgelerin alanını belirleme

Aşağıda verilen karesel ve dikdörtgensel bölgelerin alanlarının kaç birim kare olduğunu altlarına yazınız.

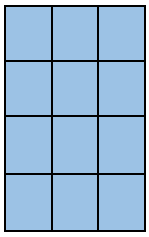

Alan : ..... birim kare

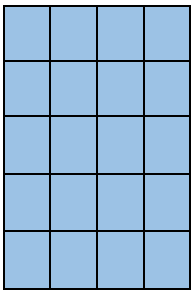

Alan : ..... birim kare

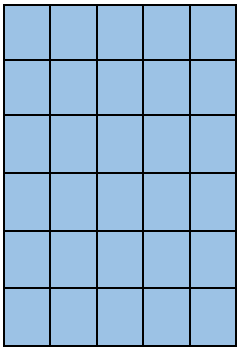

Alan : ..... birim kare

Aşağıdaki şekillerin alanlarının kaç birim kare olduğunu bulunuz.

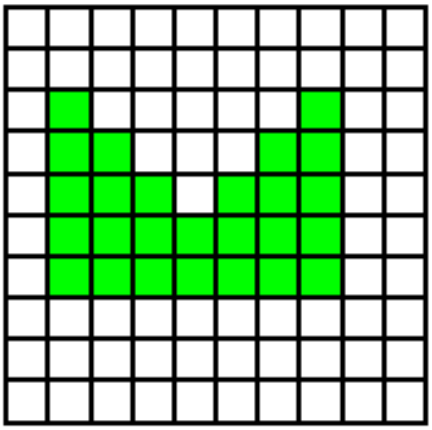

Alan : ..... birim kare

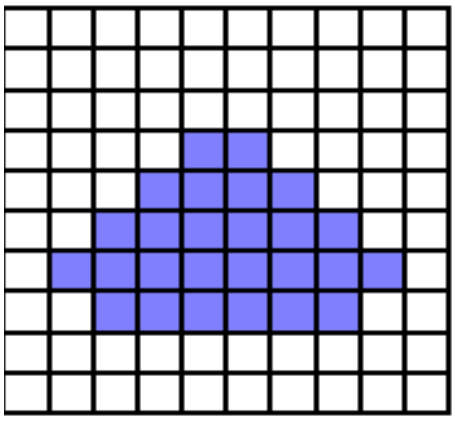

Alan : ..... birim kare

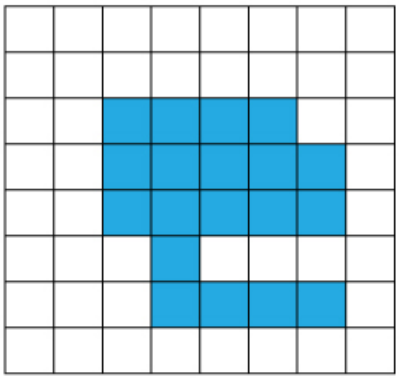

Alan : ..... birim kare

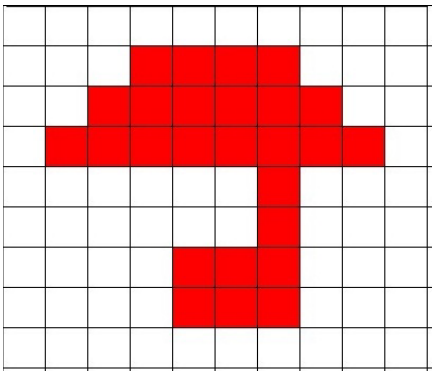

Alan : ..... birim kare

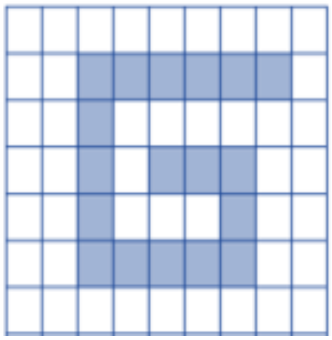

Alan : ..... birim kare

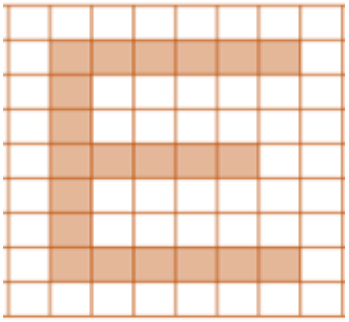

Alan : ..... birim kare

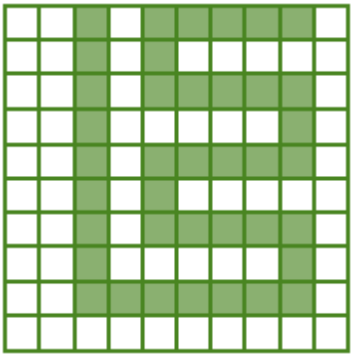

Alan : ..... birim kare

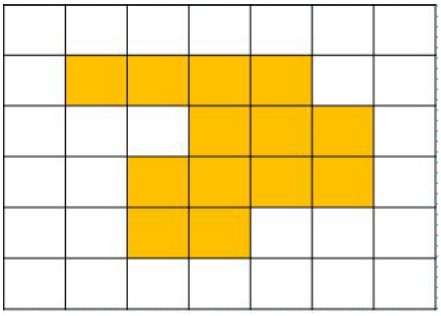

Alan : ..... birim kare

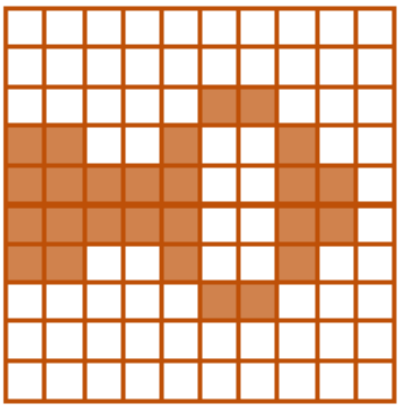

Alan : ..... birim kare

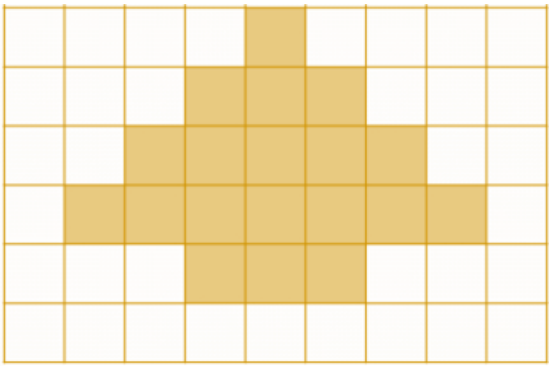

Alan : ..... birim kare

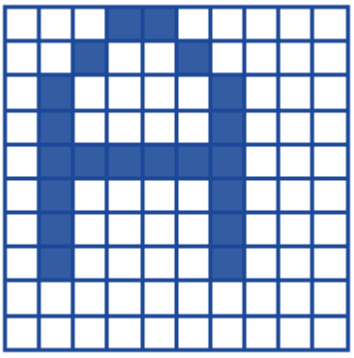

Alan : ..... birim kare

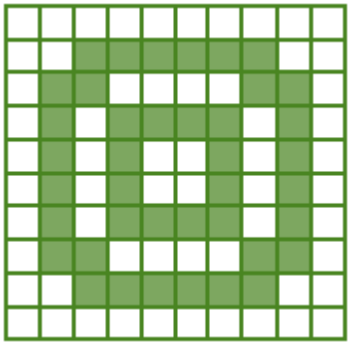

Alan : ..... birim kare