1. Sınıf

MATEMATİK

Adı ve Soyadı : .....
Sınıfı : ..... Numarası : .....

SAYILARI YAZMA

❋ Aşağıda verilen nesne ve şekillerin sayıları hangilerinde doğru yazılmıştır ? İşaretleyelim.

9

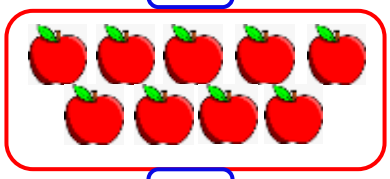

12

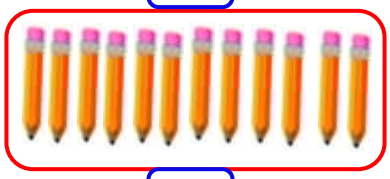

8

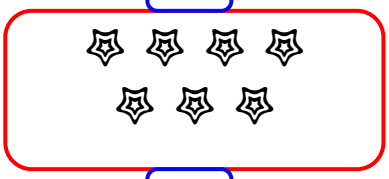

10

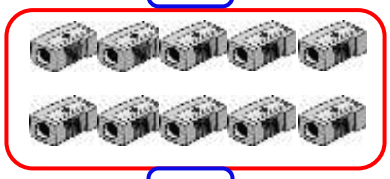

13

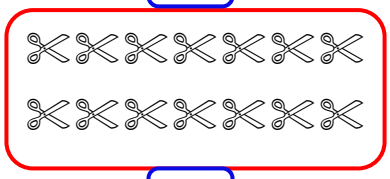

12

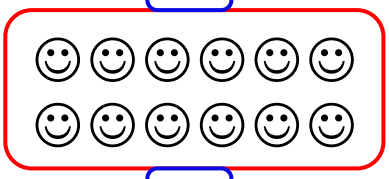

14

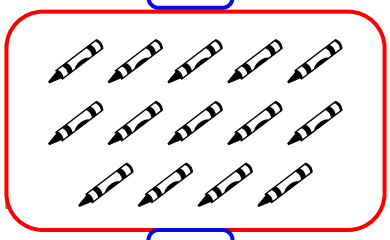

19

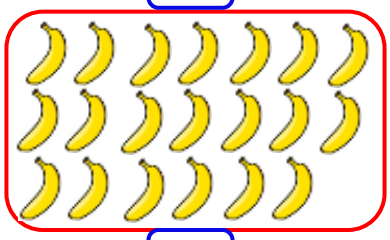

13

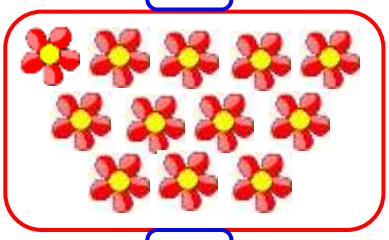

18

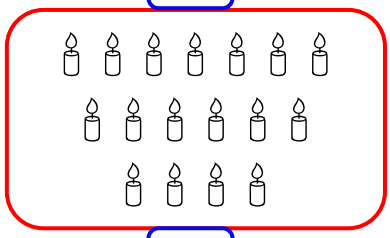

16

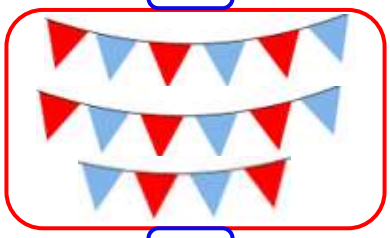

15

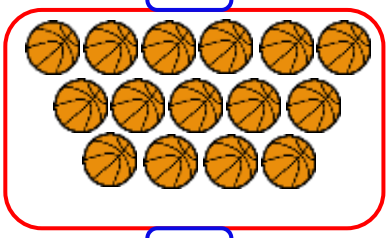

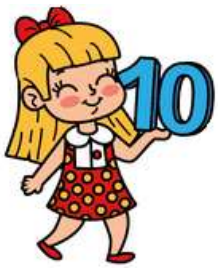

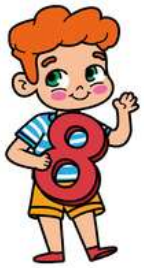

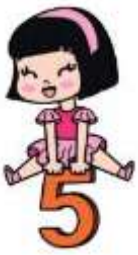