Adı : .....
Soyadı: .....

1 . Sınıf
Matematik

Doğal Sayılar
Basamak Değeri-2

Kaç tane olduğunu yazınız.

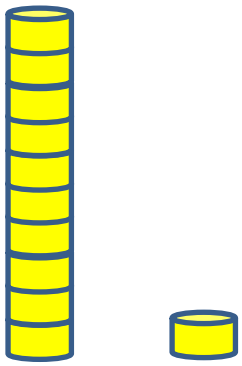

1 onluk	1 birlik
1 1	

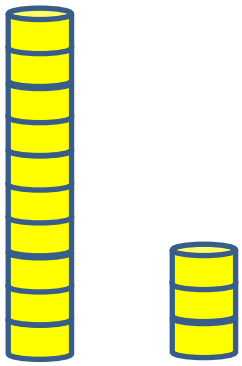

..... onluk	..... birlik
.....	

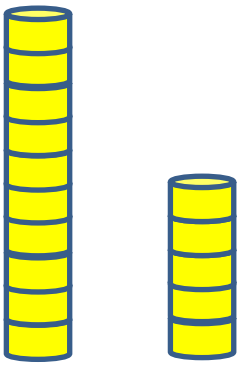

..... onluk	..... birlik
.....	

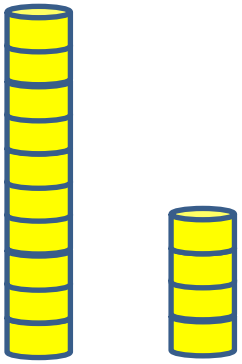

..... onluk	..... birlik
.....	

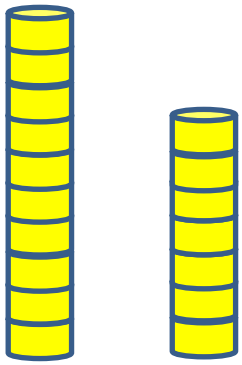

..... onluk	..... birlik
.....	

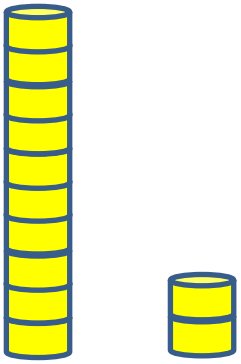

..... onluk	..... birlik
.....	

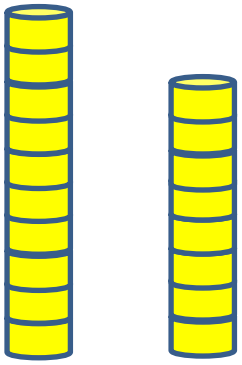

..... onluk	..... birlik
.....	

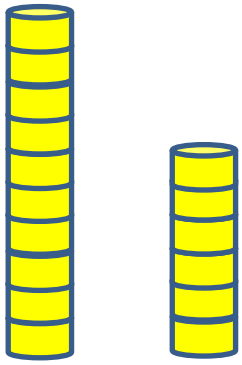

..... onluk	..... birlik
.....	

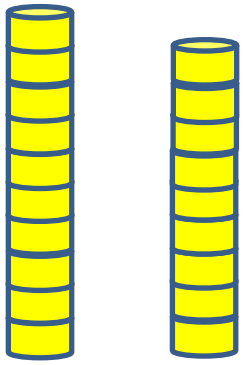

..... onluk	..... birlik
.....	

ALL RIGHTS COPYRIGHT RESERVED

Adı : .....
Soyadı: .....

1 . Sınıf
Matematik

Doğal Sayılar
Basamak Değeri-2

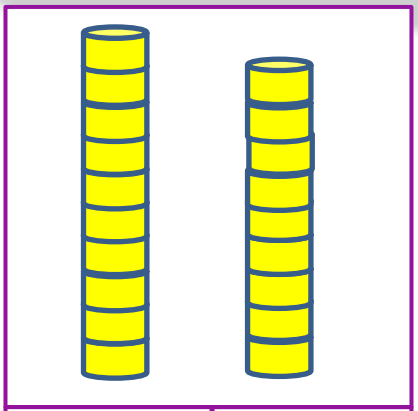

..... onluk ..... birlik

.....

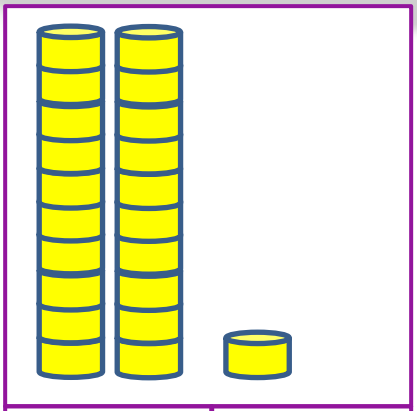

..... onluk ..... birlik

.....

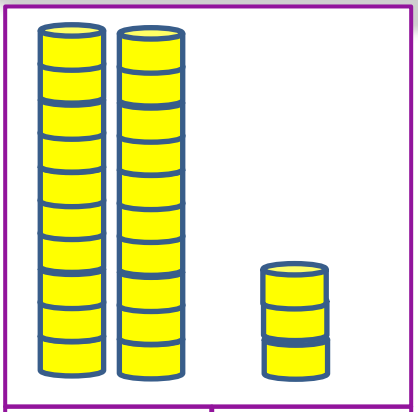

..... onluk ..... birlik

.....

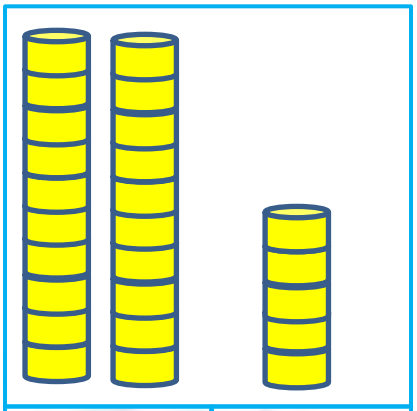

..... onluk ..... birlik

.....

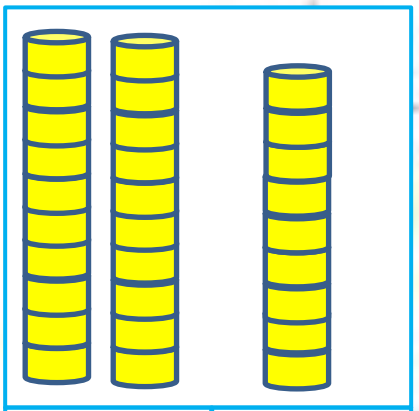

..... onluk ..... birlik

.....

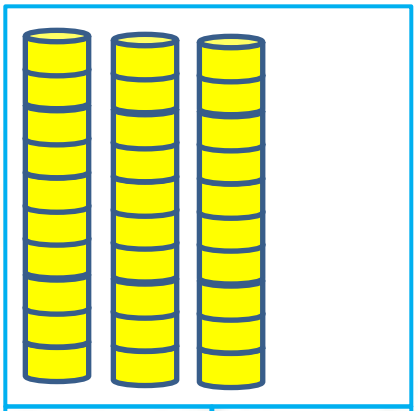

..... onluk ..... birlik

.....

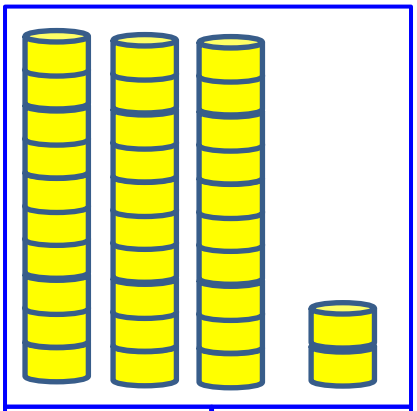

..... onluk ..... birlik

.....

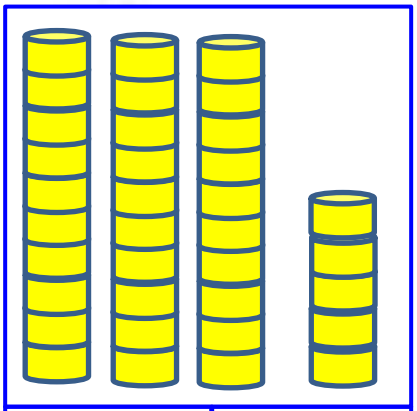

..... onluk ..... birlik

.....

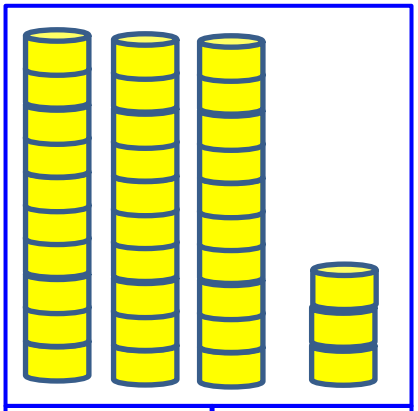

..... onluk ..... birlik

.....

ALL RIGHTS COPYRIGHT RESERVED