Adı : .....
Soyadı: .....

1 . Sınıf
Matematik

Toplama İşlemi
1 0'a Tamamlama-1

10 sayısına tamamlayalım.

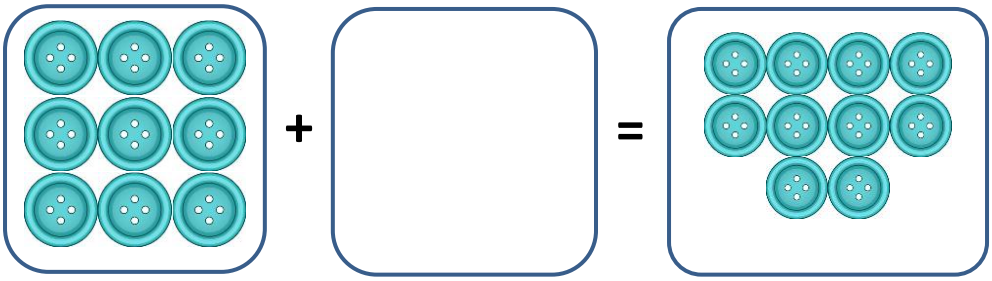

+ ☐ =

..... + ... = 10

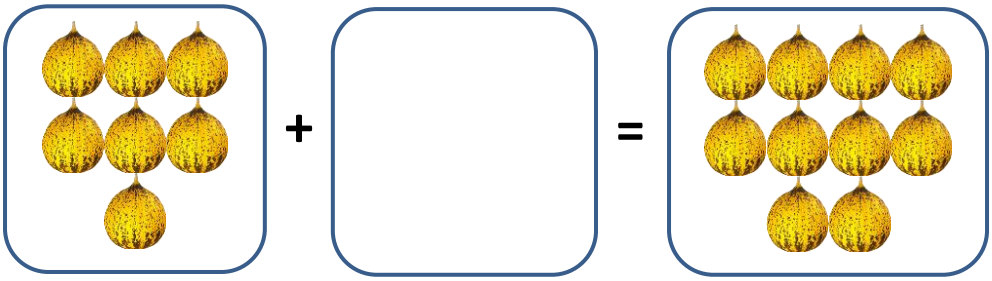

+ ☐ =

..... + ... = 10

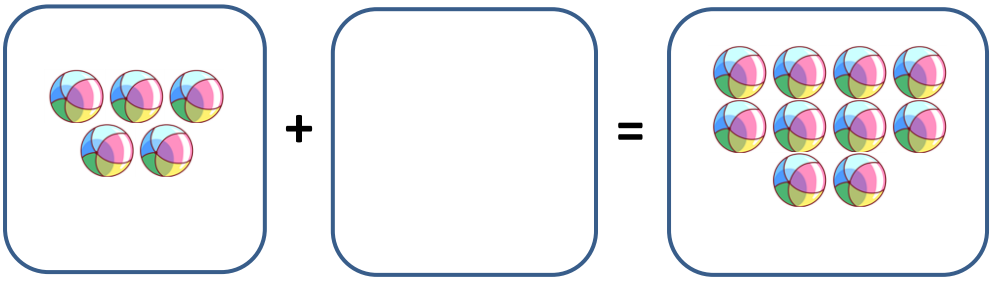

+ ☐ =

..... + ... = 10

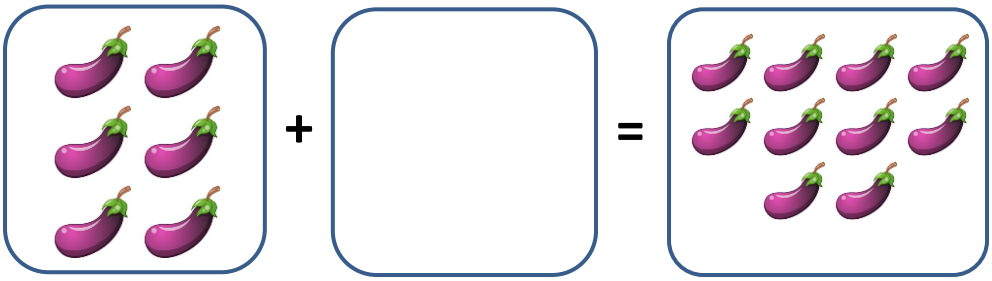

+ ☐ =

..... + ... = 10

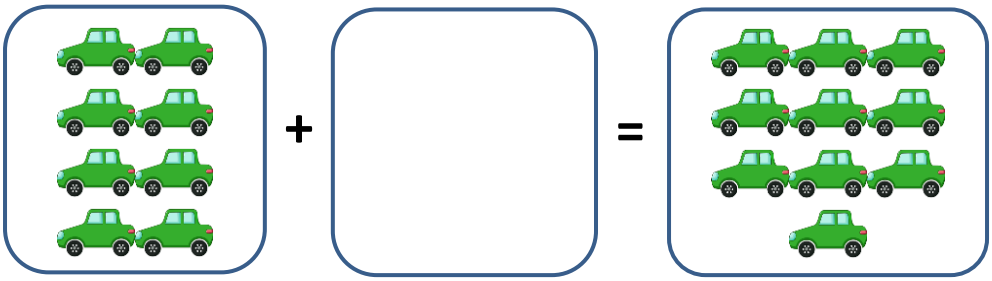

+ ☐ =

..... + ... = 10

Mustafa Kabul

Adı : .....
Soyadı: .....

1 . Sınıf
Matematik

Toplama İşlemi
1 0'a Tamamlama-1

10 sayısına tamamlayalım.

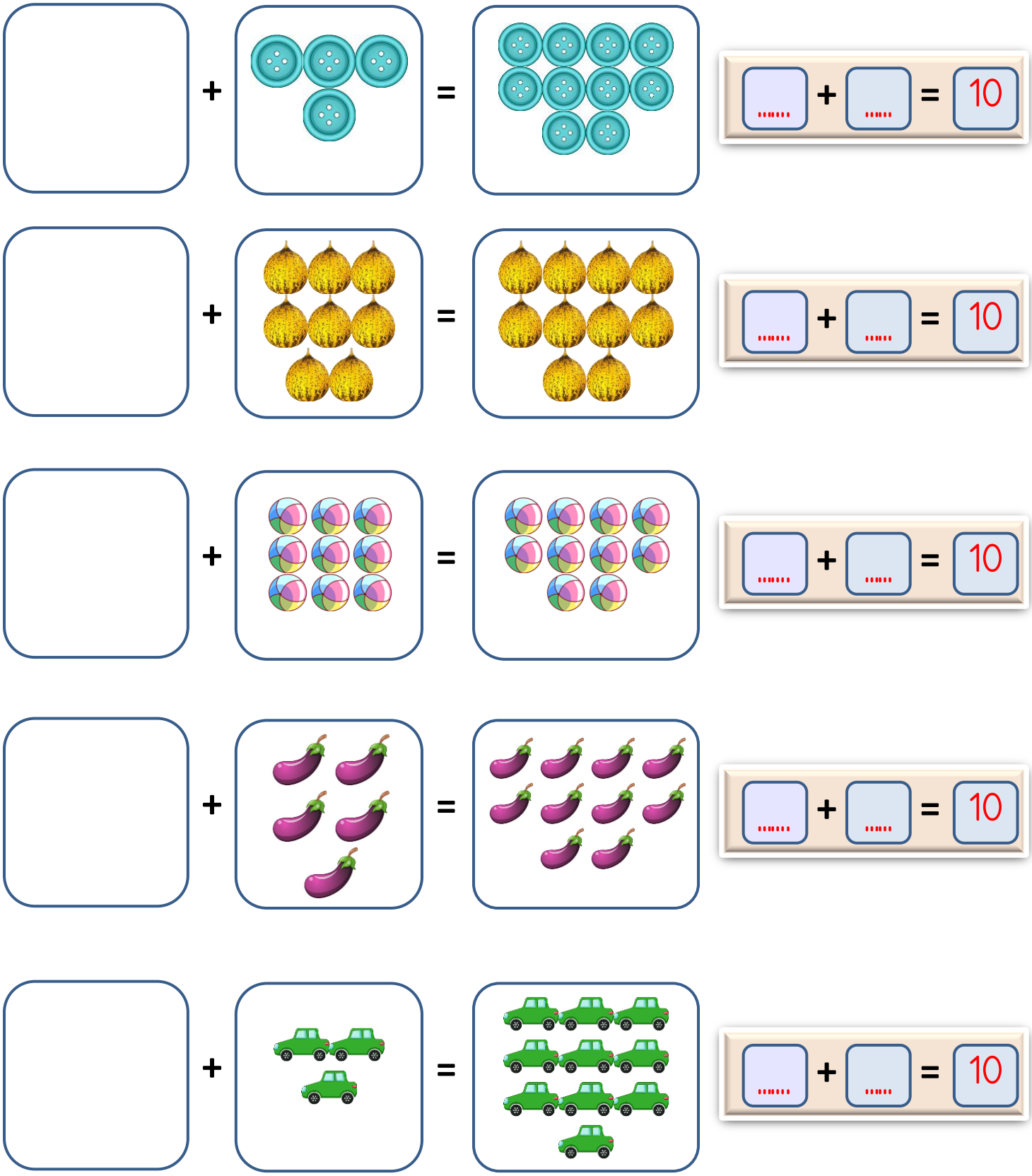

Mustafa Kabul