Adı : .....
Soyadı: .....

4. Sınıf
Matematik

Geometrik Şekiller-4
Küpün Açınımı

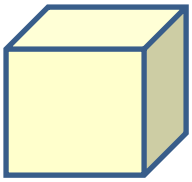

Ön yüz	Arka yüz	Üst yüz	Alt yüz	Sağ yüz	Sol yüz

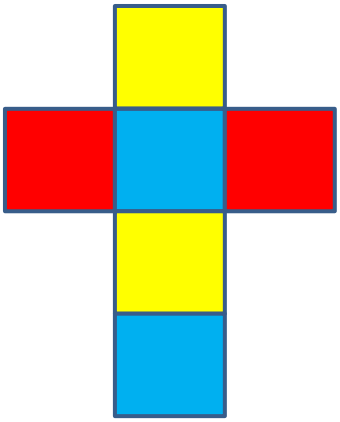

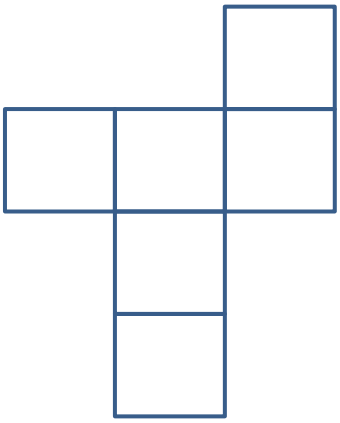

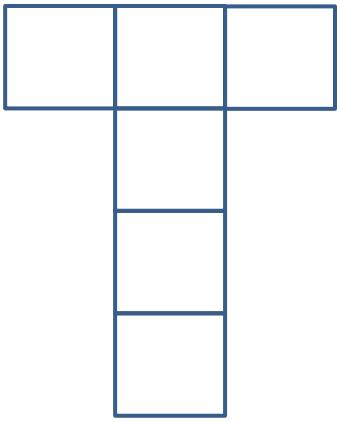

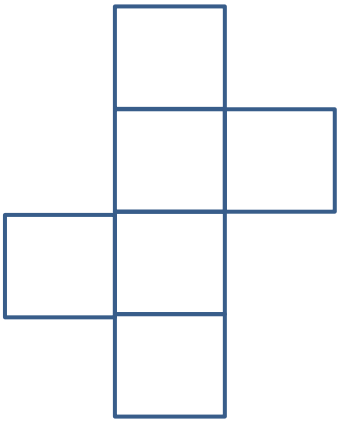

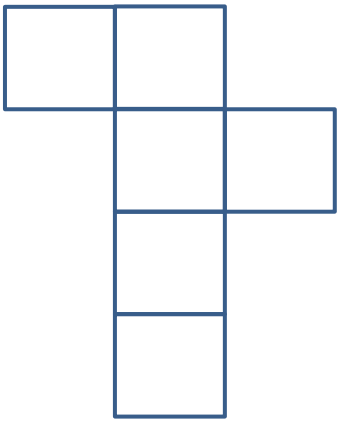

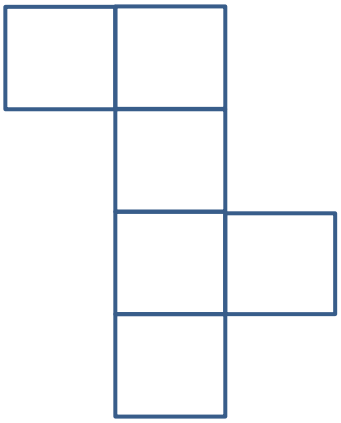

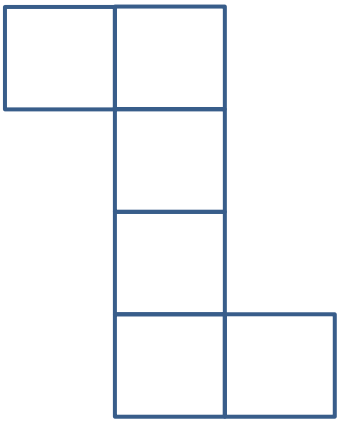

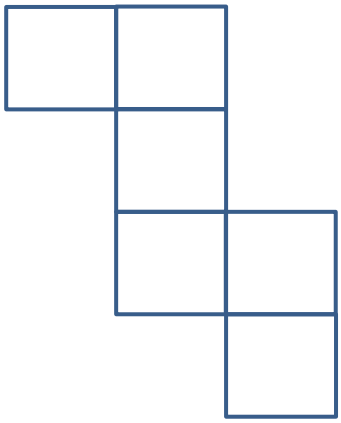

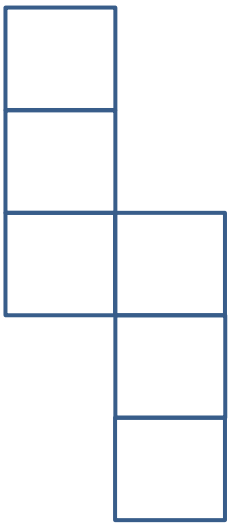

Açınımı verilen küplerin karşılıklı yüzlerini aynı renge boyayınız.

Mustafa Kabul

Adı : .....
Soyadı: .....

4. Sınıf
Matematik

Geometrik Şekiller-4
Küpün Açınımı

Küpe göre açınımını boyayınız. (Not: Karşılıklı yüzler aynı renktir?

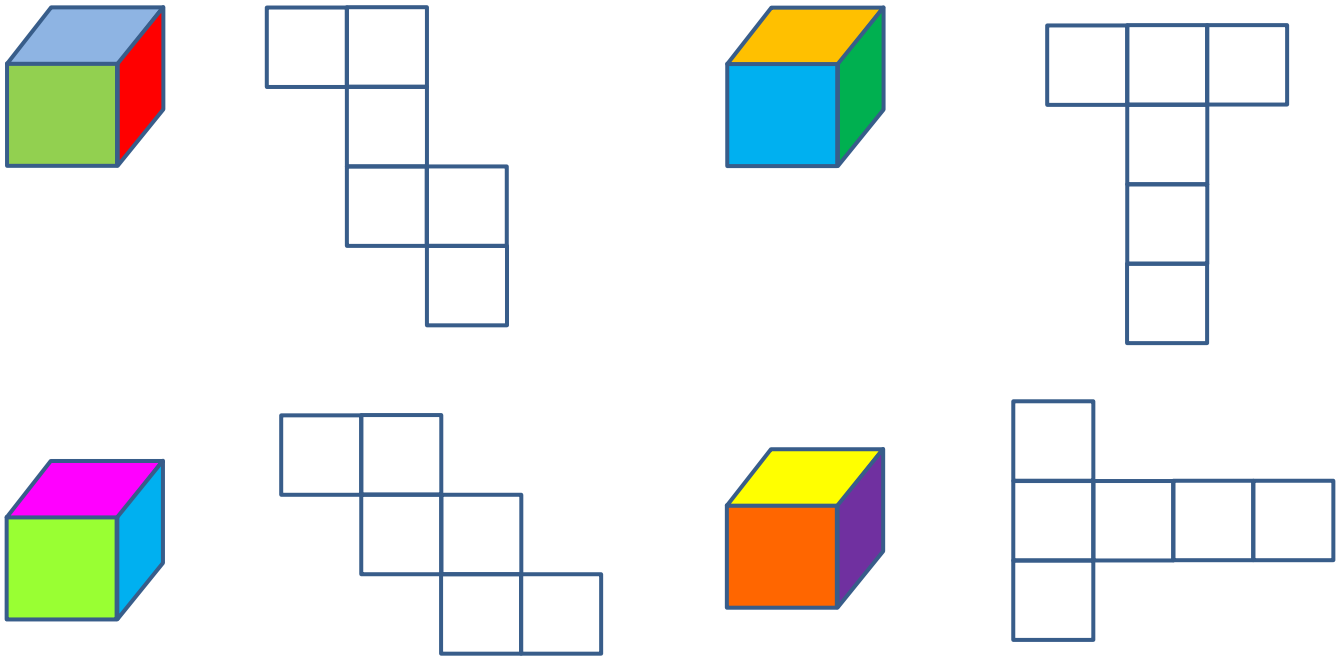

Açınımı verilen küpleri eşleştirelim.

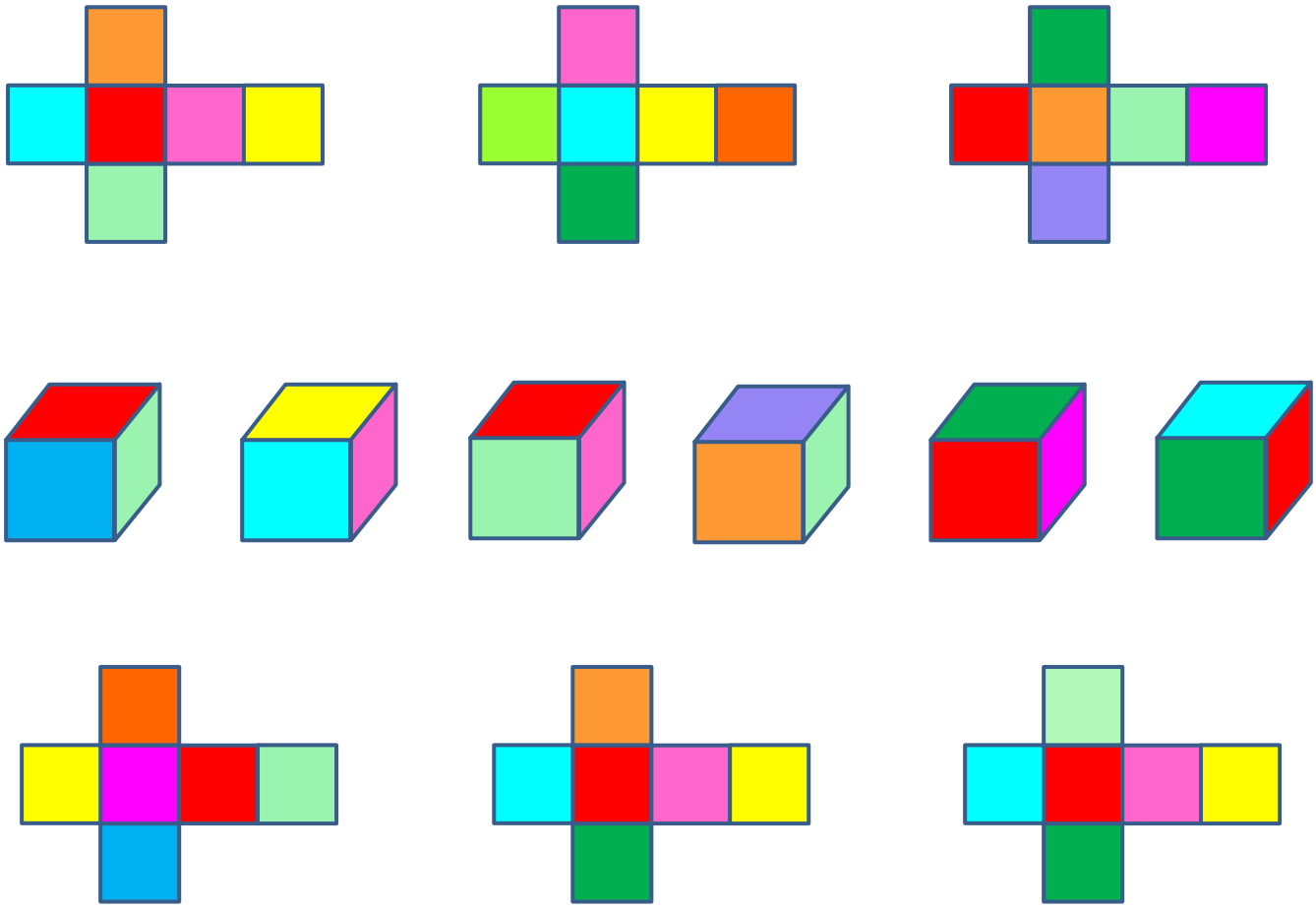