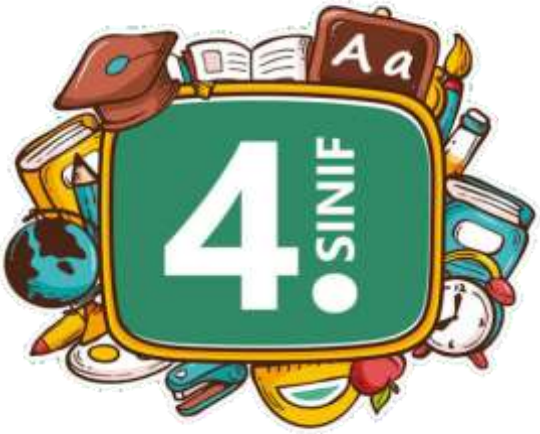

İlkokul

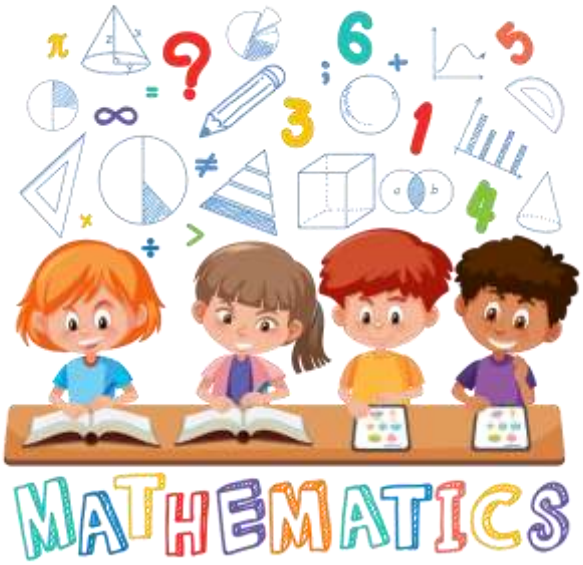

MATEMATİK

SİMETRİ KONU ÖZETİ VE ETKİNLİKLERİ

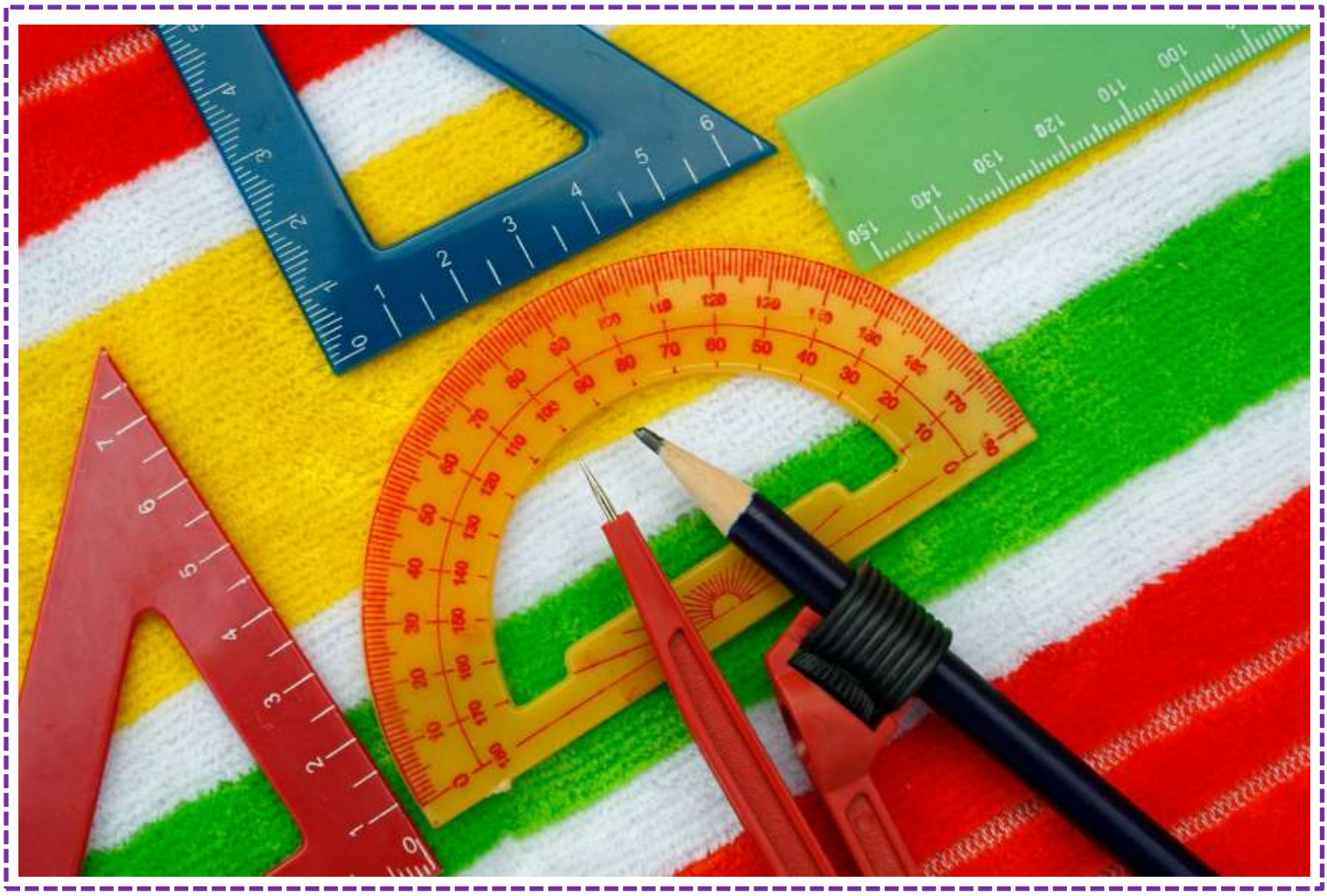

Müslüm TEKİN

SİMETRİ

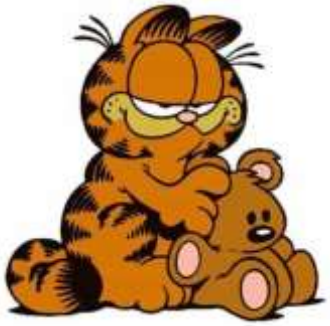

Simetri:

Simetri cismin bir doğruya göre eşit uzaklıktaki görüntüsüdür.

Simetri Doğrusu:

Simetrik şekilleri iki eş parçaya ayıran çizgiye simetri doğrusu denir.

Simetri doğrusu yatay, dikey olarak çizilebilir ayrıca köşegenleri de simetri çizgisi olabilir.

Örnekler:

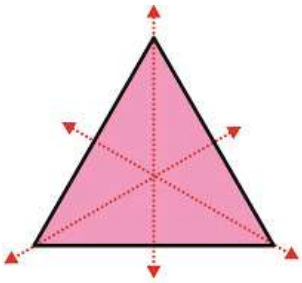

Eşkenar Üçgenin Simetri Eksenleri (3 tane)

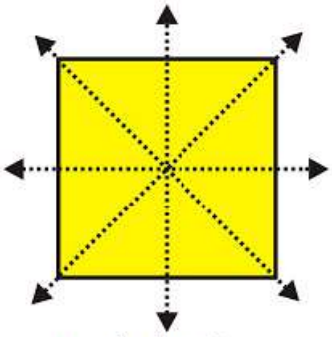

Karenin Simetri Eksenleri (4 tane)

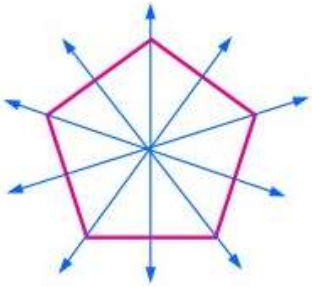

Düzgün beşgenin beş simetri ekseni vardır.

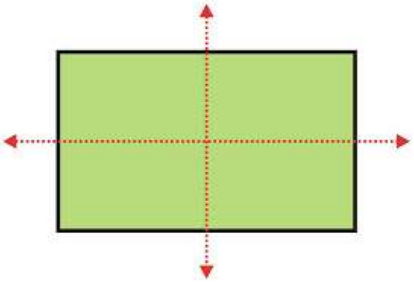

Dikdörtgenin simetri ekseni

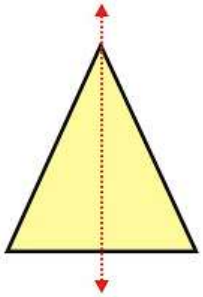

İkizkenar üçgenin simetri ekseni

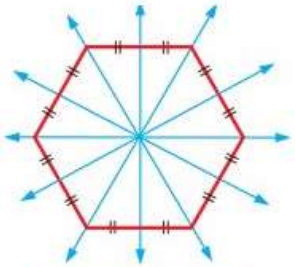

Düzgün altıgenin altı simetri ekseni vardır.

Müslüm TEKİN

HARFLERİN SİMETRİ DOĞRULARI:

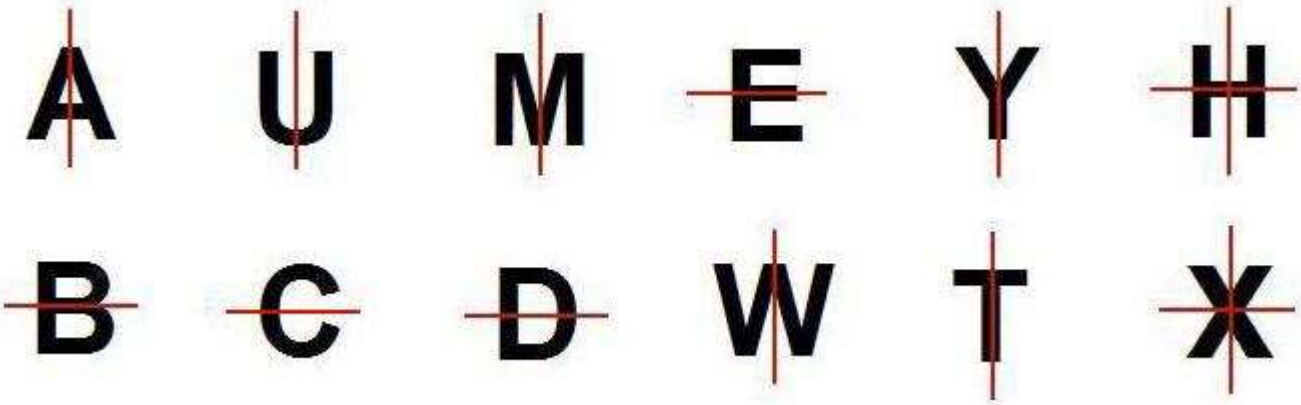

SAYILARIN SİMETRİ DOĞRULARI:

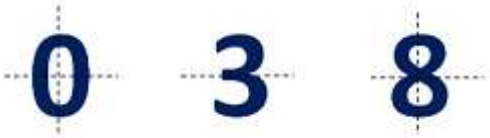

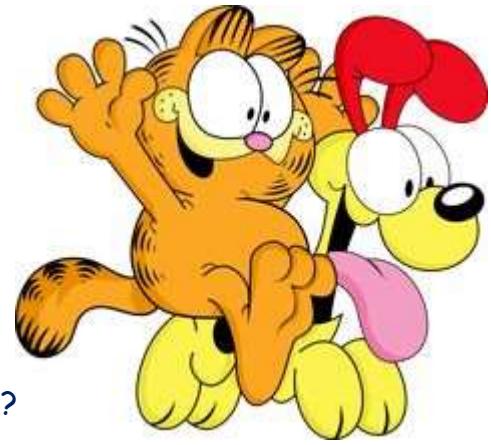

Notlar:

- Simetri doğrusu üzerindeki her noktanın simetriği kendisidir?
- Doğruya göre simetri ve noktaya göre simetri aynıdır.
- Simetrik nokta çiftlerinin simetri doğrusuna uzaklıkları aynıdır.

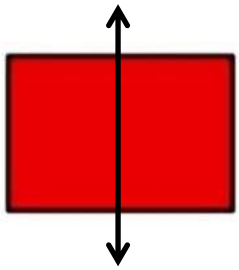

Simetrik

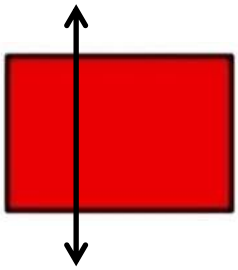

Simetrik değil

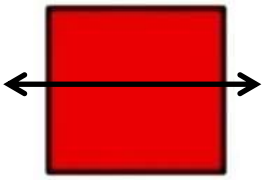

Simetrik

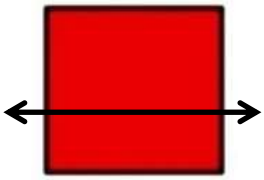

Simetrik değil

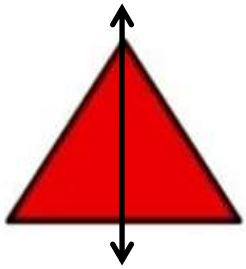

Simetrik

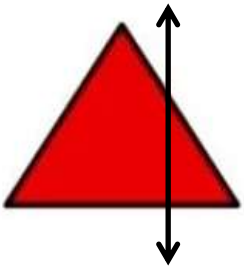

Simetrik değil

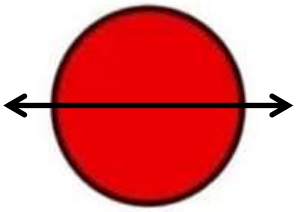

Simetrik

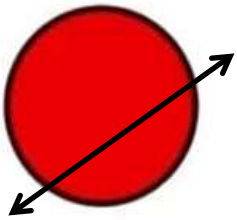

Simetrik değil

Müslüm TEKİN

ETKİNLİK 1:

Aşağıda verilen şekillerin simetri doğrularını çiziniz.

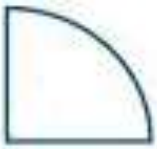

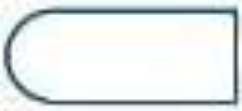

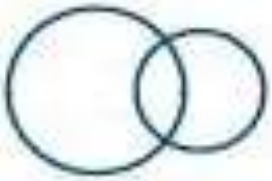

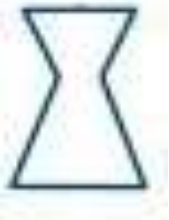

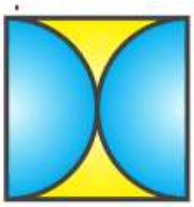

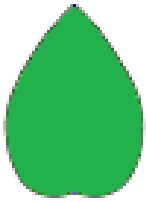

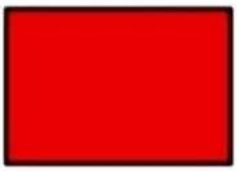

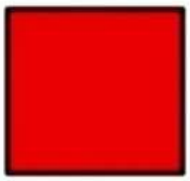

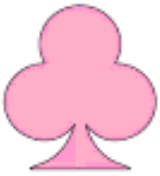

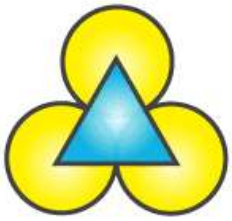

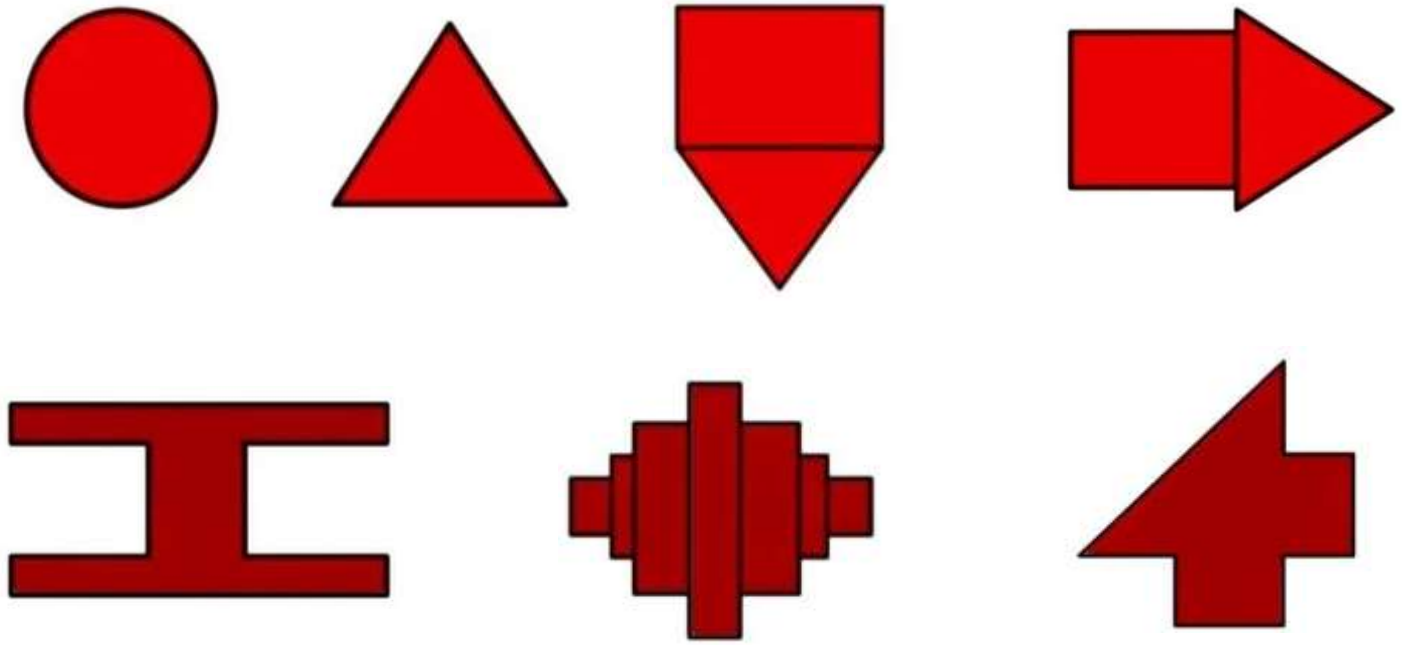

Müslüm TEKİN

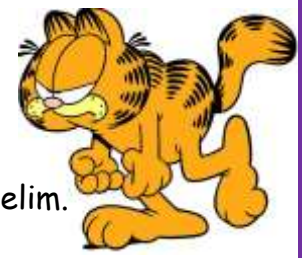

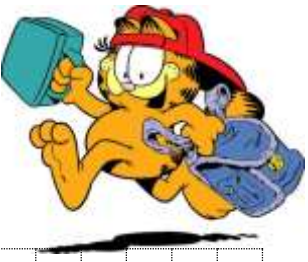

ETKİNLİK 2:

Aşağıdaki harf ve rakamlardan simetrik olanları bulalım ve simetri doğrularını çizelim.

E H Z T

O S A U

3 Y M R

5 V 8 7

Müslüm TEKİN

ETKİNLİK 3:

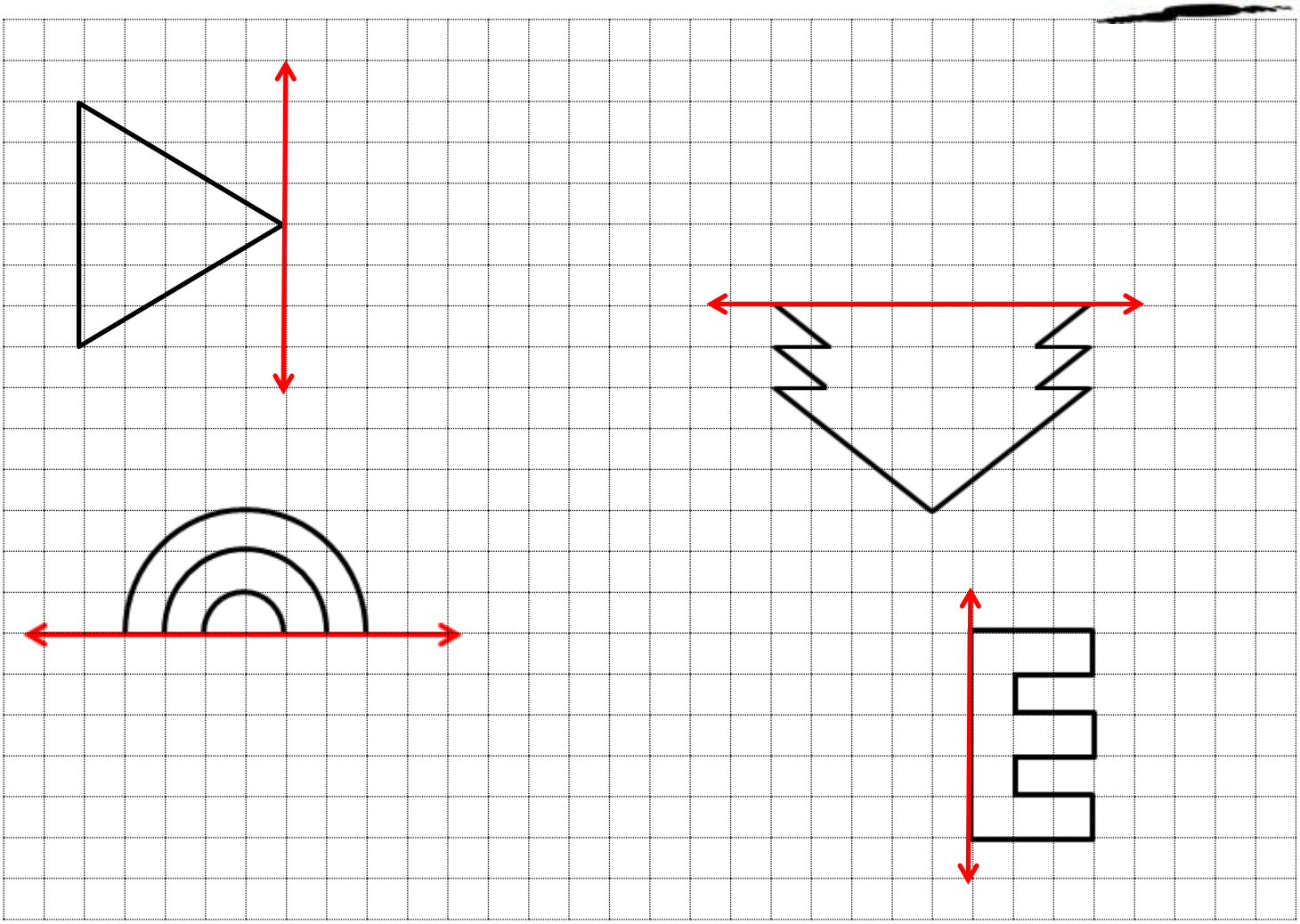

Aşağıdaki şekillerin verilen simetri doğrusuna göre simetriğini çizelim.

CEVAP ANAHTARI

ETKİNLİK 1:

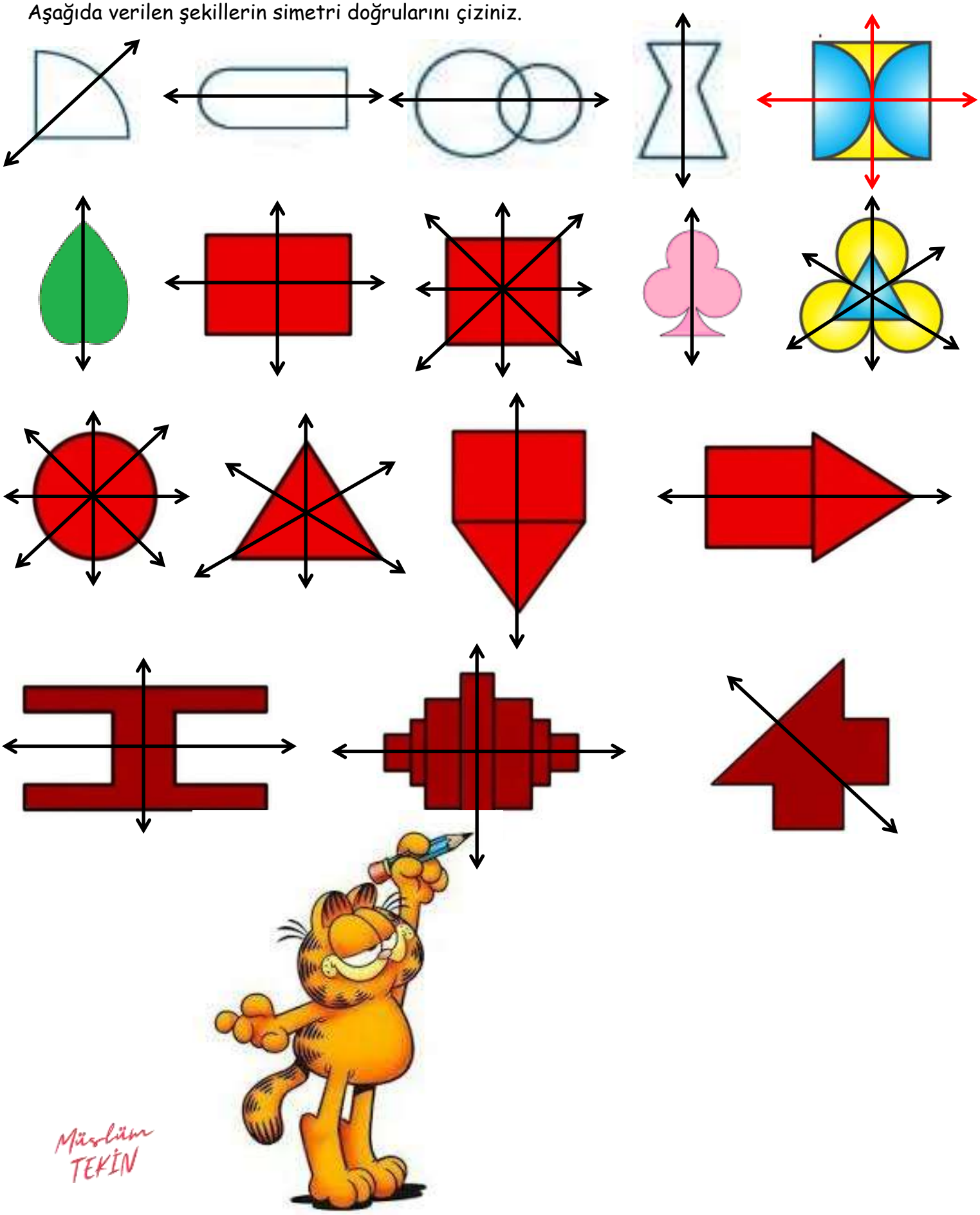

Aşağıda verilen şekillerin simetri doğrularını çiziniz.

Müslüm TEKİN

ETKİNLİK 2:

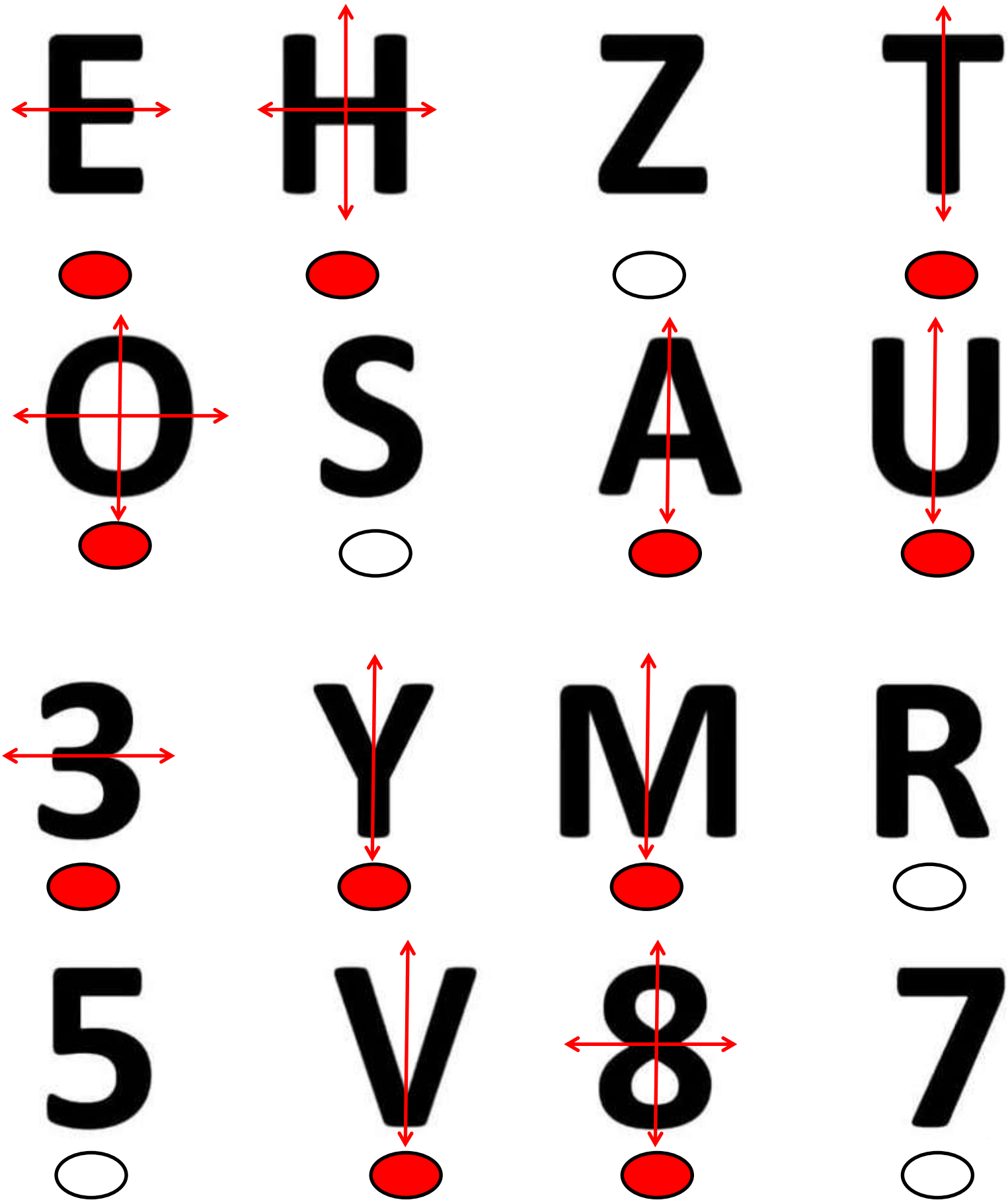

Aşağıdaki harf ve rakamlardan simetrik olanları bulalım ve simetri doğrularını çizelim.

Müslüm TEKİN

ETKİNLİK 3:

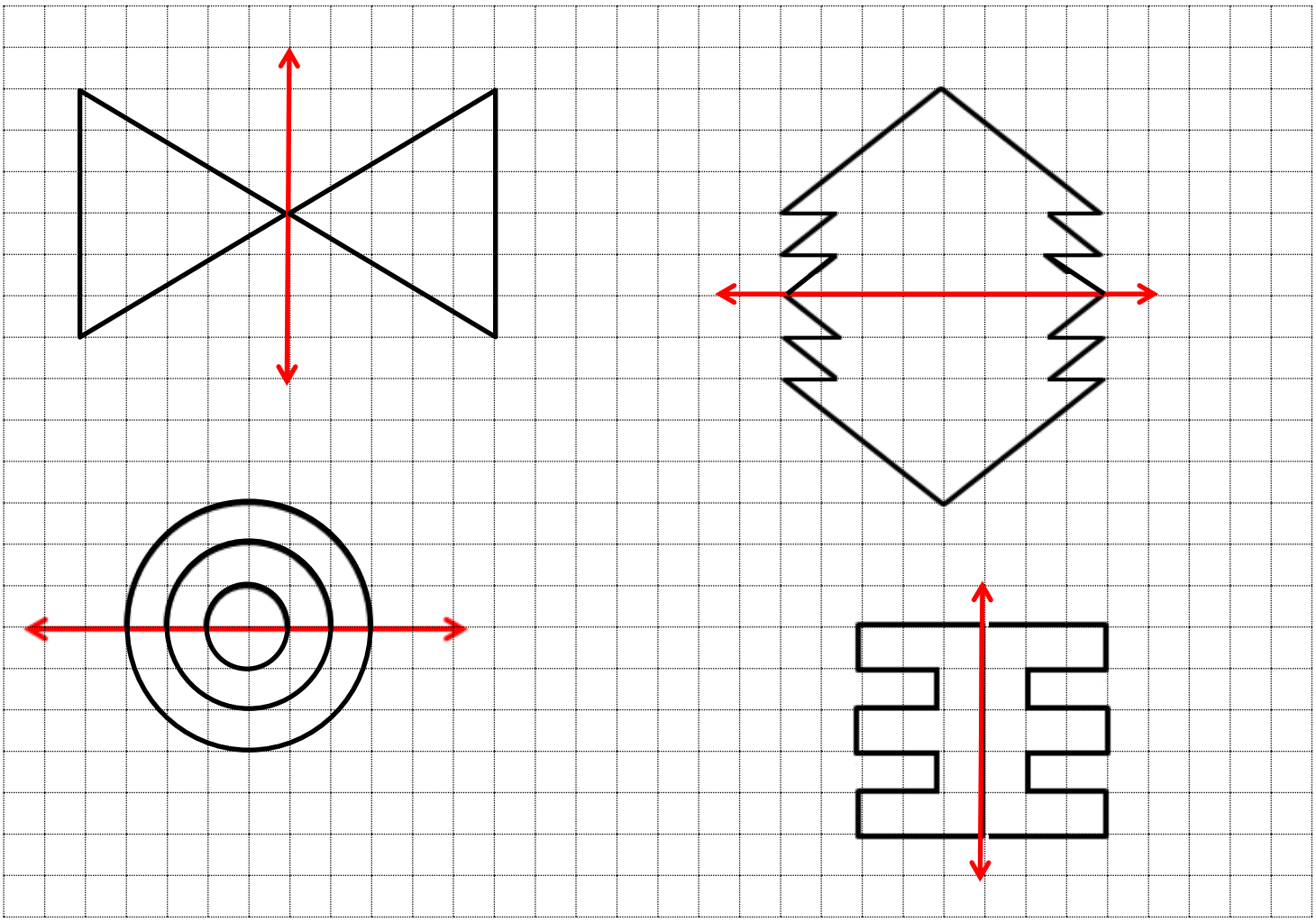

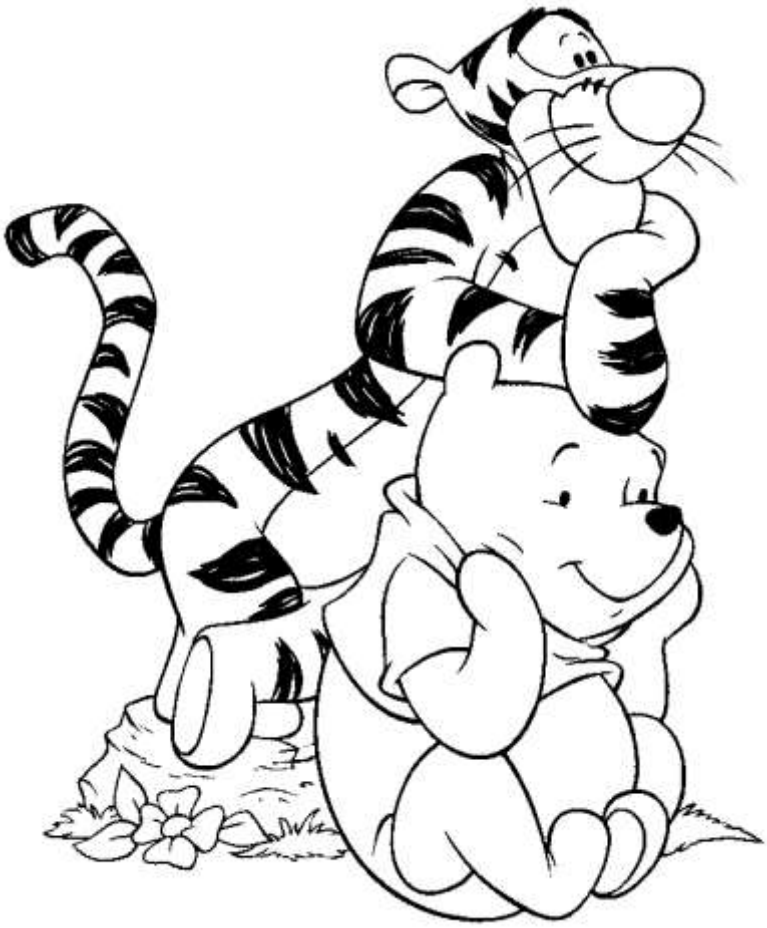

Aşağıdaki şekillerin verilen simetri doğrusuna göre simetriğini çizelim.

Müslüm TEKİN