Adı : .....
Soyadı: .....

1 . Sınıf
Matematik

Geometrik Şekiller
Köşe-Kenar-3

Boşlukları doldurunuz.

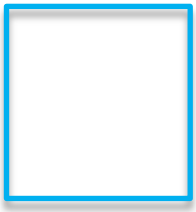

köşem vardır.

kenarım vardır.

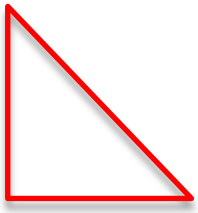

köşem vardır.

kenarım vardır.

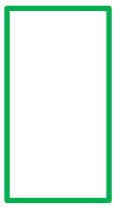

köşem vardır.

kenarım vardır.

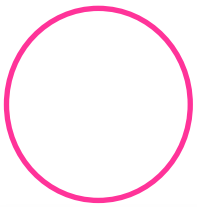

köşem vardır.

kenarım vardır.

Aynı şekilleri aynı renge boyayınız. Sayınız.

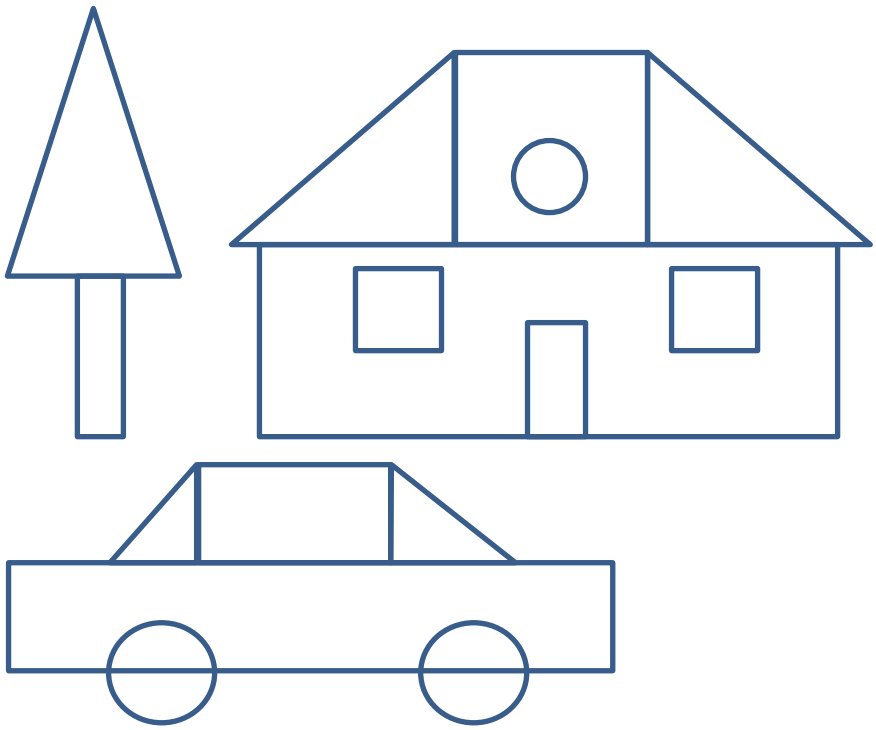

Kare

Üçgen

Çember

Dikdörtgen

Mustafa Kabul

Adı : .....
Soyadı: .....

1 . Sınıf
Matematik

Geometrik Şekiller
Köşe-Kenar-3

Örnekteki gibi şekiller çiziniz.

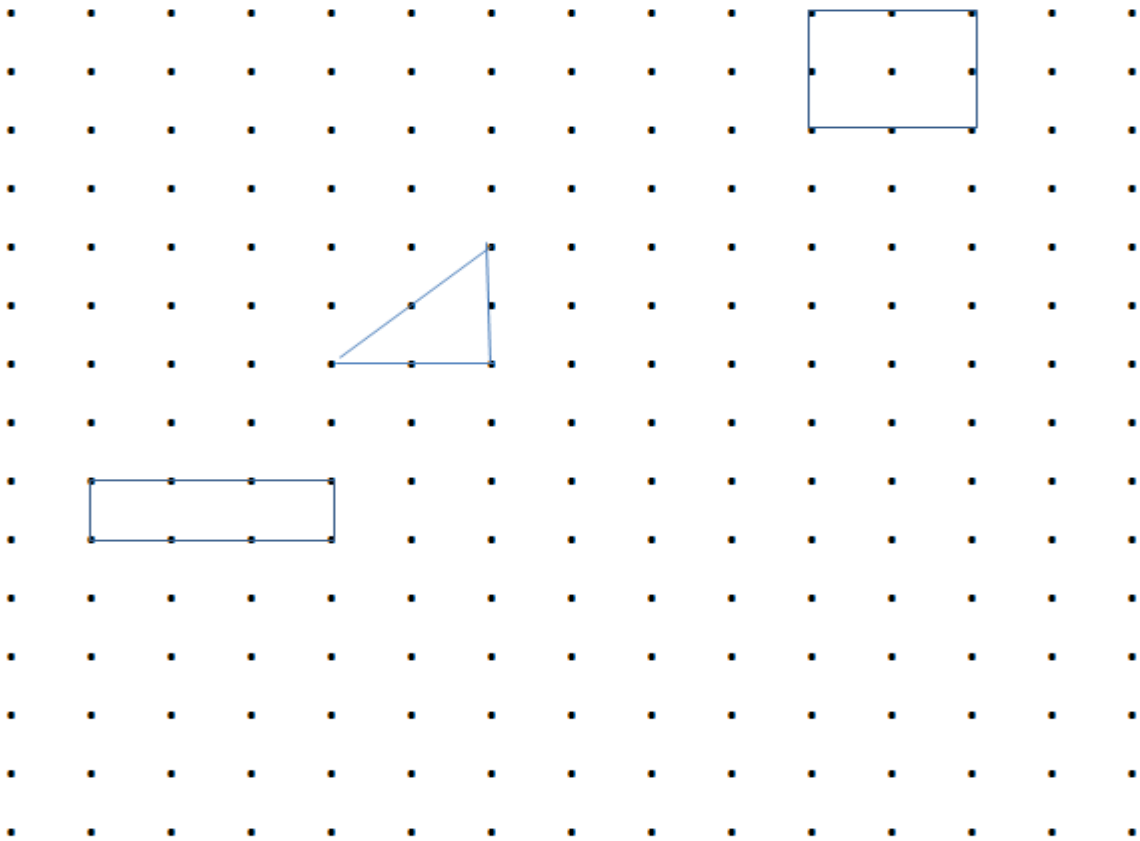

Eşleştirelim.

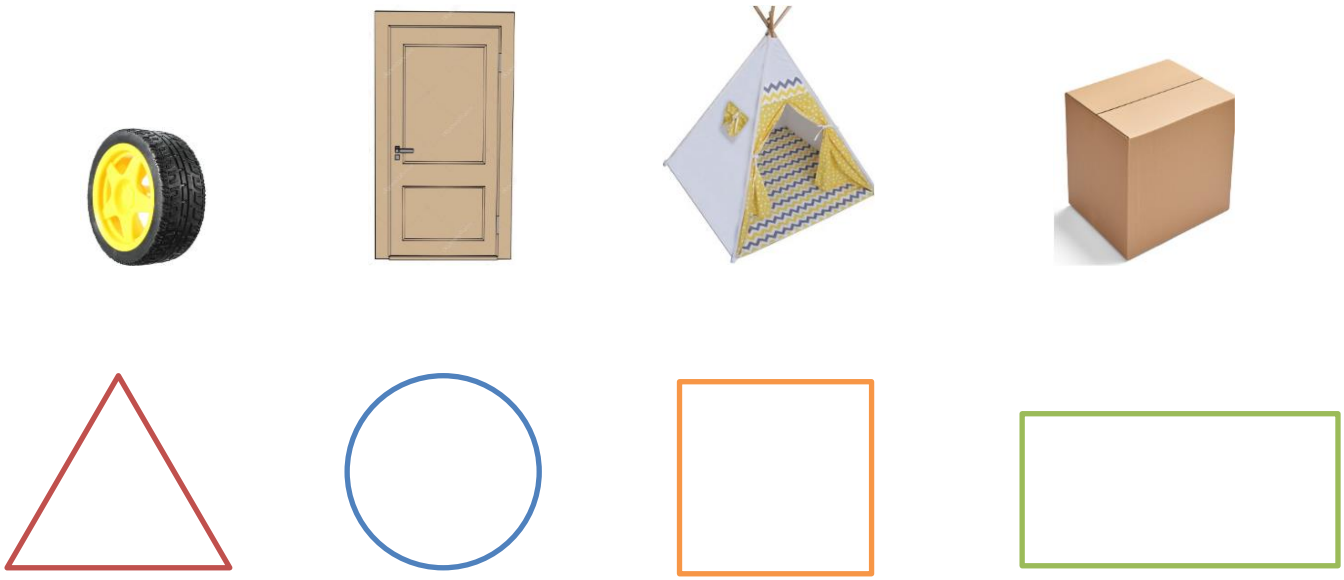

ALL RIGHTS COPYRIGHT RESERVED

Mustafa Kabul