3. SINIF

MATEMATİK DERSİ 33. HAFTA ÇALIŞMA KAĞIDI

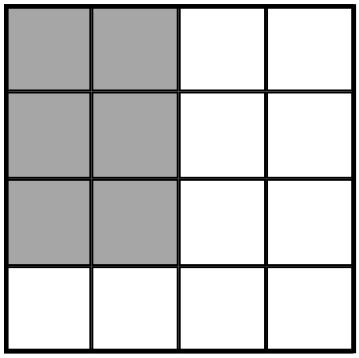

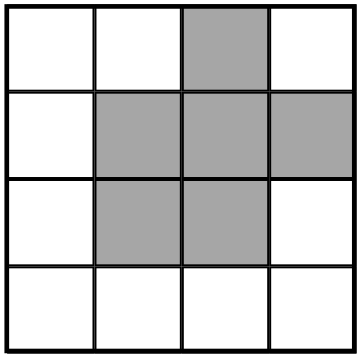

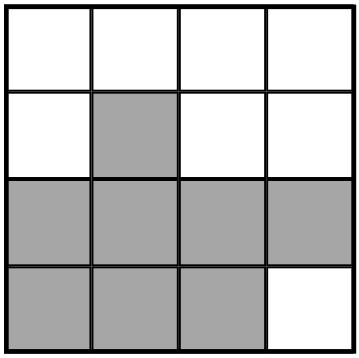

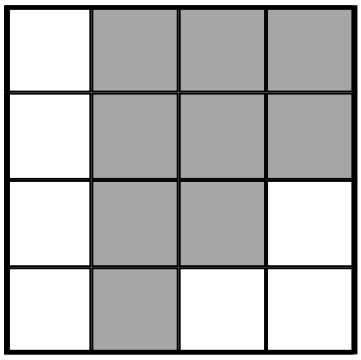

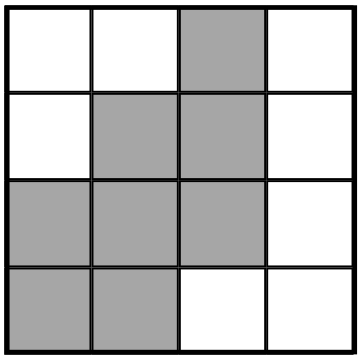

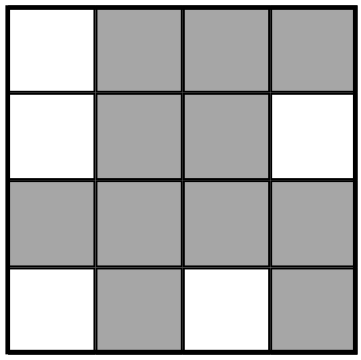

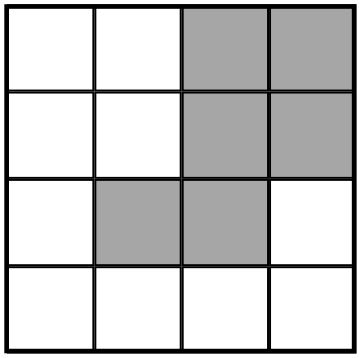

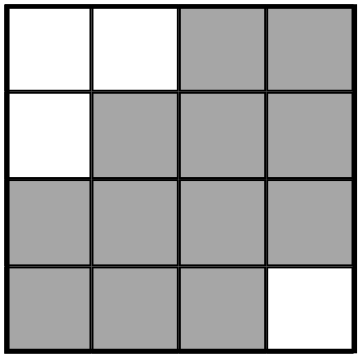

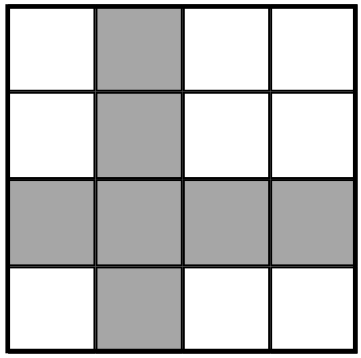

- **Aşağıdaki verilen eş karelerden oluşmuş şekillerde boyalı alanların kaç birim kare alan kapladığını sayarak altlarına yazalım.**

- **Aşağıdaki verilen her biri eş birim karelerden oluşan şekillerin altlarında yazan alan kadarını boyayalım.**

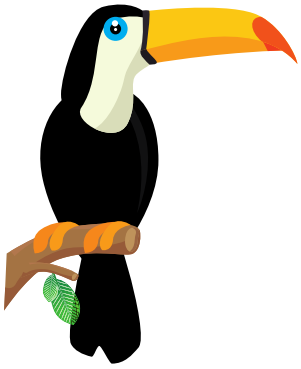

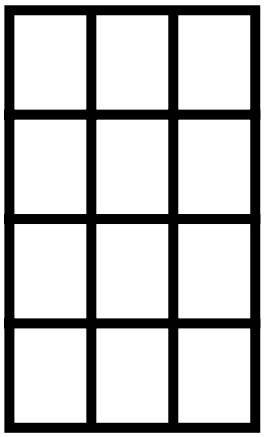

11 birim

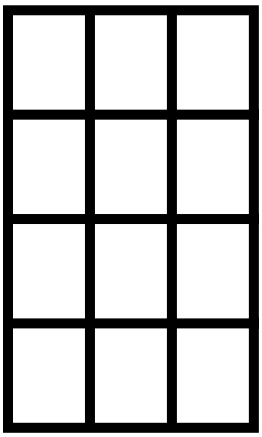

2 birim

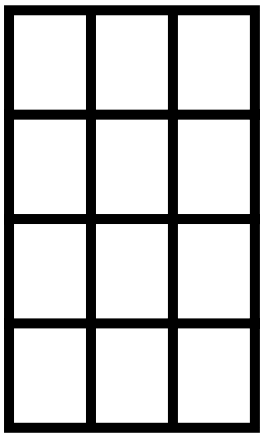

12 birim

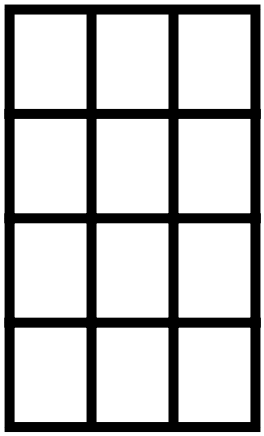

5 birim

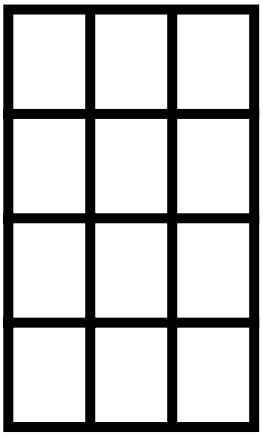

7 birim

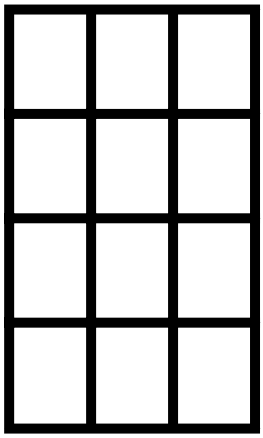

4 birim

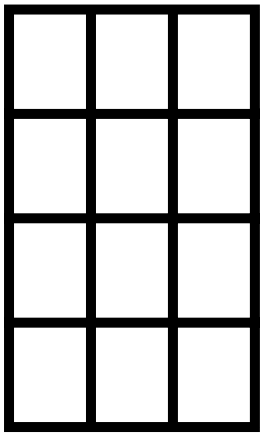

6 birim

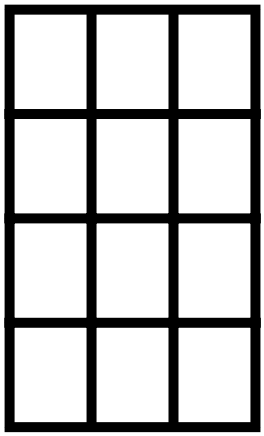

8 birim

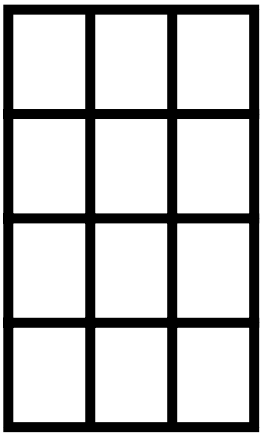

10 birim

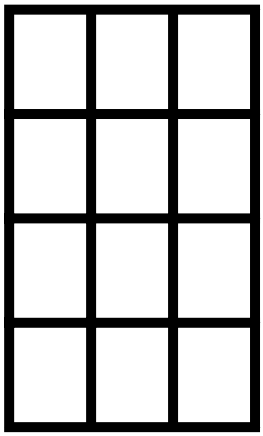

9 birim

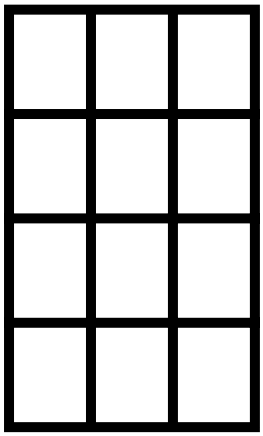

3 birim

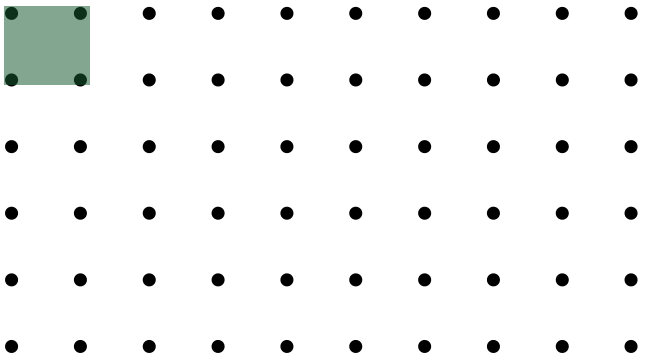

- **Aşağıdaki şekillerin alanlarını, verilen birim şekilleri kullanarak bulalım.**

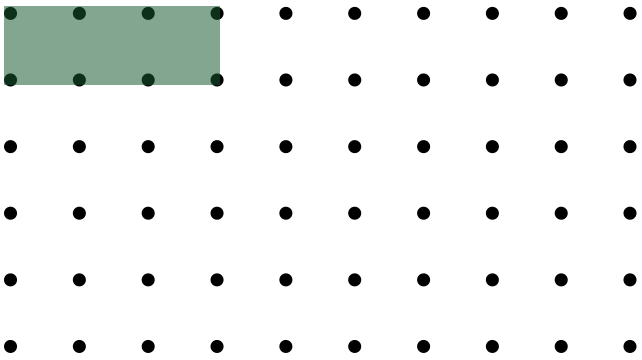

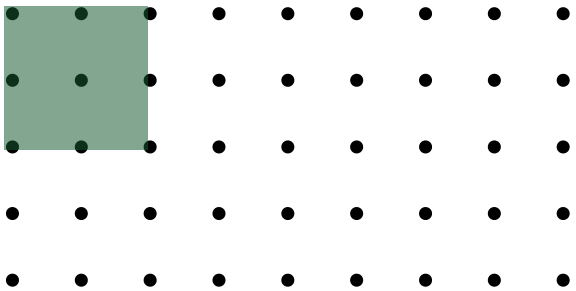

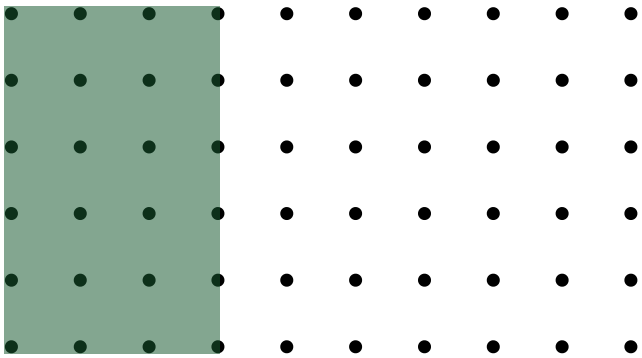

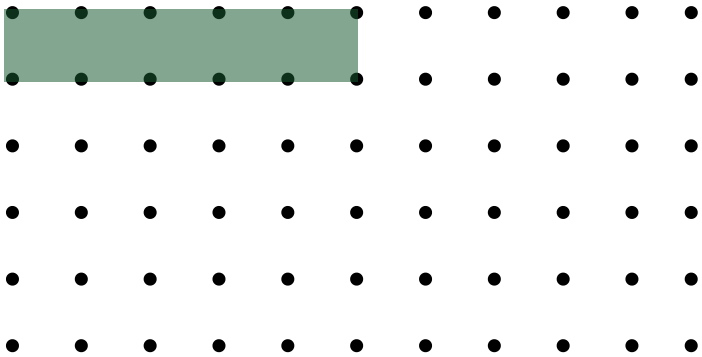

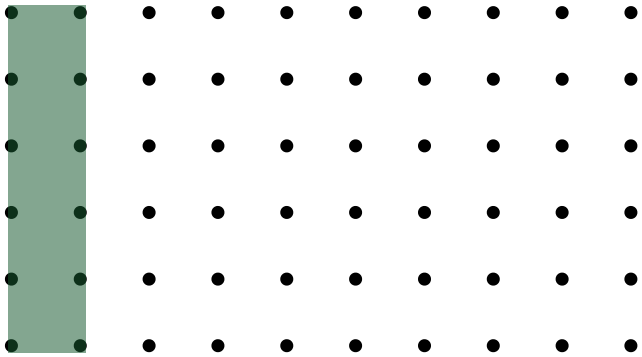

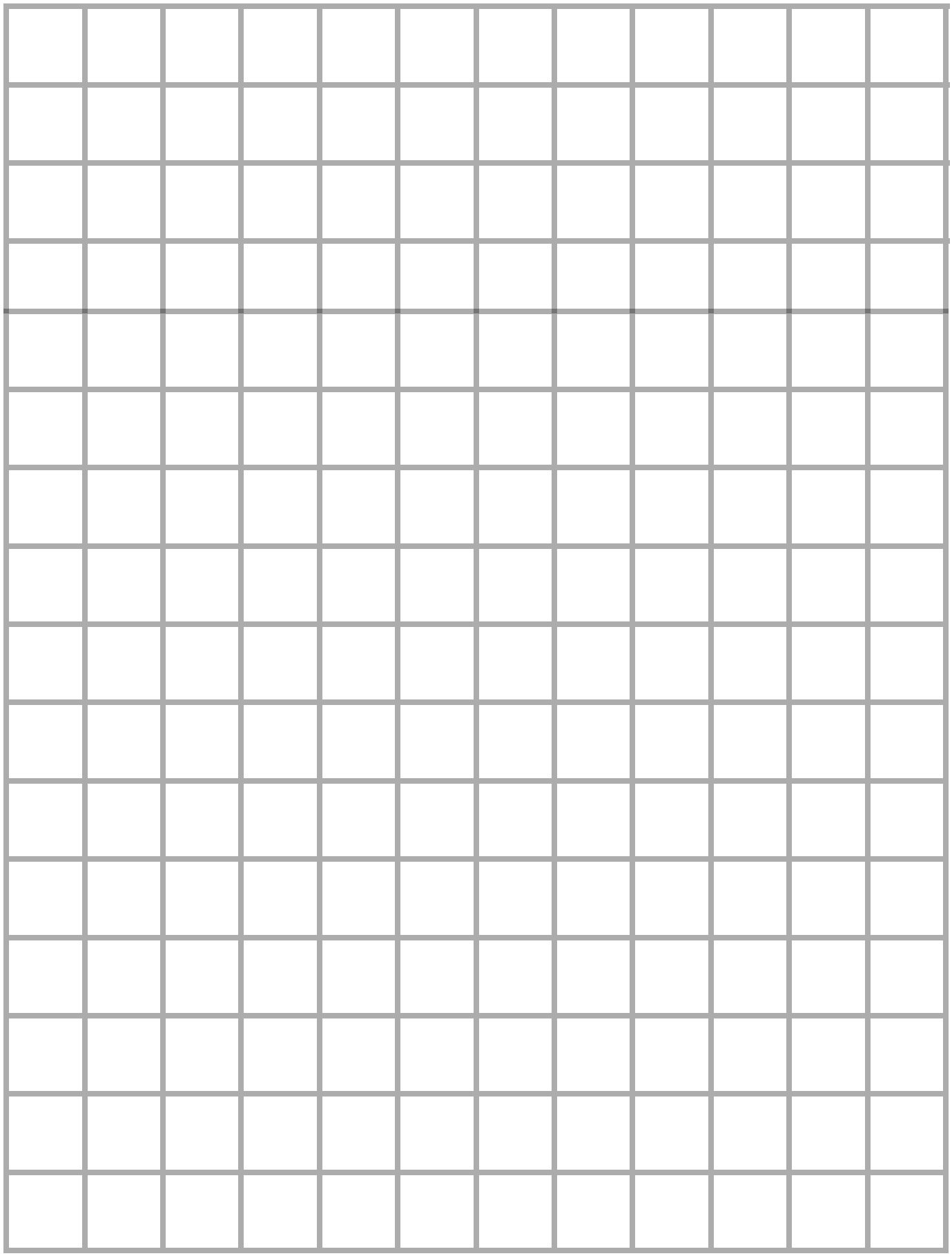

- **Aşağıda verilmiş her biri eş karelerden oluşan şekle farklı büyüklüklerde alanlar çizip boyayalım, kaç birimden oluştuğunu üzerlerine yazalım.**