2. Sınıf

MATEMATİK

Adı ve Soyadı : .....
Sınıfı : ..... Numarası : .....

NESNE SAYISINI TAHMİN ETME

➤Aşağıda verilen varlık ve nesneleri önce sayılarını tahmin edip yazalım. Sonra sayarak kontrol edelim ve gerçek sonucu yazalım.

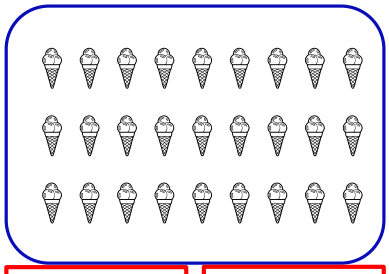

....

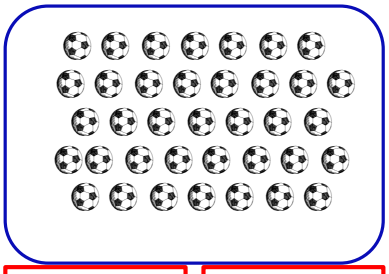

....

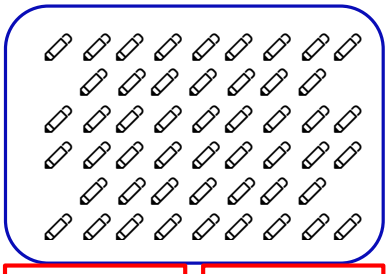

....

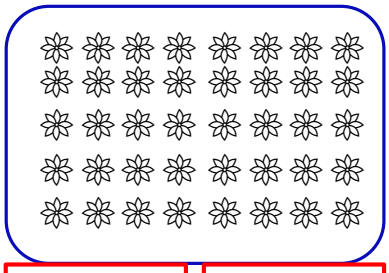

....

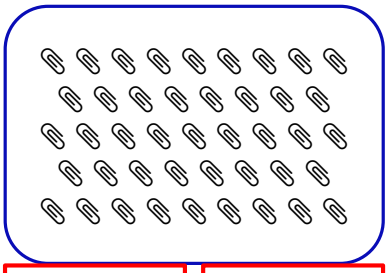

....

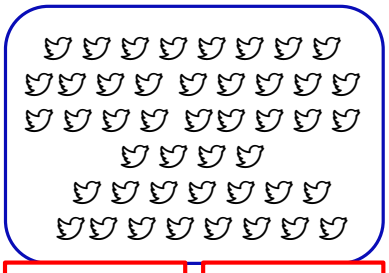

....

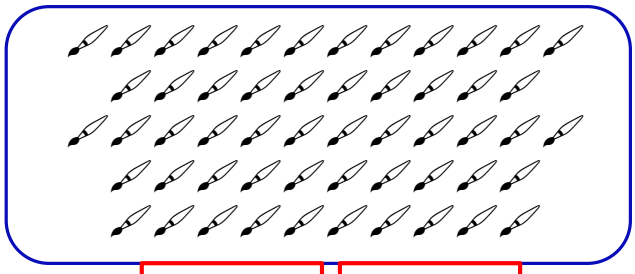

....

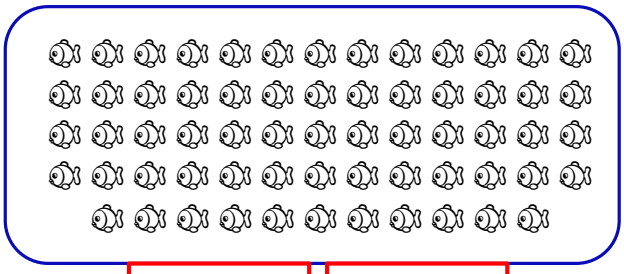

....

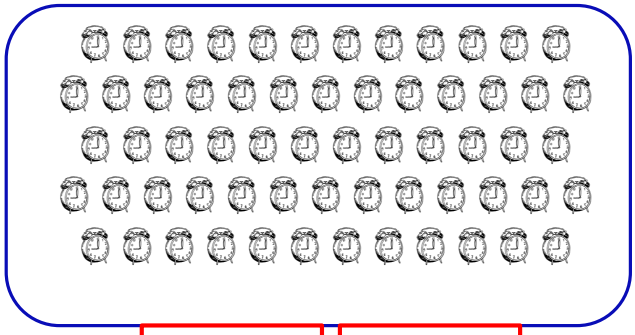

....

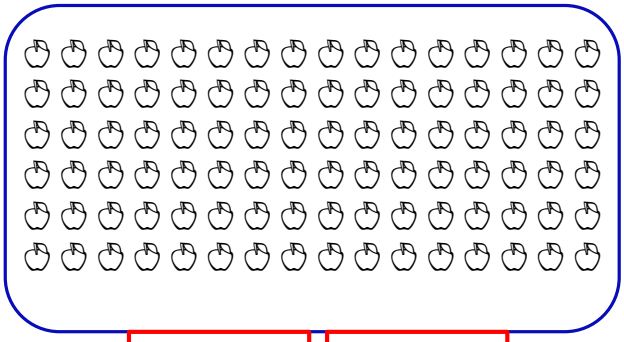

....