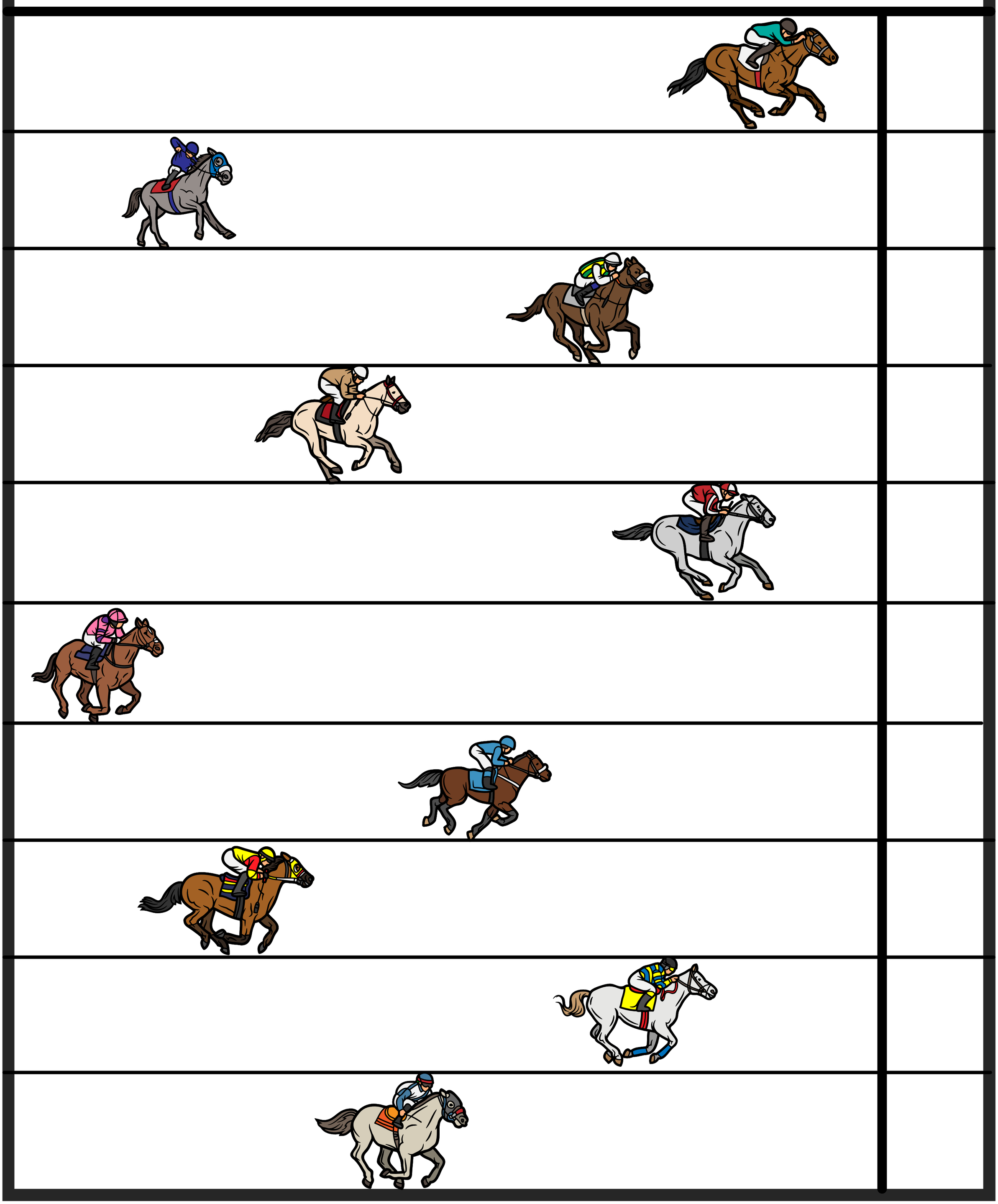

AŞAĞIDAKİ AT YARIŞINDA JOKEYLERİN KAÇINCI OLDUKLARINI BULALIM. KARŞILARINA ALTTAKİ SAYILARI KESEREK, YAPIŞTIRALIM.

1.	2.	3.	4.	5.	6.	7.	8.	9.	10.

@esra_ogretmenimm