A) Aşağıdaki işlemleri örnekteki gibi yapalım.

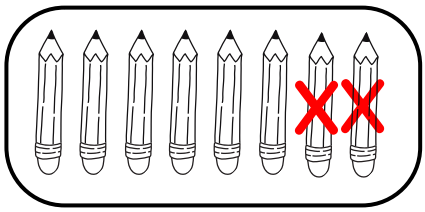

2 tane kalemimi kaybettim.
Kaç tane kaldı?

$$\begin{array}{r} 8 \\ -\ 2 \\ \hline 6 \end{array}$$

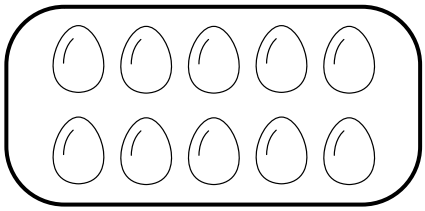

5 tane yumurta kırıldı.
Kaç tane kaldı?

$$\begin{array}{r} \square \\ -\ \square \\ \hline \square \end{array}$$

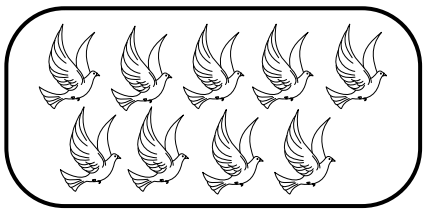

6 tane kuş uçtu.
Kaç tane kaldı?

$$\begin{array}{r} \square \\ -\ \square \\ \hline \square \end{array}$$

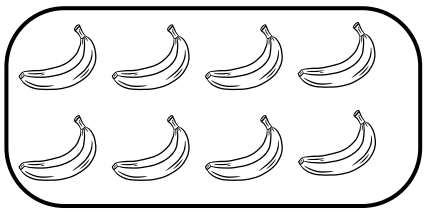

4 tane muzu yedik.
Kaç tane kaldı?

$$\begin{array}{r} \square \\ -\ \square \\ \hline \square \end{array}$$

B) Aşağıdaki işlemleri örnekteki gibi yapalım.

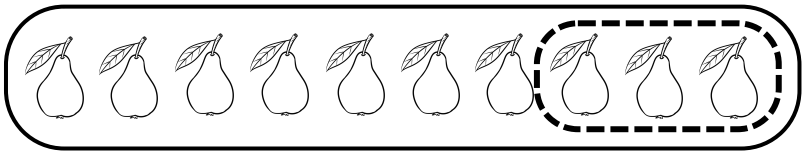

→ 10-3= **7**

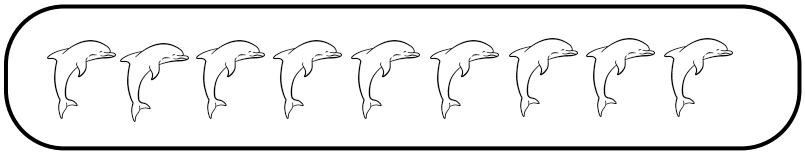

→ 9-3= ☐

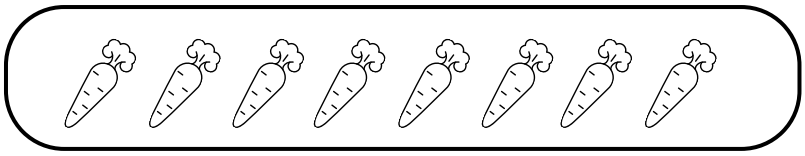

→ 8-5= ☐

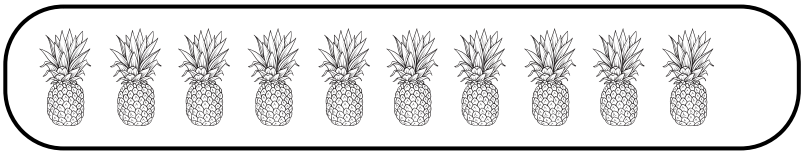

→ 10-8= ☐

C) Aşağıdaki işlemleri örnekteki gibi yapalım.

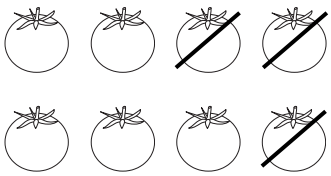

8-3= ☐

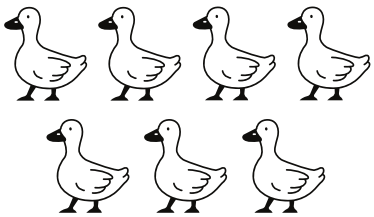

7-6= ☐

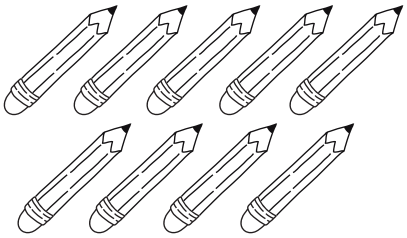

9-4= ☐

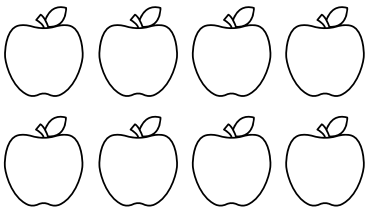

8-5= ☐

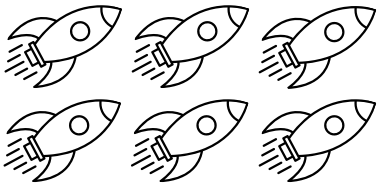

6-2= ☐

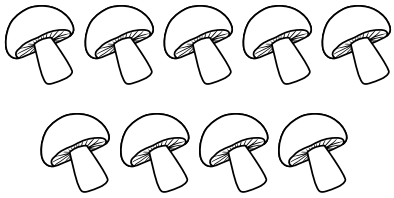

9-7= ☐

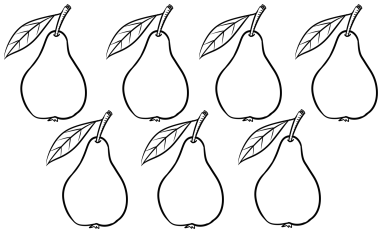

7-5= ☐

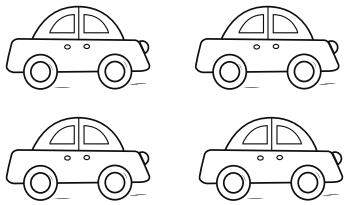

4-1= ☐

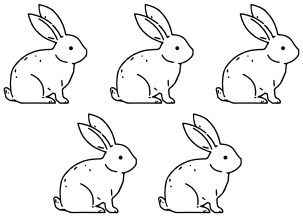

5-3= ☐

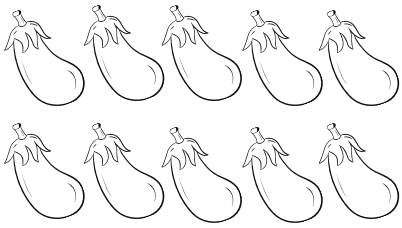

10-2= ☐

@esra_ogretmenimm