MATEMATİK

2·SINIF

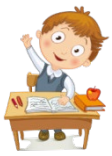

Adı Soyadı : .....

Numarası : .....

Konu: Yapılar Oluşturalım

Aşağıdaki görselde geometrik şekillerin kaçar tane olduklarını yazınız.

Kare: ..... tane

Dikdörtgen: .....tane

Üçgen: ..... tane

Çember: ..... tane

Daire: ..... tane

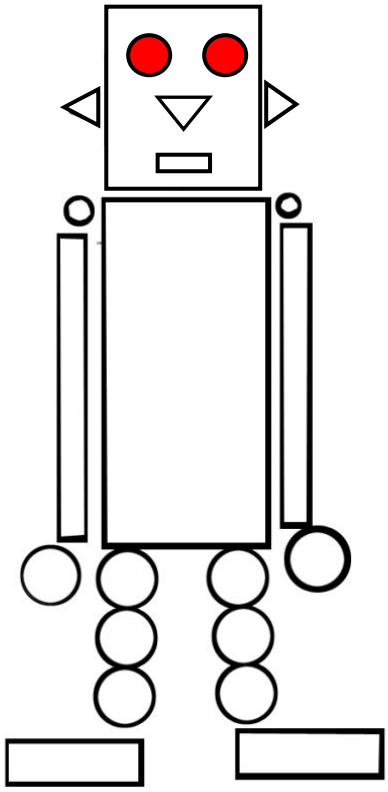

Aşağıdaki geometrik cisimlerden yararlanarak hangi şekil çizilmiştir? Boyayalım.

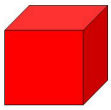	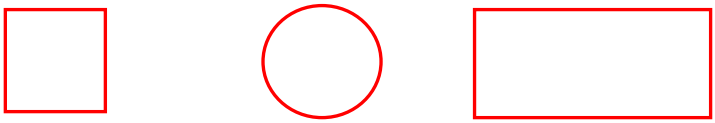
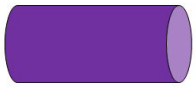	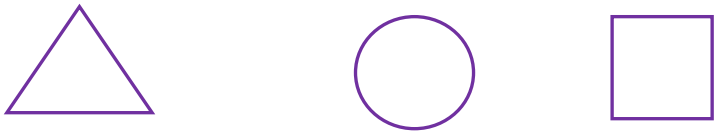
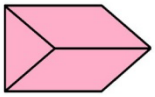	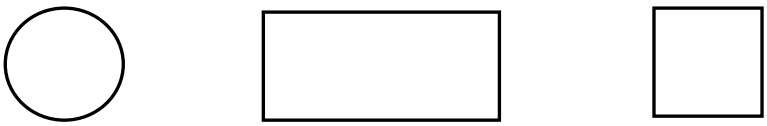
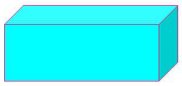	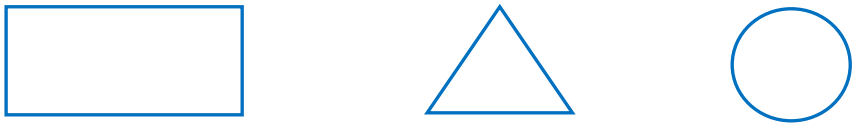

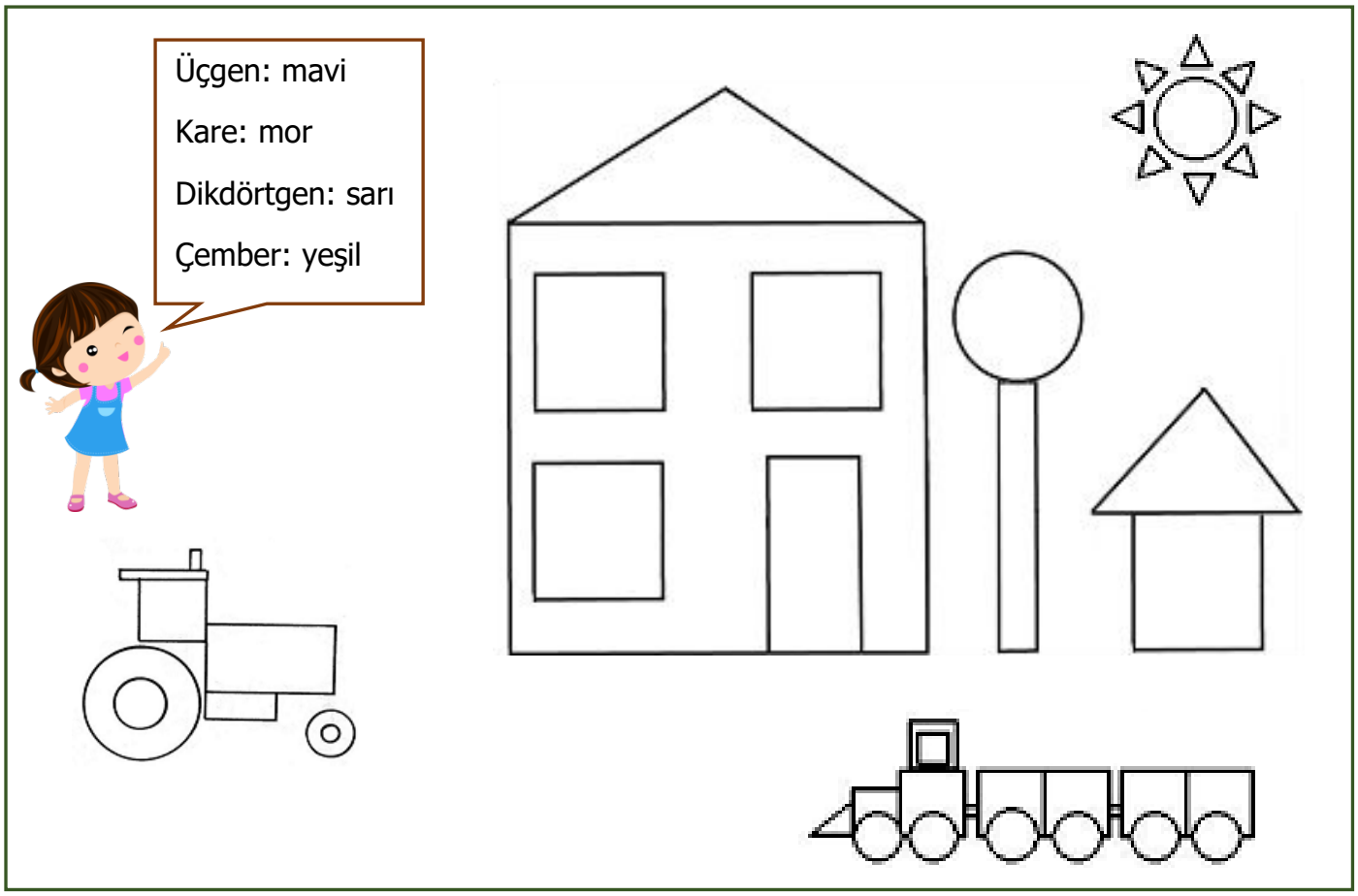

Aşağıdaki görselde kullanılan geometrik şekilleri istenen renklerde boyayınız.

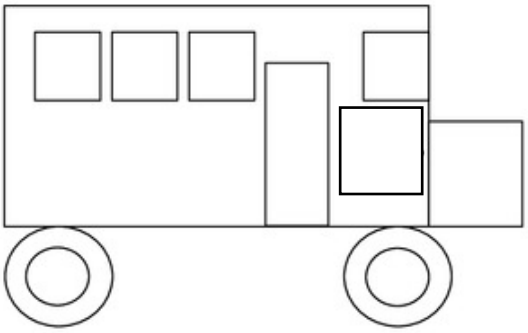

Aşağıdaki görselde hangi geometrik şekil kullanılmamıştır?

A) kare
B) çember
C) üçgen

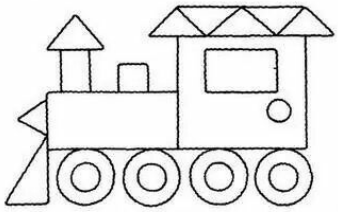

Aşağıdaki görselde en fazla hangi geometrik şekil kullanılmıştır?

A) kare
B) çember
C) üçgen