BULALIM SAYALIM YAZALIM

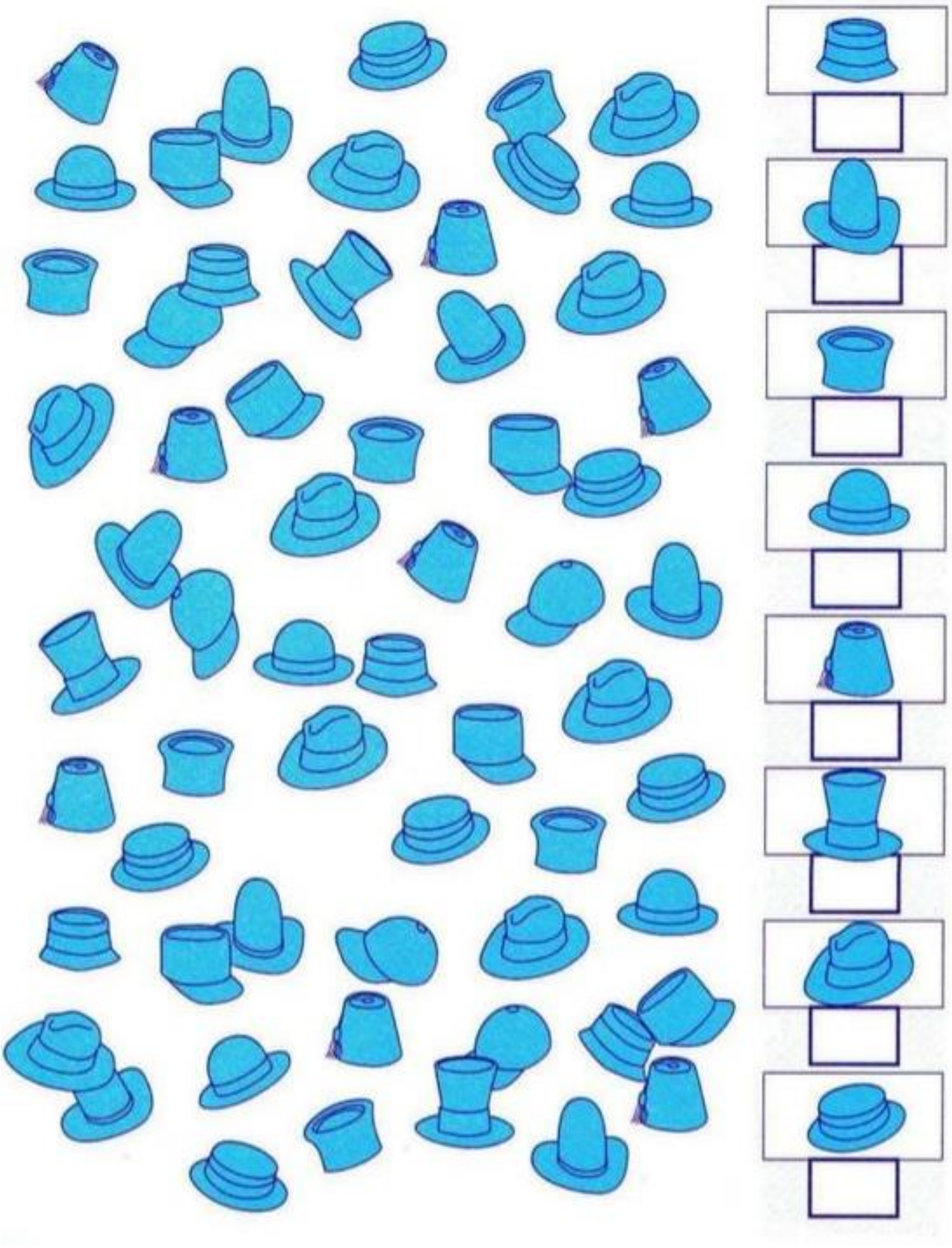

Şapkaların yönlerine dikkat edelim. Sayısını bulalım.

KAÇ TANE?

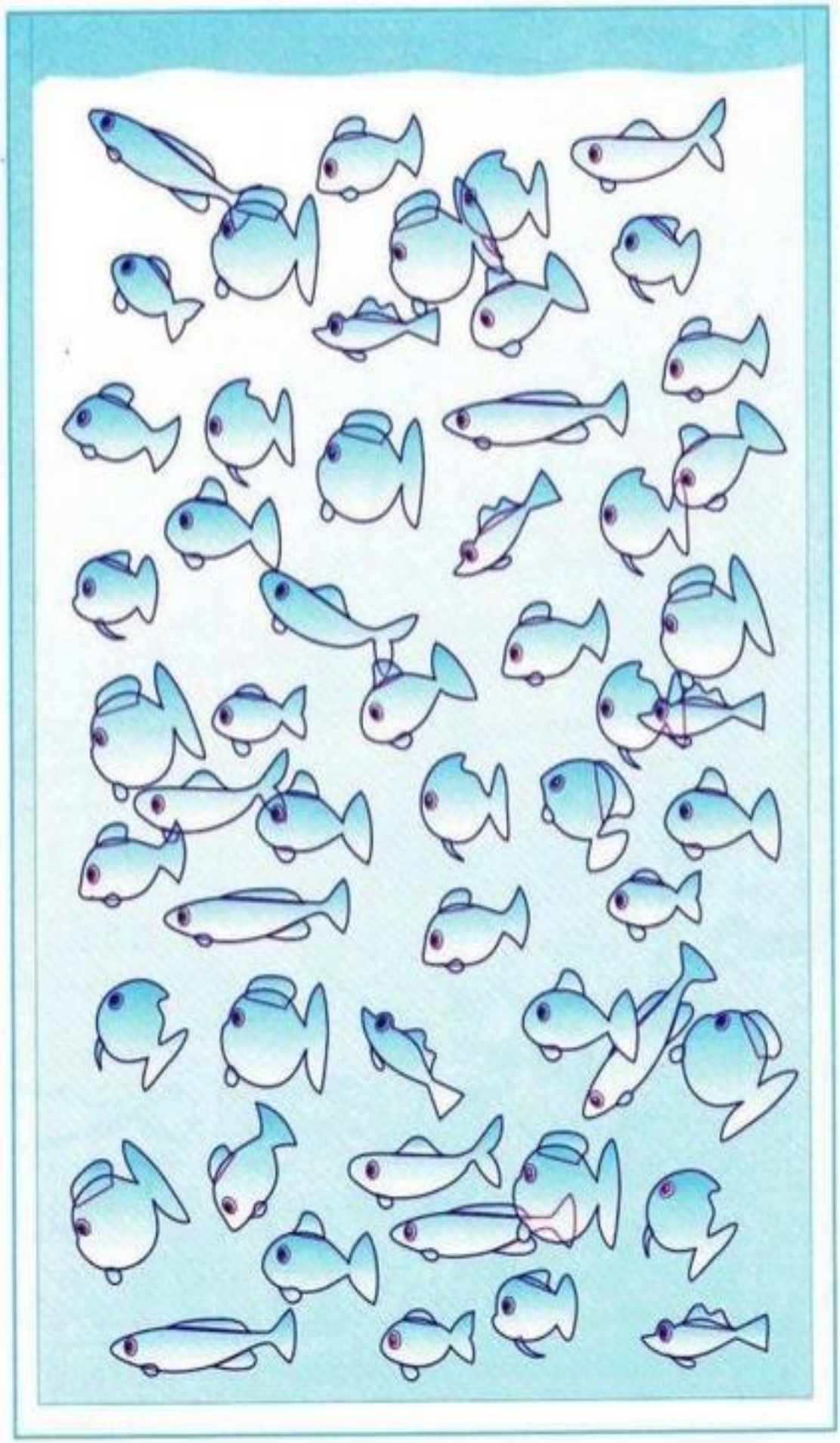

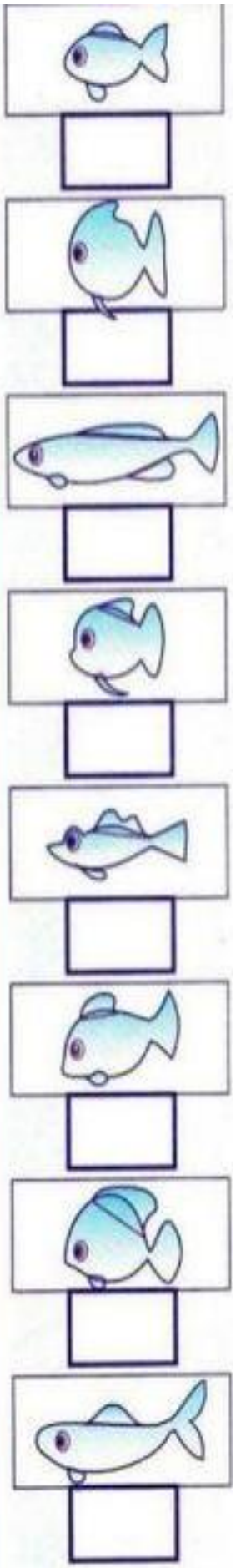

Balıkların yönlerine dikkat edelim. Sayalım, yazalım.