PARALARIMIZ

1.

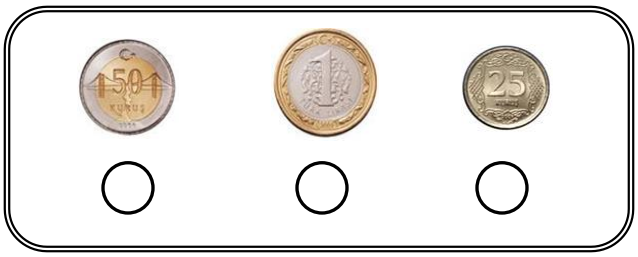

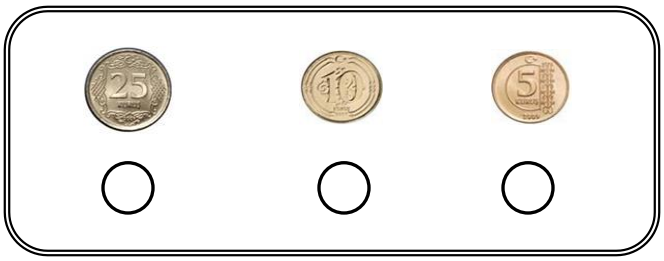

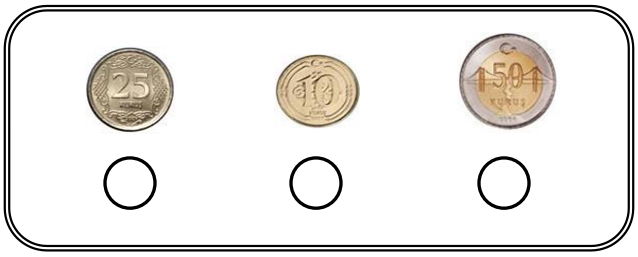

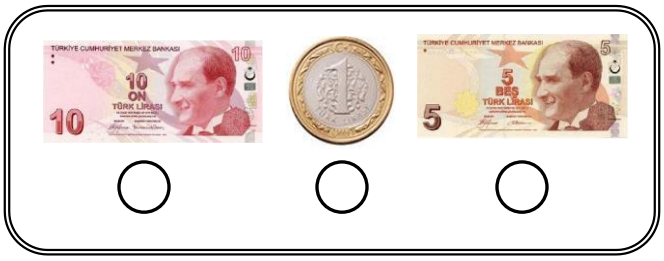

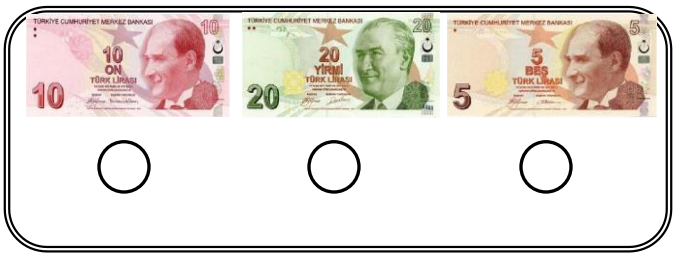

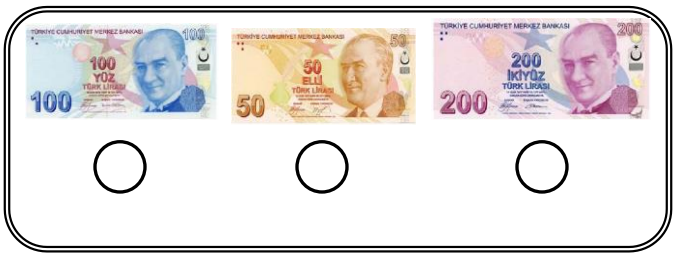

Etkinlik : Aşağıda gruplar halinde verilen paralardan değeri en fazla olanı işaretleyiniz.

1.

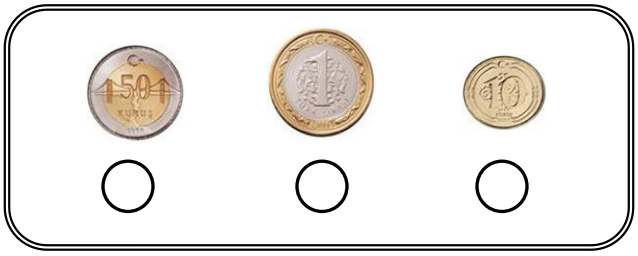

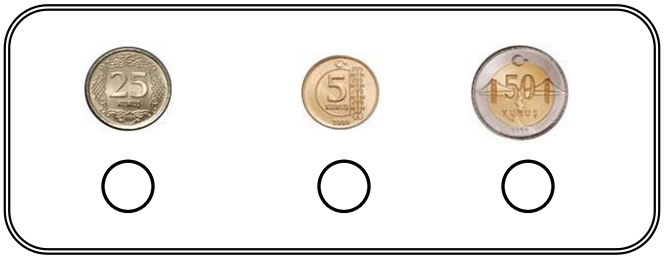

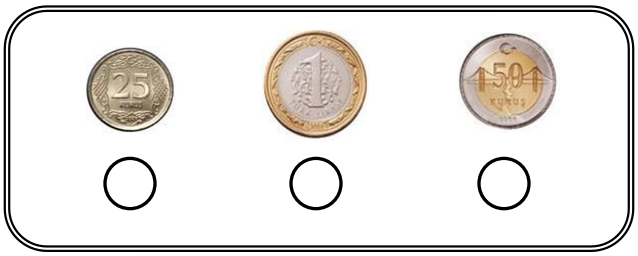

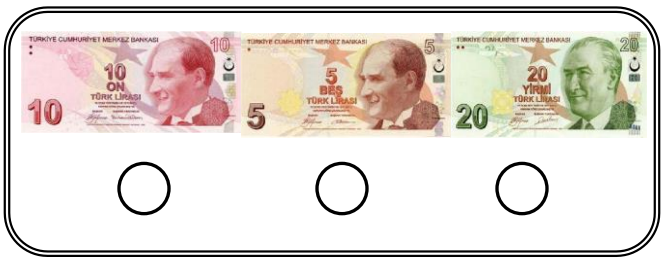

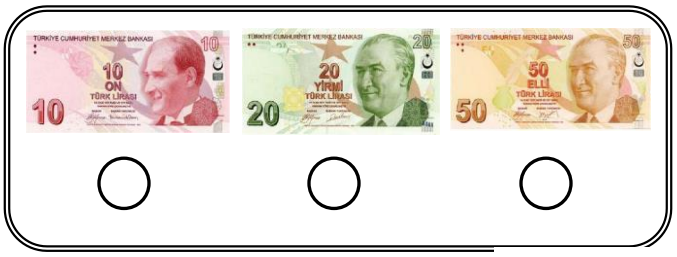

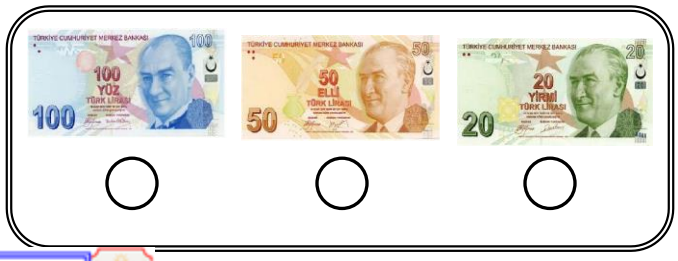

Etkinlik : Aşağıda gruplar halinde verilen paralardan değeri en az olanı işaretleyiniz.

www.mebders.com zmocit58