Adı : .....
Soyadı: .....

3. Sınıf
Matematik

Alan Ölçme-2

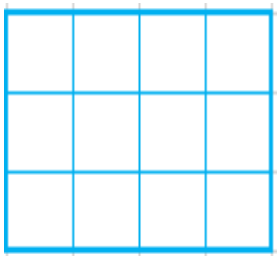

Aşağıdaki şekillerin alanlarını hesaplayınız.

Alan= 4 x 3

Alan= 12 birimkare

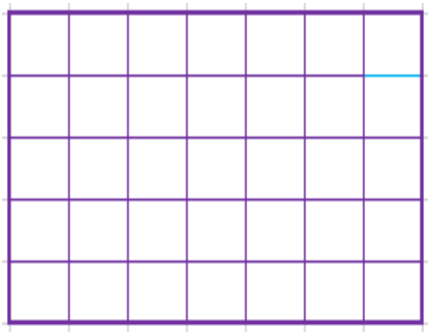

.....
.....

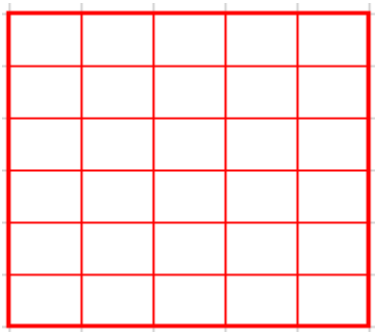

.....
.....

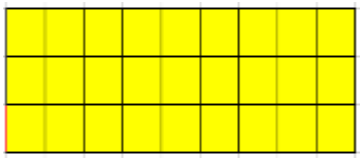

.....
.....

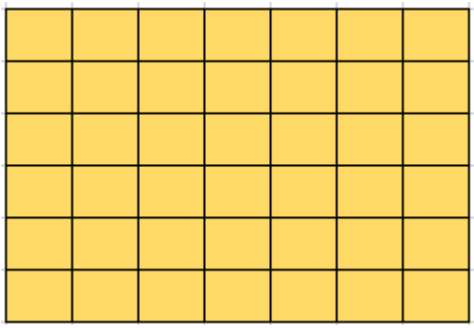

.....
.....

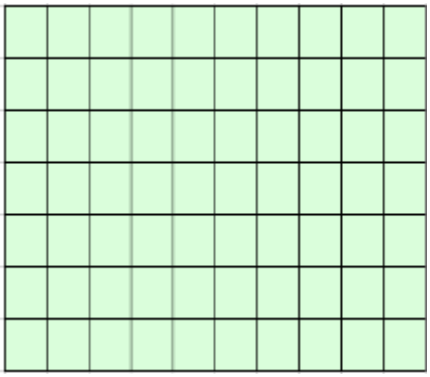

.....
.....

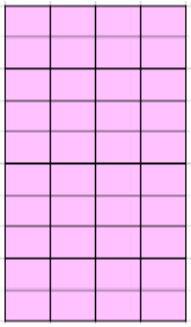

.....
.....

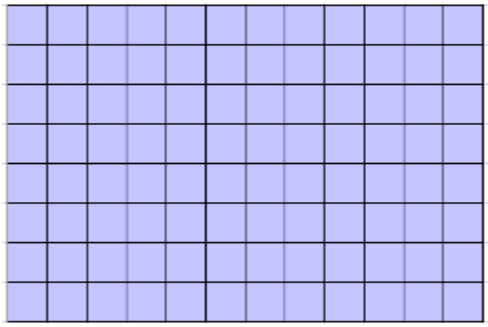

.....
.....

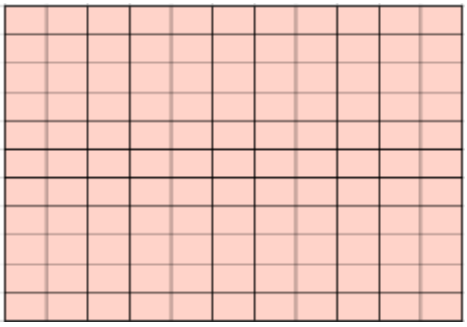

.....
.....

Mustafa Kabul

Adı : .....
Soyadı: .....

3. Sınıf
Matematik

Alan Ölçme-2

Aşağıdaki boyalı şekillerin alanlarını hesaplayınız.

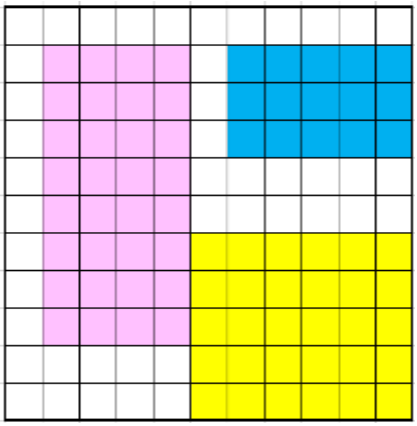

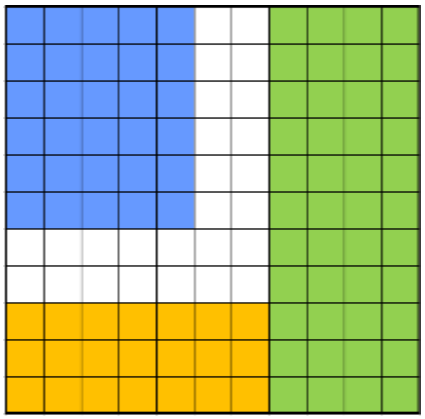

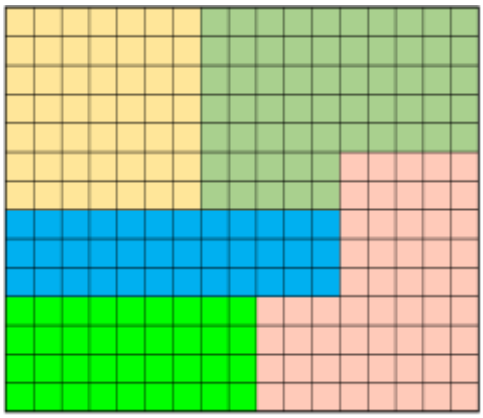

Aşağıdaki sarı renkli şeklin alanını hesaplayınız.

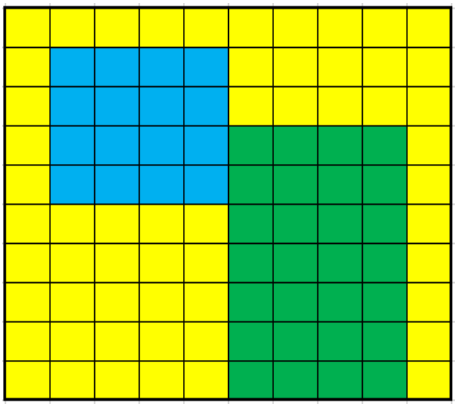

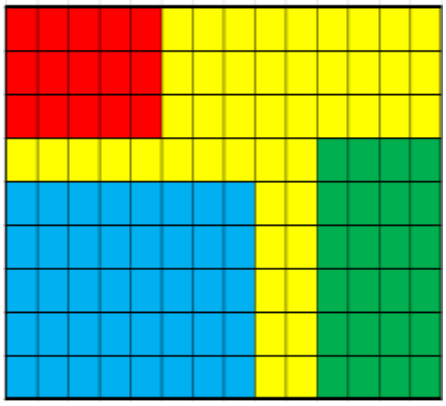

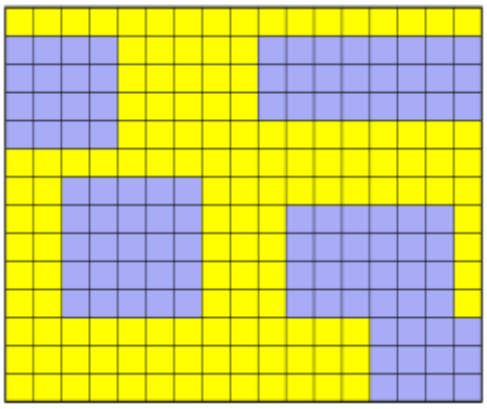

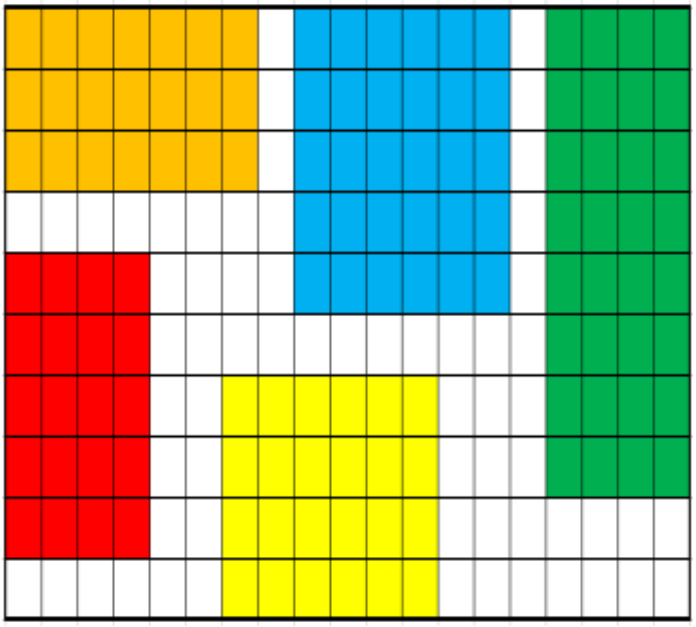

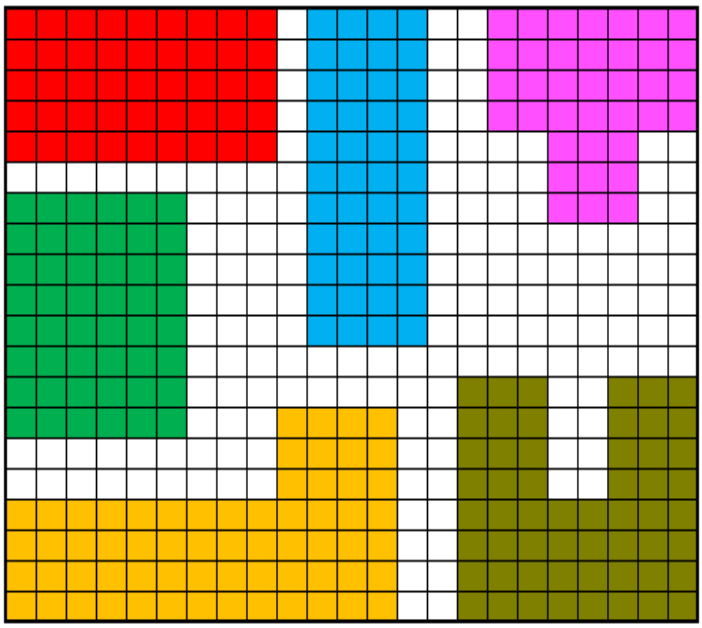

Boyalı alanlardan hangisi daha büyüktür?

COPYRIGHT

Mustafa Kabul