Adı : .....
Soyadı: .....

3. Sınıf
Matematik

Alan Ölçme-3

İstenilen birimkare kadar alan boyayınız.

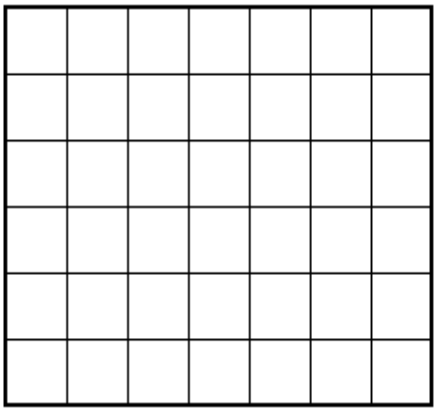

7 birimkare

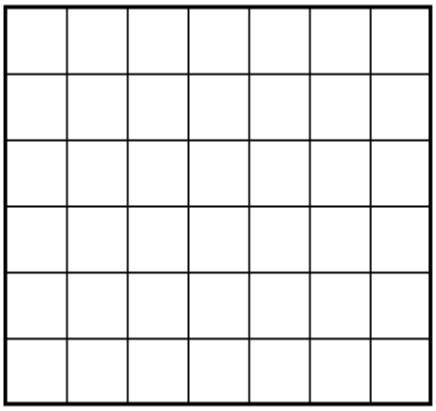

13 birimkare

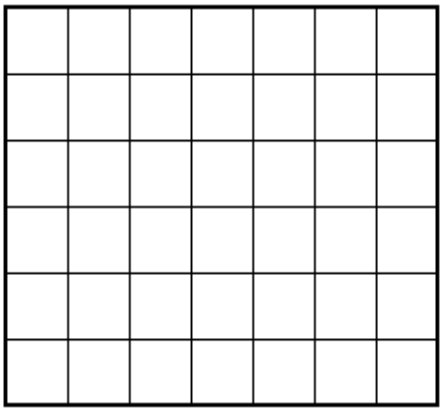

19 birimkare

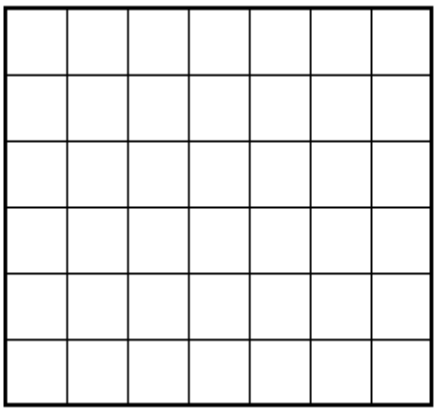

27 birimkare

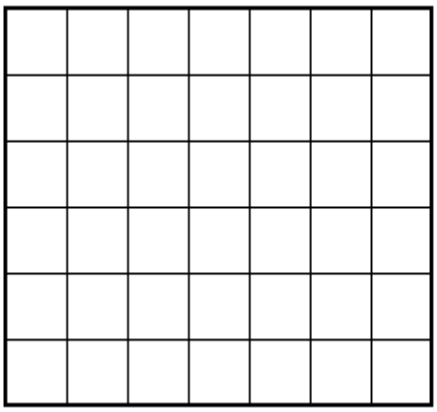

35 birimkare

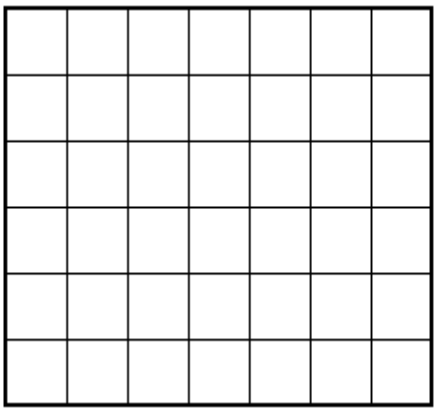

41 birimkare

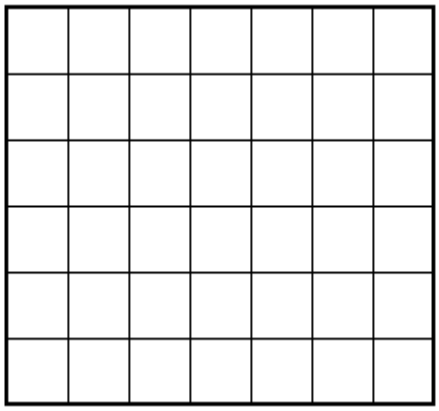

5 birimkare

7 birimkare

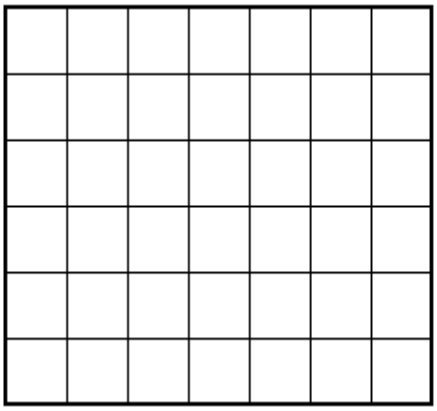

6 birimkare

11 birimkare

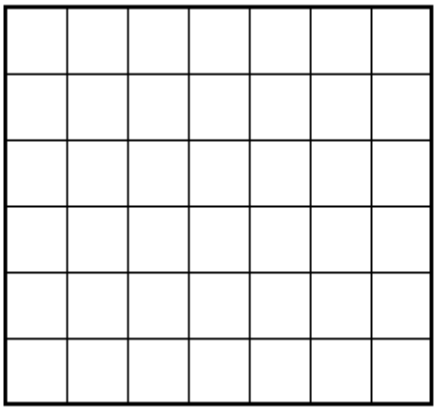

14 birimkare

19 birimkare

Mustafa Kabul

Adı : .....
Soyadı: .....

3. Sınıf
Matematik

Alan Ölçme-3

İstenilen alanları önce çizelim, sonra boyayalım.

2x3 birimkare

4x3 birimkare

6x2 birimkare

2x3 birimkare

4x3 birimkare

6x2 birimkare

2x3 birimkare

4x2 birimkare

5x5 birimkare

8x3 birimkare

7x4 birimkare

4x4 birimkare

COPYRIGHT

Mustafa Kabul