Adı:

Soyadı:

MATEMATİK - ONLUK BİRLİK ETKİNLİĞİ - 1

Nesne sayısı 100'den az olan bir çokluğu model kullanarak onluk ve birlik gruplara ayırır, sayı ile ifade eder.

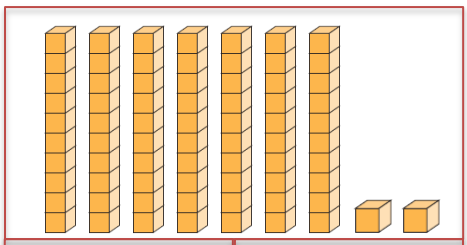

Onluk ve birlik blokları ile ifade edilen sayıları bulup yazınız.

7 onluk	2 birlik

72

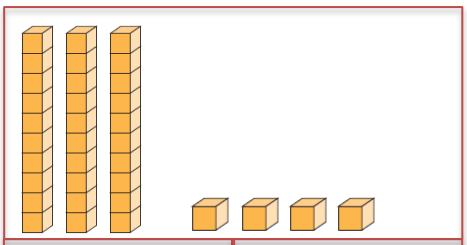

..... onluk	..... birlik

.....

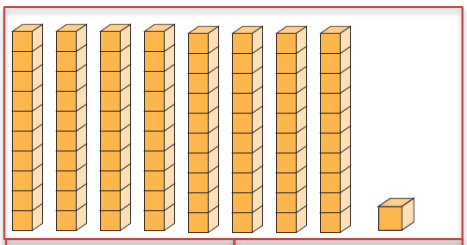

..... onluk	..... birlik

.....

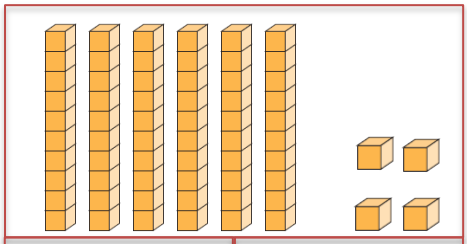

.....onluk	..... birlik

.....

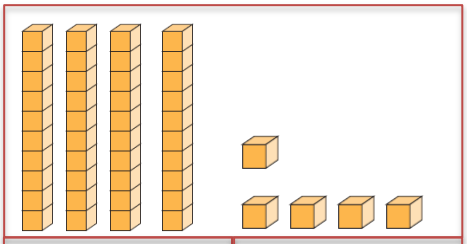

..... onluk	..... birlik

.....

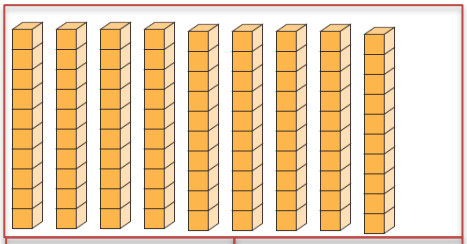

..... onluk	..... birlik

.....

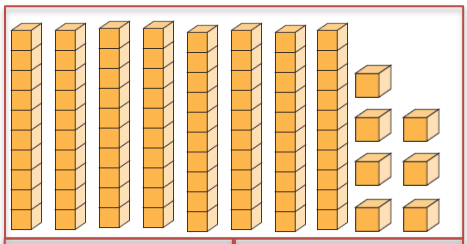

.....onluk	..... birlik

.....

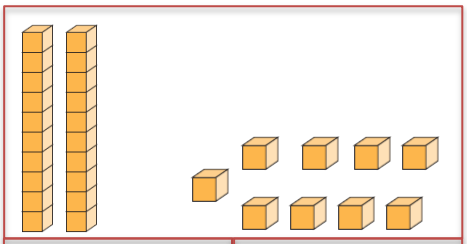

..... onluk	..... birlik

.....

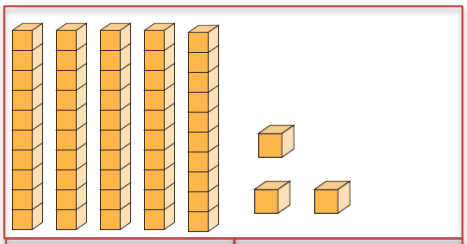

..... onluk	..... birlik

.....

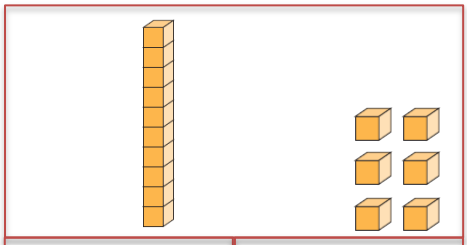

.....onluk	..... birlik

.....

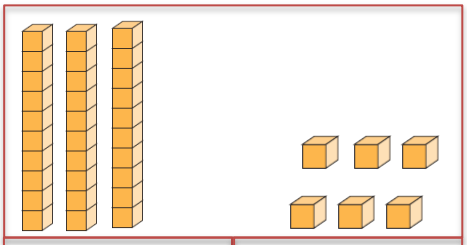

..... onluk	..... birlik

.....

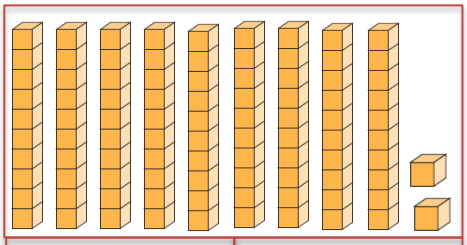

..... onluk	..... birlik

.....

Onluk birlik şeklinde verilen sayıları bulup yazınız.

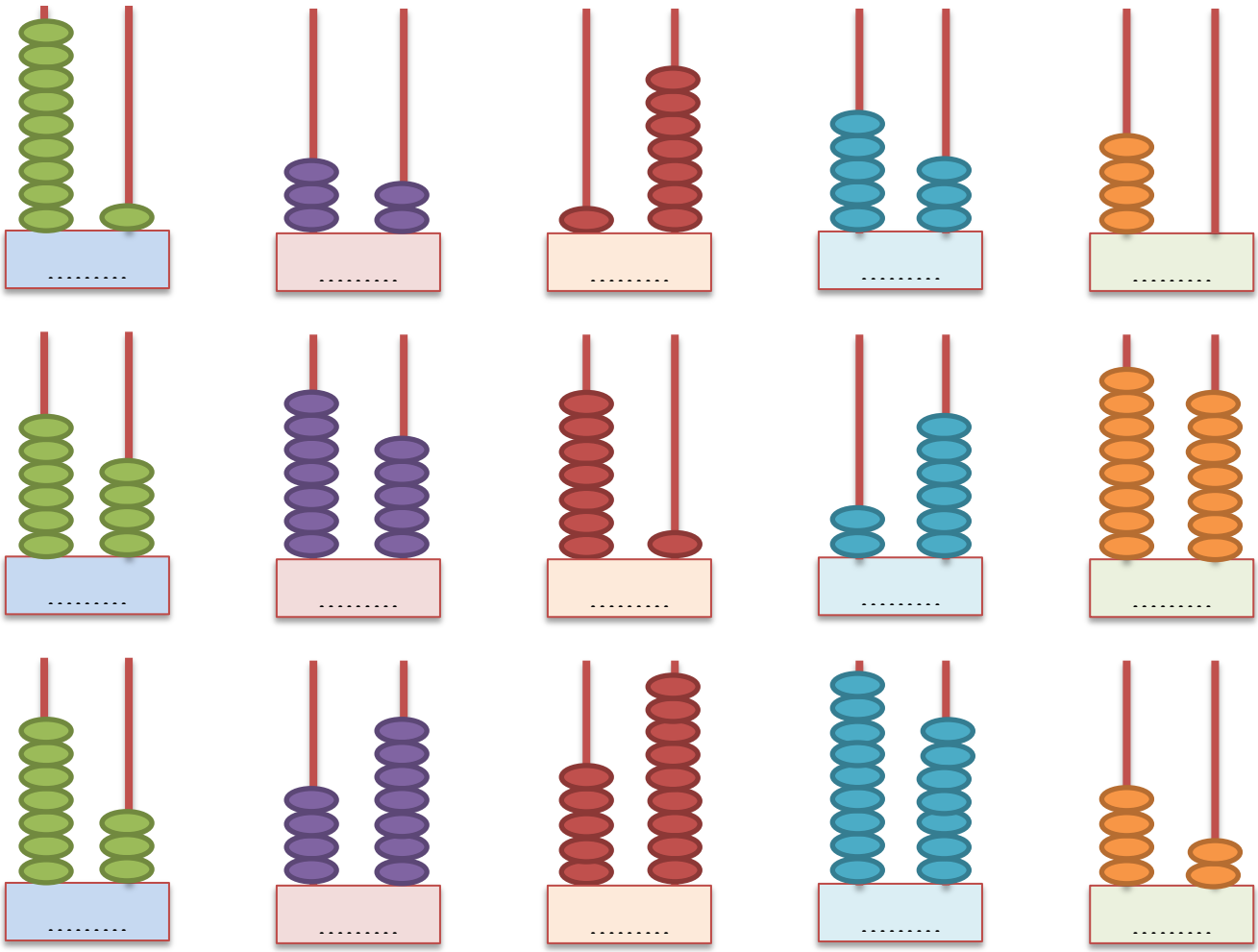

Verilen sayıları onluk birlik şeklinde gösteriniz.

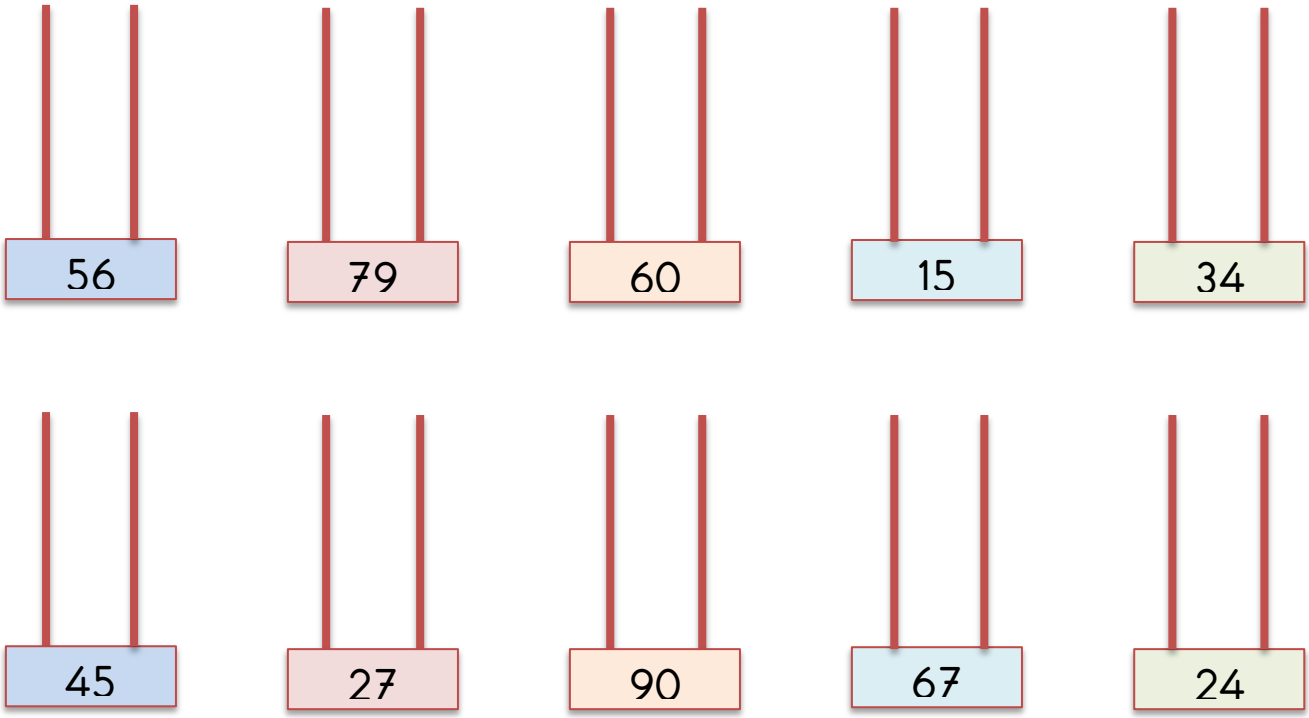