Ad Soyadı	DOĞAL SAYILARDA ONLUĞA YUVARLAMA	Veli imzası

Verilen sayıların önündeki ve arkasındaki onlukları yazınız.

150 156 160	..... 345	..... 789	..... 201 .....
..... 1413	..... 6948	..... 1114	..... 5412 .....
..... 8051	..... 9143	..... 3129	..... 1532 .....
..... 4891	..... 6381	..... 1673	..... 1897 .....

Verilen sayıların, sayı doğrusu üzerinde hangi boşlukta olduğunu gösterin.

3445

3400 3410 3420 3430 3440 ✕ 3450 3460 3470 3480 3490 3500

6019

....

1521

....

8993

....

MAHMUT ÇÜRÜK ÇALIŞMALARI

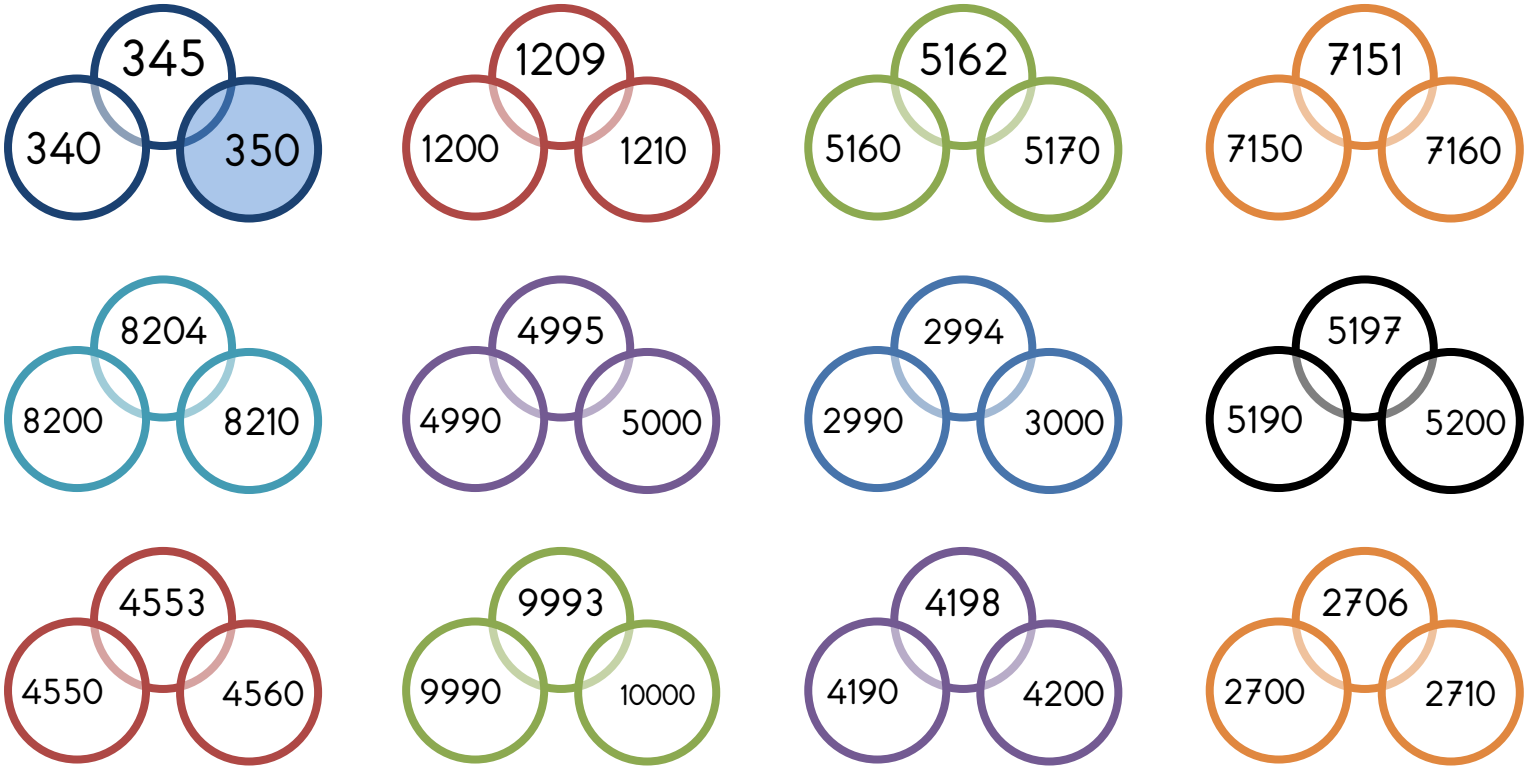

Verilen sayıları en yakın onluğa yuvarlanmış halini örnekteki gibi boyayınız.

Aşağıda verilen sayıları en yakın onluğa yuvarlayın.

5642 ⇨ 5640	8955 ⇨	1023 ⇨ .....
9934 ⇨	7471 ⇨	8005 ⇨ .....
9618 ⇨	6386 ⇨	9169 ⇨ .....
1096 ⇨	2142 ⇨	5554 ⇨ .....
7625 ⇨	4998 ⇨	6439 ⇨ .....
8264 ⇨	9101 ⇨	5927 ⇨ .....
3373 ⇨	1209 ⇨	9995 ⇨ .....

MAHMUT ÇÜRÜK ÇALIŞMALARI