4. SINIF – MATEMATİK – AÇILAR ETKİNLİĞİ – 2

Açı	Açının adı	Açının türü
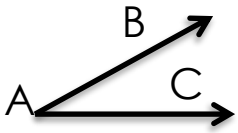	BAC açısı $\widehat{BAC}$	DAR AÇI
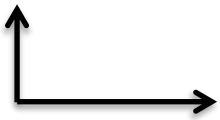	....	.....
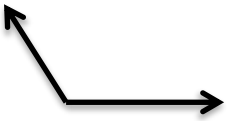	....	.....
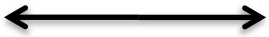	....	.....
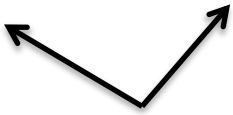	....	.....
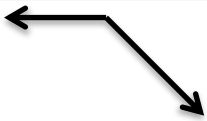	....	.....
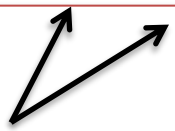	....	.....
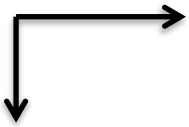	....	.....
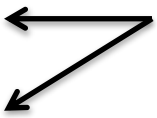	....	.....

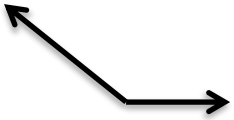	....	.....
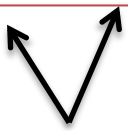	....	.....
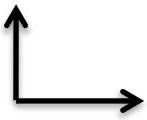	....	.....
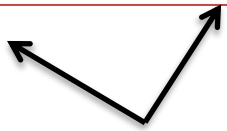	....	.....
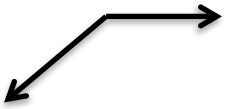	....	.....
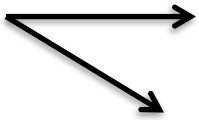	....	.....
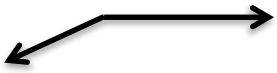	....	.....
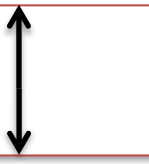	....	.....

Yukarıda verilen açılara örnekteki gibi isim verin, türlerini yazın.