MATEMATİK

3 • SINIF

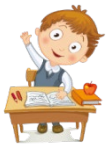

Adı Soyadı : .....

Numarası : .....

Konu: Kesirler (Paydası 10 ve 100 Olan Kesirlerin Birim Kesirlerini Gösterme) Etkinliği

$\frac{4}{10}$ verilen kesri model üzerinde göstererek, sayı doğrusunda belirtiniz

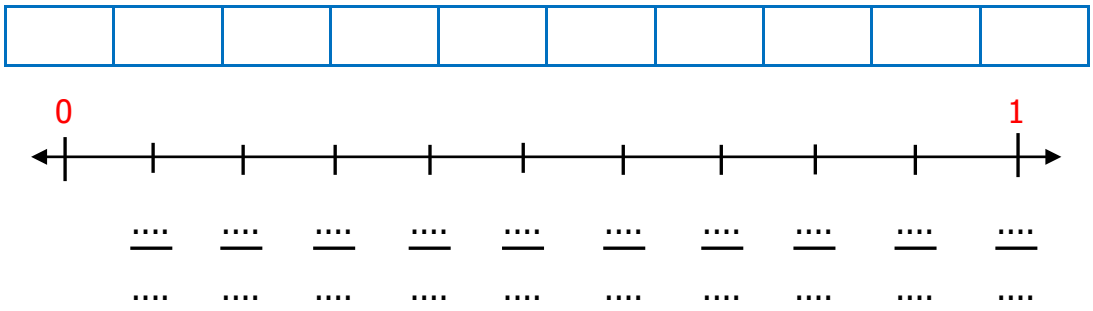

$\frac{4}{10}$ kesrinin birim kesrini modelle ve sayı doğrusunda gösteriniz.

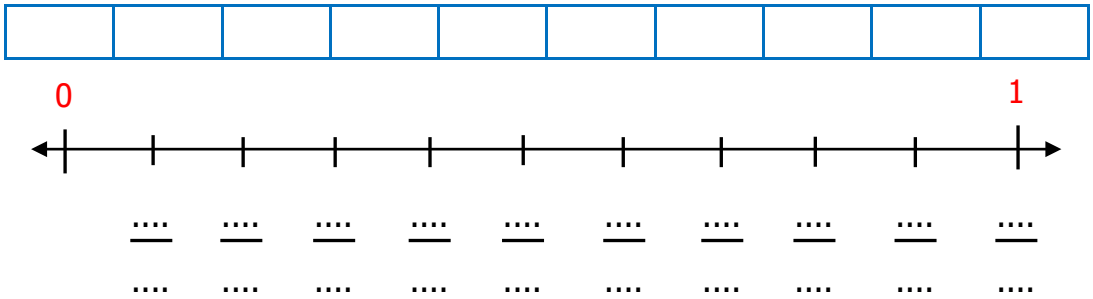

$\frac{7}{10}$ verilen kesri model üzerinde göstererek, sayı doğrusunda belirtiniz

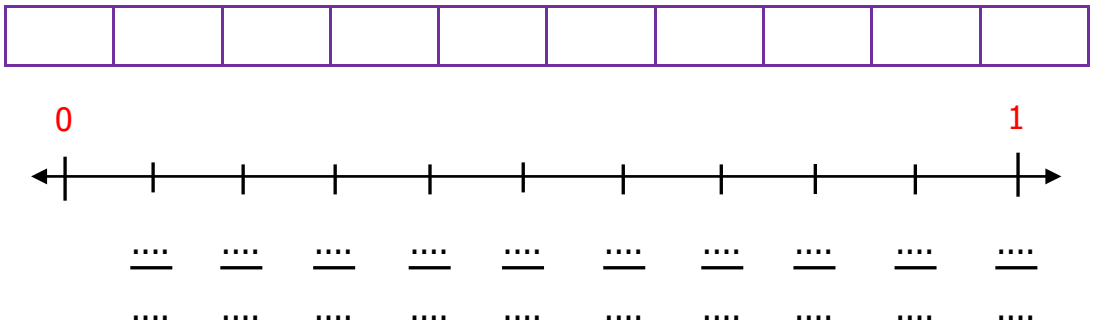

$\frac{7}{10}$ kesrinin birim kesrini modelle ve sayı doğrusunda gösteriniz.

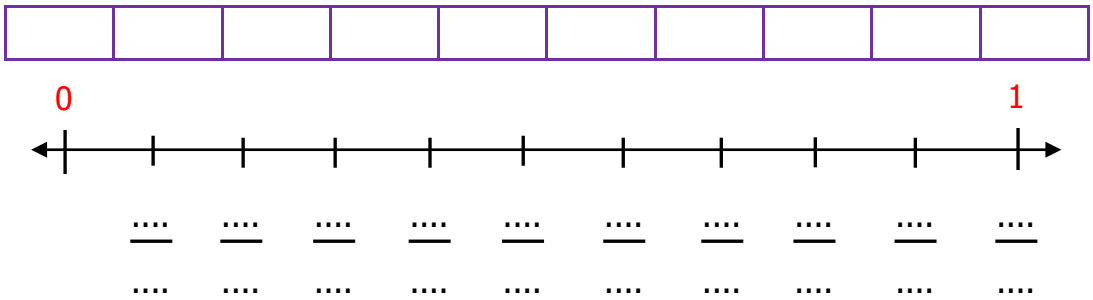

Aşağıda belirtilen kesirleri model üzerinde gösteriniz. Bu kesirlerin birim kesirlerini gösteriniz.

$\frac{16}{100}$

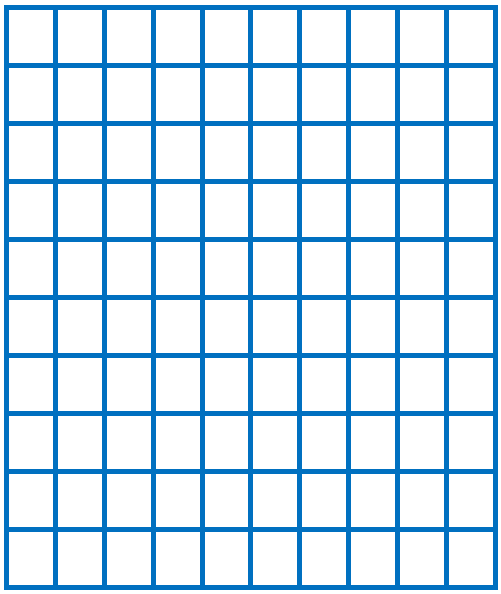

Birim Kesri →

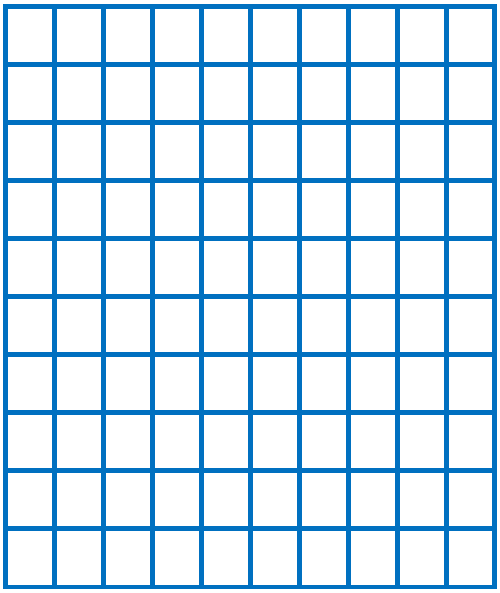

$\frac{....}{....}$

$\frac{25}{100}$

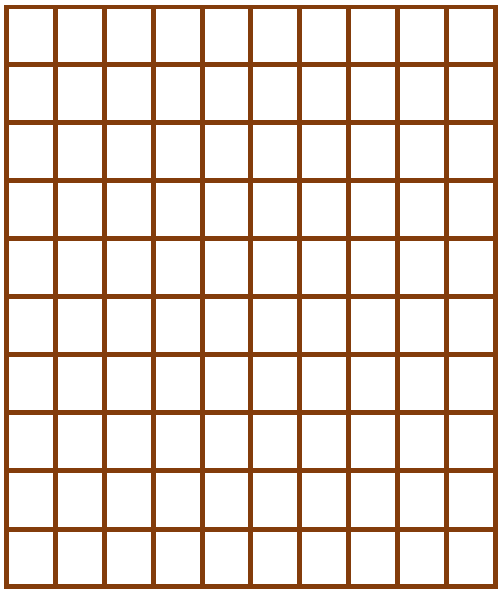

Birim Kesri →

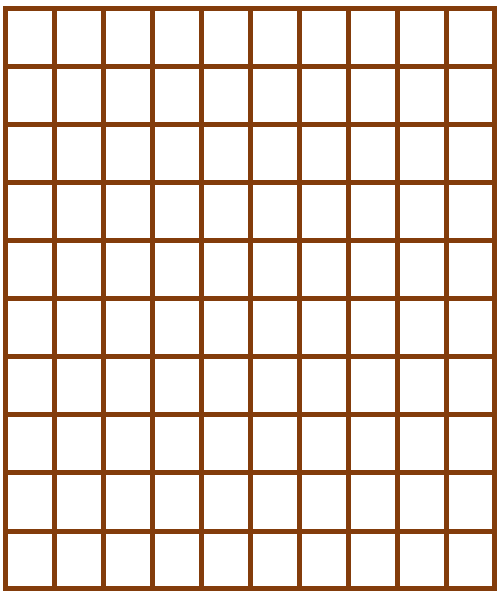

$\frac{....}{....}$

$\frac{34}{100}$

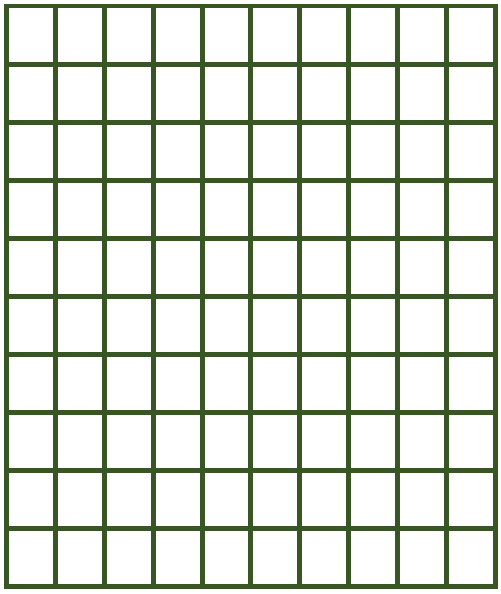

Birim Kesri →

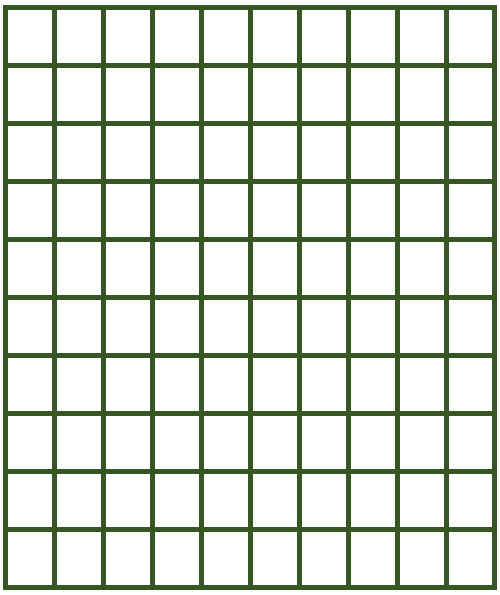

$\frac{....}{....}$

Aşağıda verilen kesirleri sayı doğrusunda gösterelim.

$\frac{3}{5}$

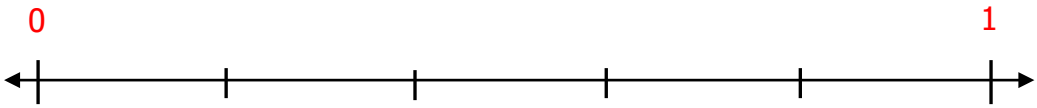

$\frac{5}{8}$

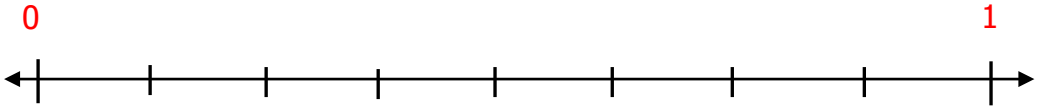

$\frac{2}{10}$

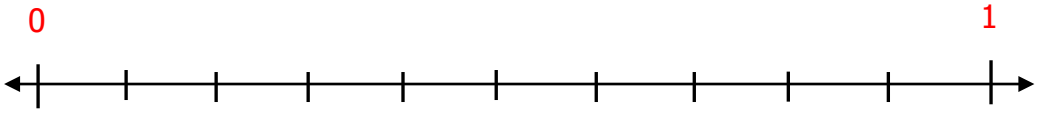

$\frac{6}{6}$

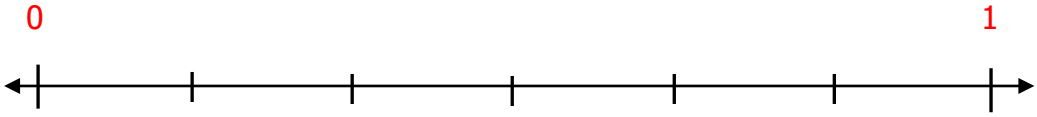

$\frac{8}{12}$

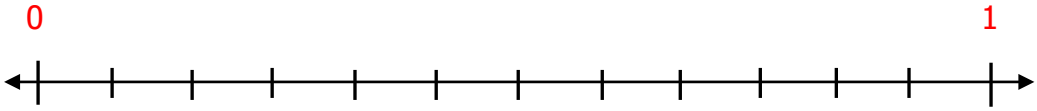

Sayı doğrusunda belirtilen noktaların ifade ettiği kesri yazalım.

$\frac{....}{....}$

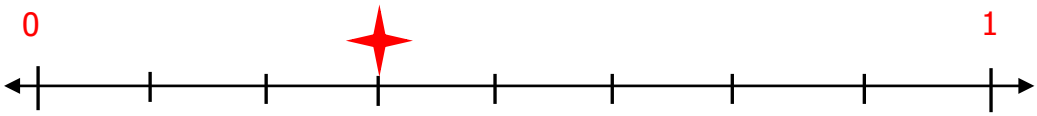

$\frac{....}{....}$

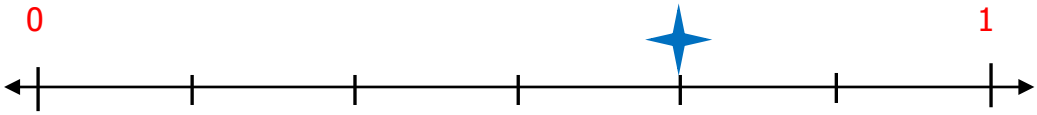

$\frac{....}{....}$

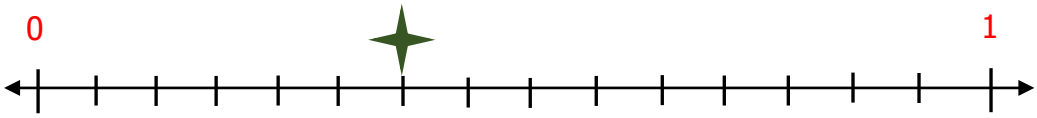

$\frac{....}{....}$

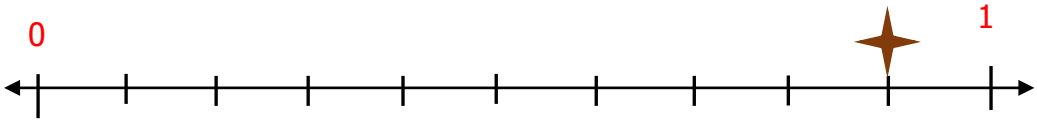