MATEMATİK

4 • SINIF

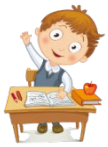

Adı Soyadı : .....

Numarası : .....

Konu: Ölçüsü Verilen Açıyı Çizme Etkinliği 2

Aşağıda ölçüleri verilen açıları çizelim. Çizdiğiniz açının türünü noktalı yerlere yazınız.

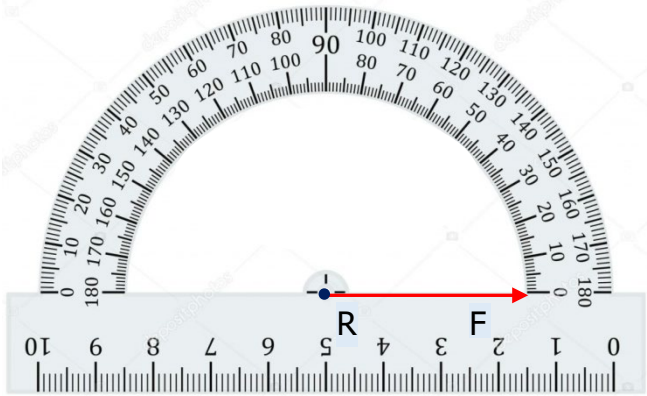

s $(\widehat{R})$= 70° Açının türü: .....

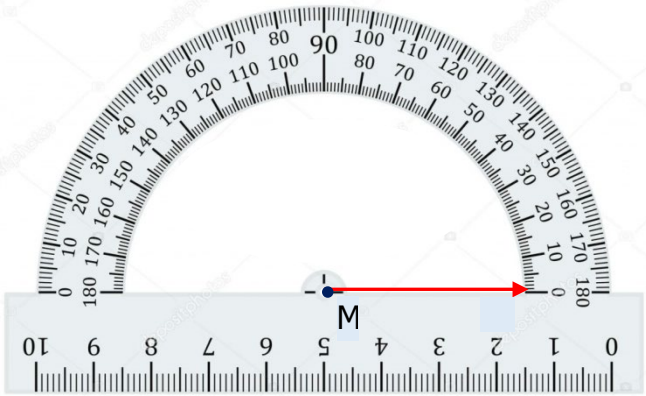

s $(\widehat{M})$= 30° Açının türü: .....

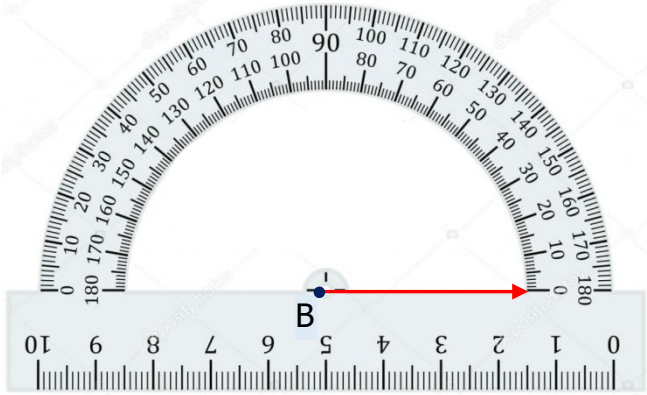

s $(\widehat{B})$= 120° Açının türü: .....

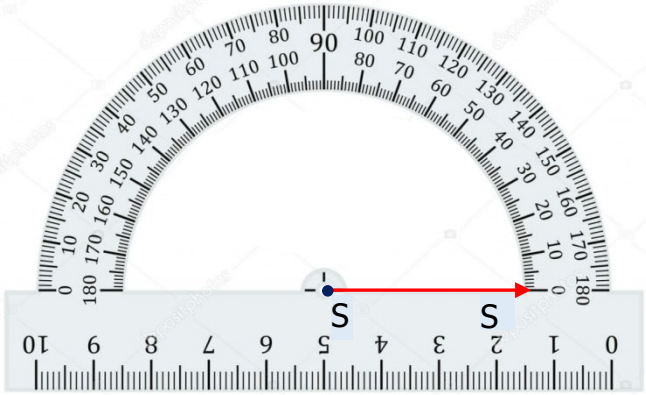

s $(\widehat{S})$= 90° Açının türü: .....

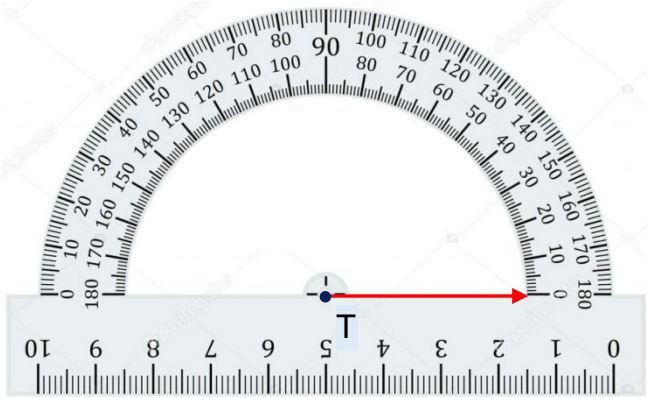

s $(\widehat{T})$= 80° Açının türü: .....

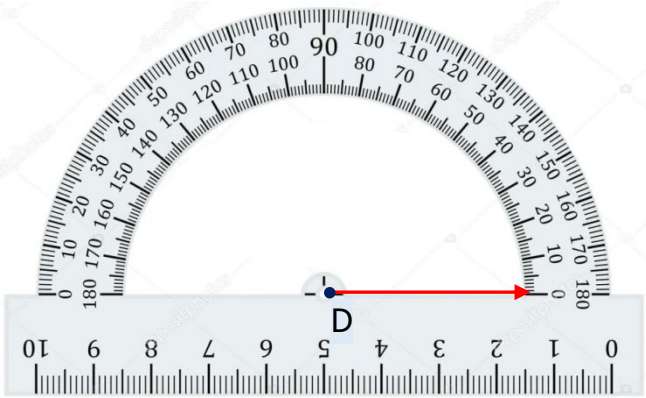

s $(\widehat{D})$= 150° Açının türü: .....

Aşağıda ölçüleri verilen açıları, iletki veya gönye yardımı ile çizelim.

$s(\widehat{D}) = 110°$

$s(\widehat{A}) = 75°$

$s(\widehat{T}) = 90°$

$s(\widehat{R}) = 140°$

$s(\widehat{H}) = 15°$

$s(\widehat{B}) = 180°$

$s(\widehat{V}) = 80°$

$s(\widehat{G}) = 125°$