MATEMATİK

3 • SINIF

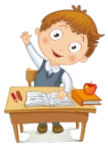

Adı Soyadı : .....

Numarası : .....

Konu: Nokta Etkinliği 2

Aşağıdaki geometrik şekil ve cisimlerin köşelerine nokta koyunuz.

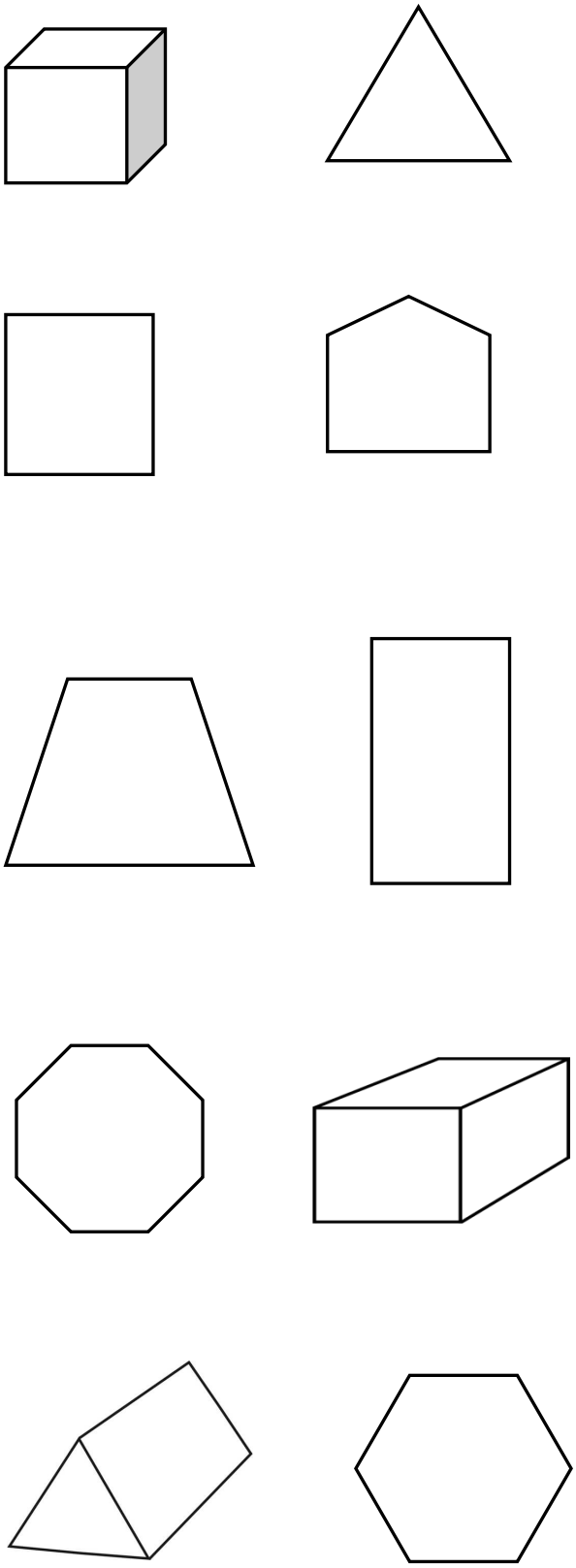

Aşağıdaki görsellerden nokta modeli olabilecekleri işaretleyiniz.

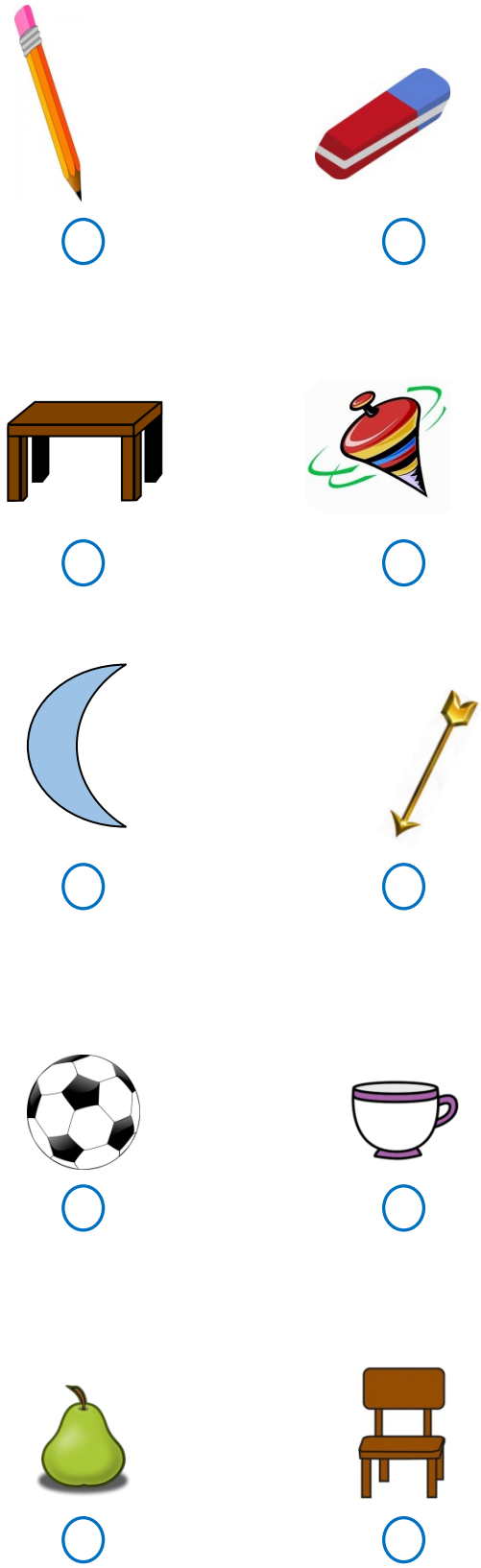

Aşağıdaki noktaları birleştirelim. Oluşan geometrik şeklin adını yazınız.

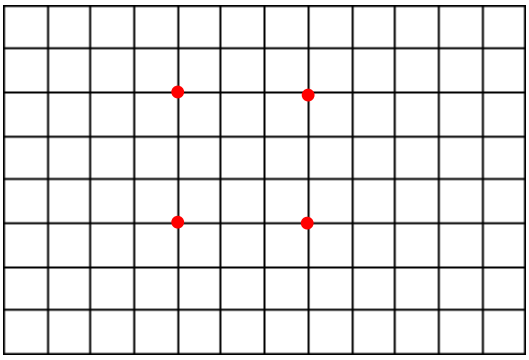

.....

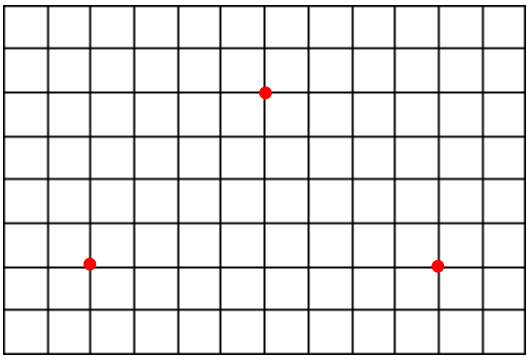

.....

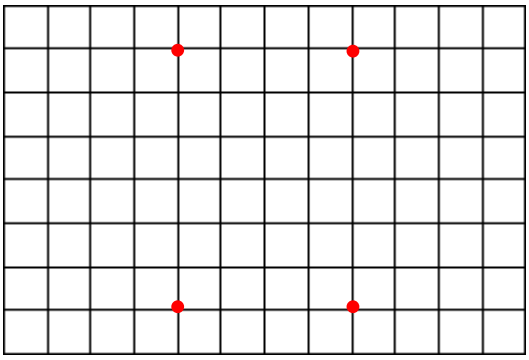

.....

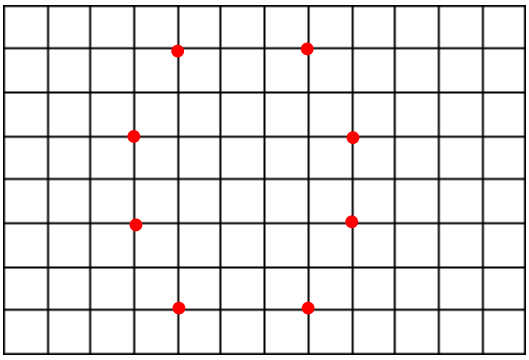

.....

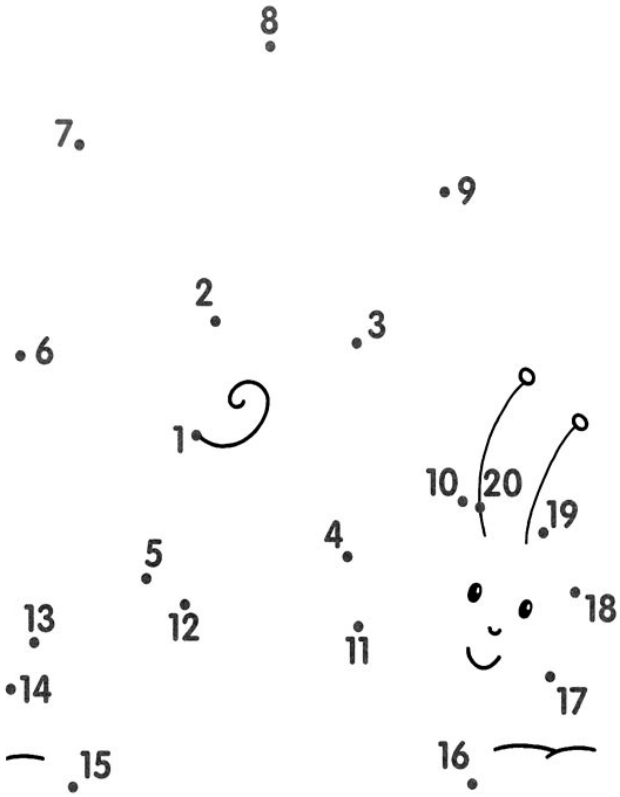

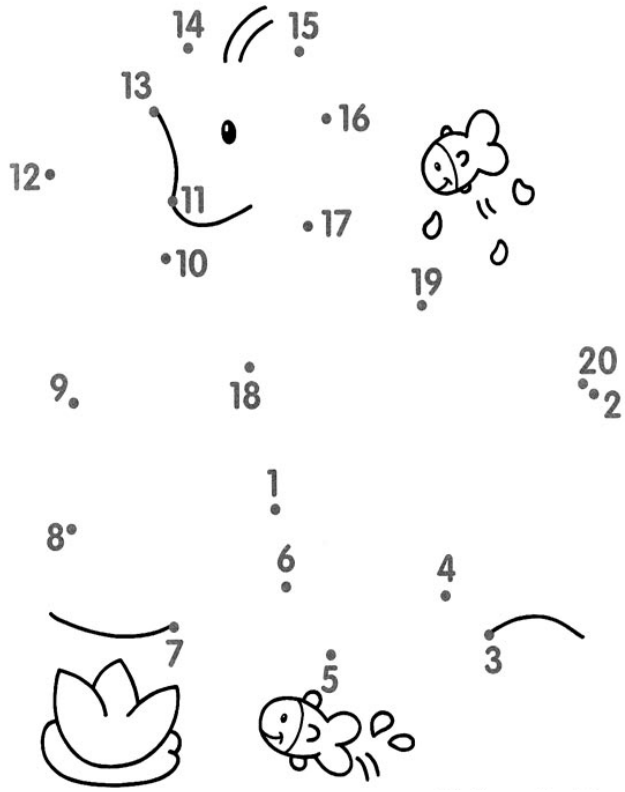

Aşağıdaki noktaları birleştirerek resimleri tamamlayınız.